Kindergarten 1
First Term

سلسلة

التفوق

في الرياضيات

أ / أيمن جابر كامل 01022744086

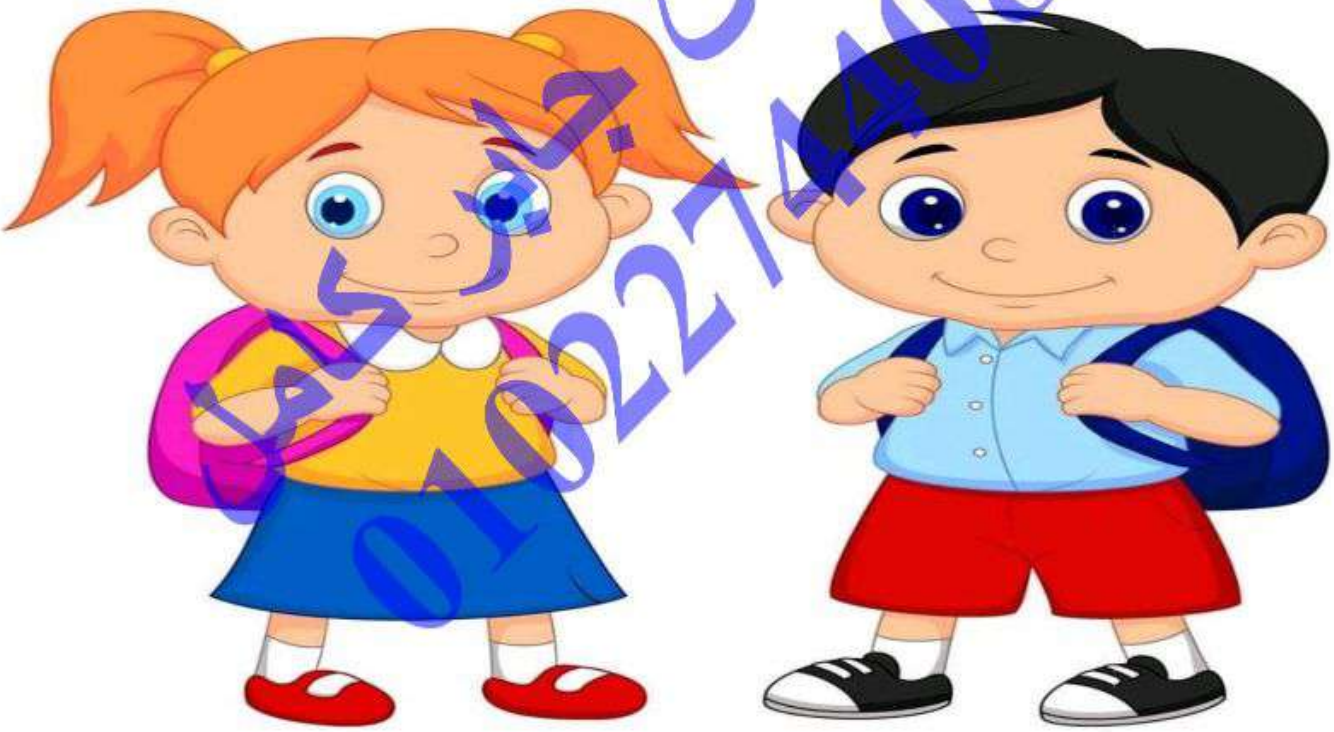

سعر المذكرة وعليها بياناتك فقط ٦٠ جنيهًا
ترسل على فودافون كاش تصلك pdf على
الواتس وتوجد جميع المراحل حساب وماث

Prevention is better than cure

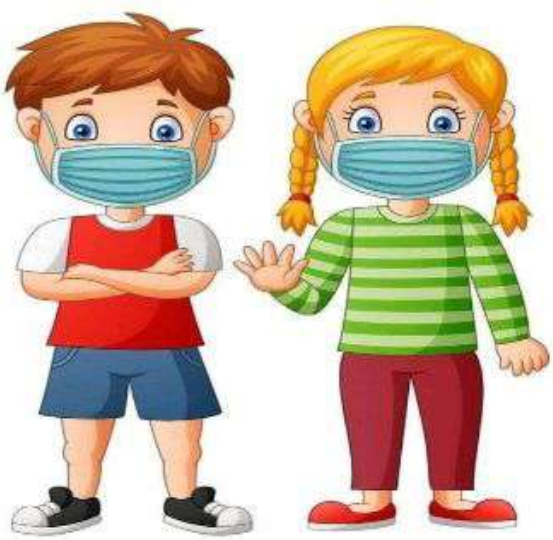

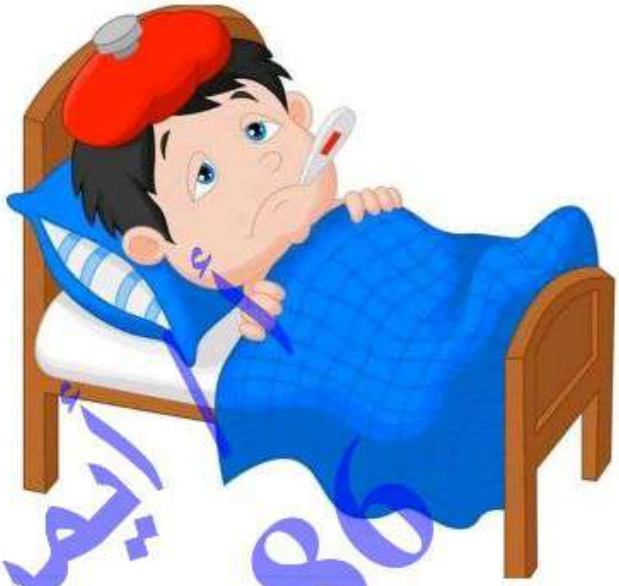

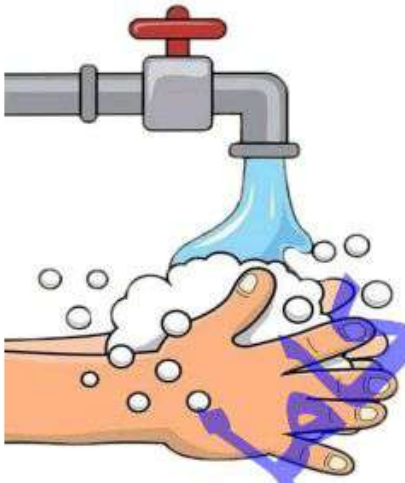

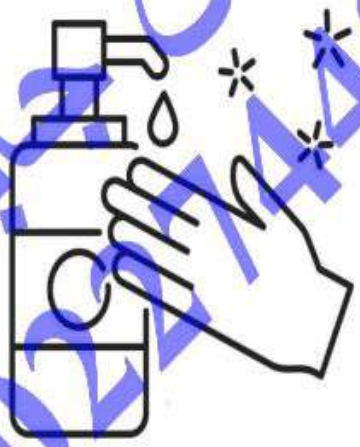

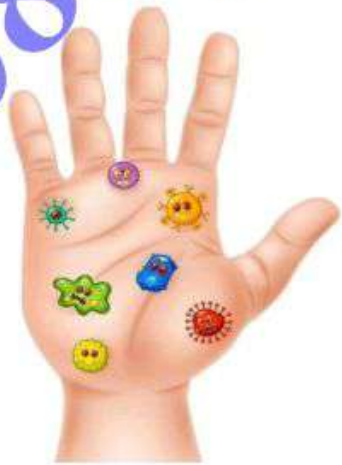

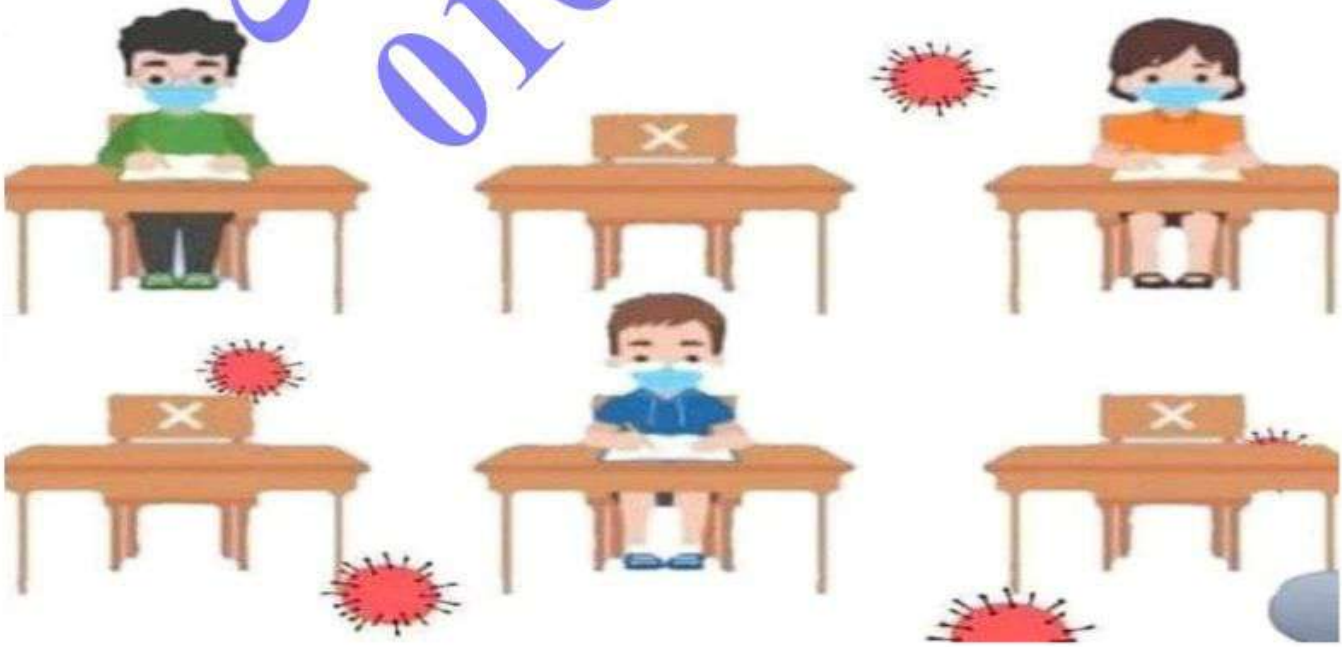

أ / أيمن جابر كامل 01022744086

Look, colour and learn;

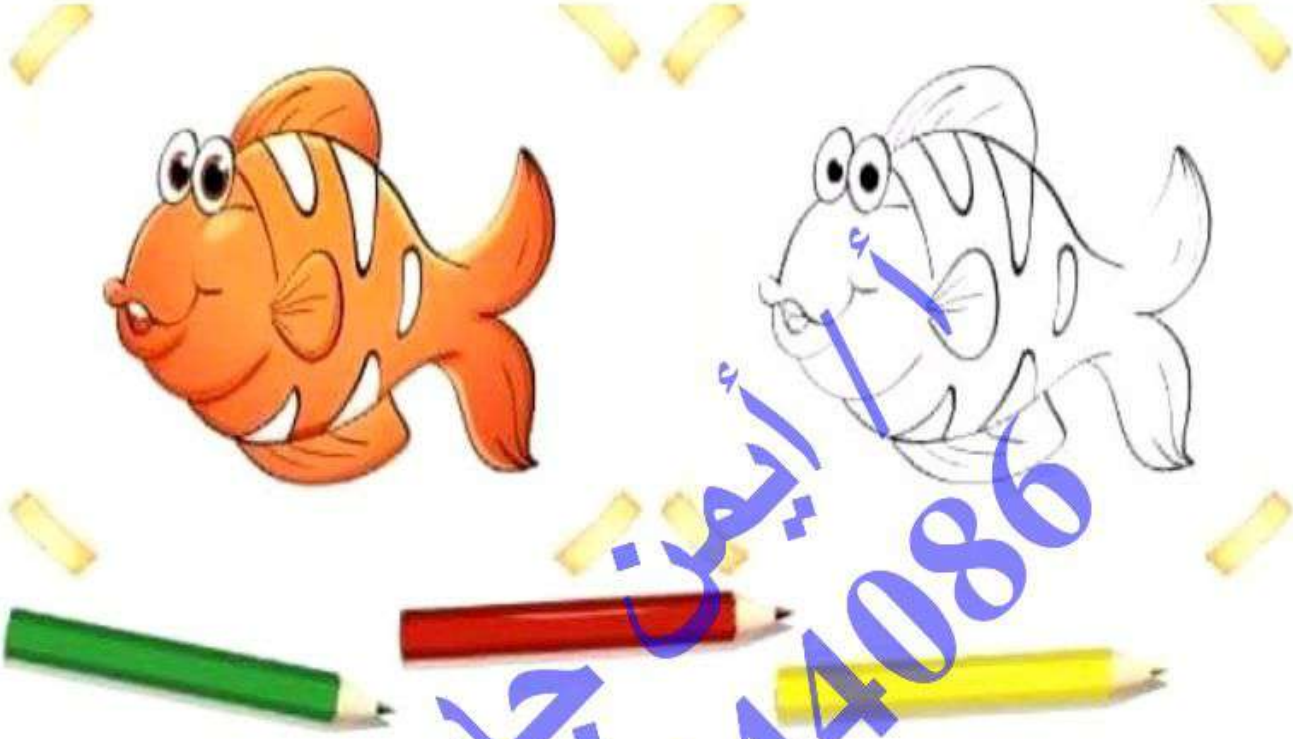

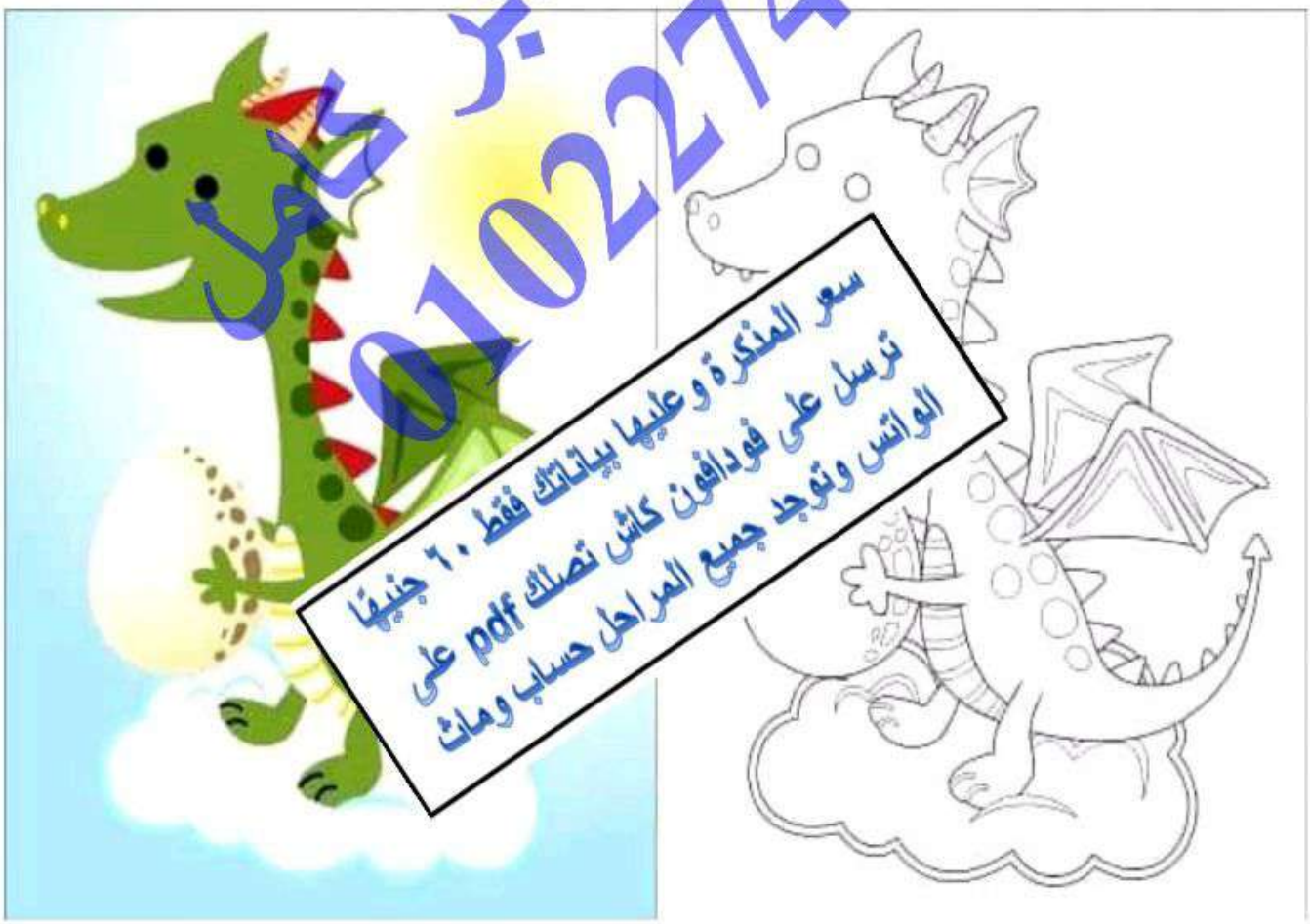

أ / أيمن جابر كامل 01022744086

Look and trace;

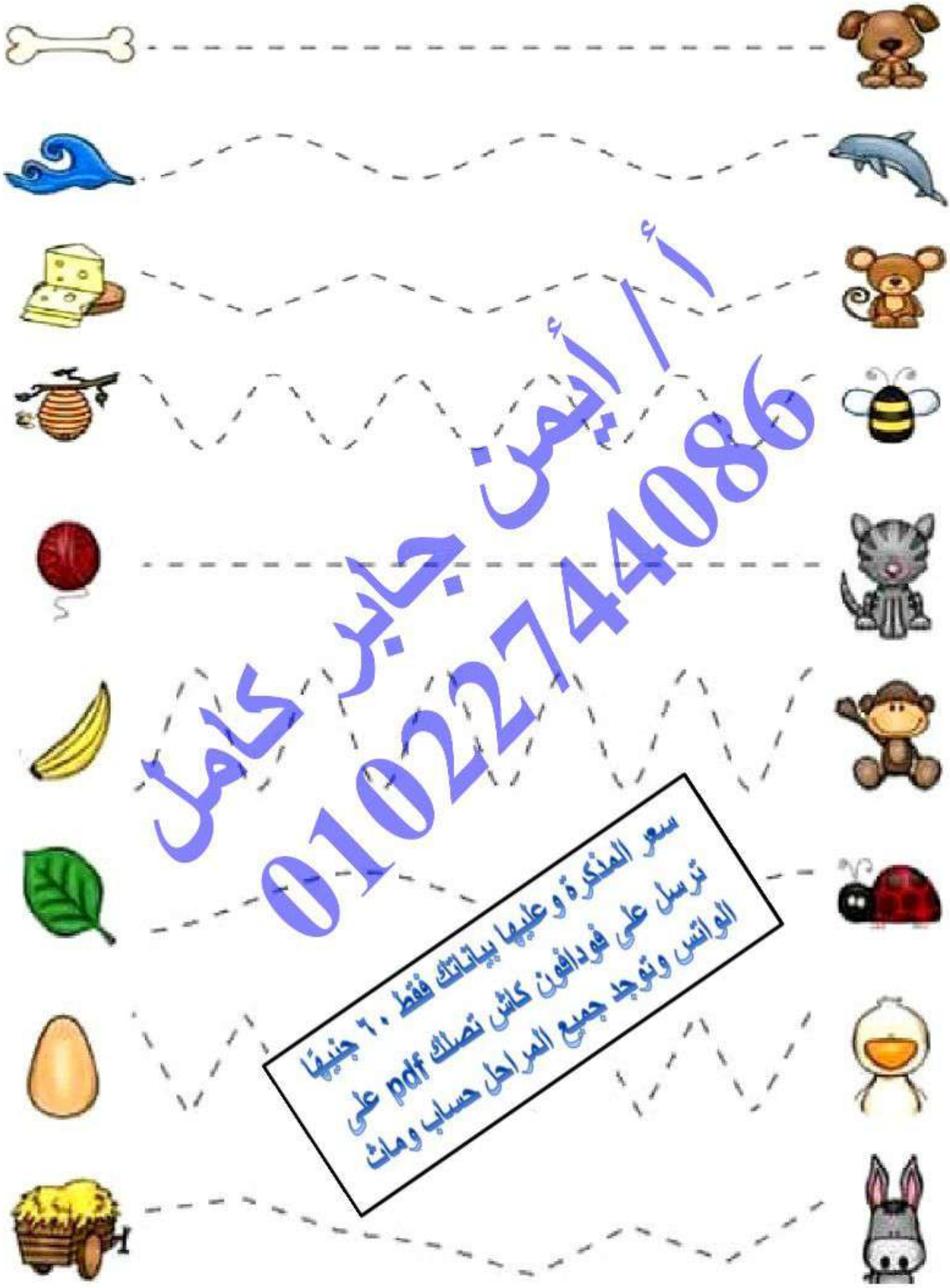

أ / أيمن جابر كامل
01022744086
سعر المذكرة وعليها بياناتك فقط ٦٠ جنيها
ترسل على فودافون كاش تصلك pdf على
الواتس وتوجد جميع المراحل حساب وماث

Look and trace;

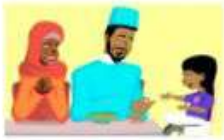
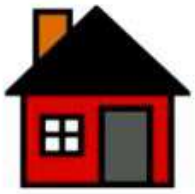
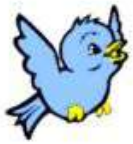
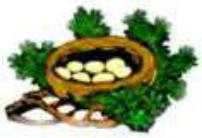
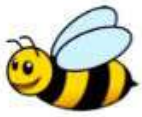
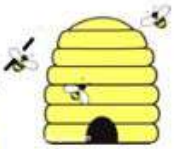
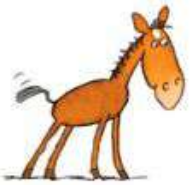
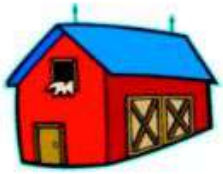

سعر المذكرة وعليها بياناتك فقط ٦٠ جنيها
ترسل على فودافون كاش تصلك pdf على
الواتس وتوجد جميع المراحل حساب وماث
أ / أيمن جابر كامل 01022744086

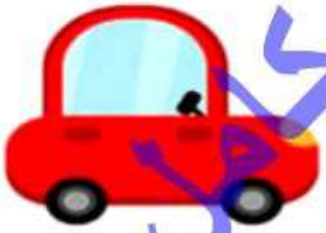
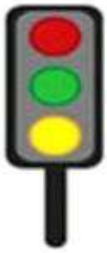
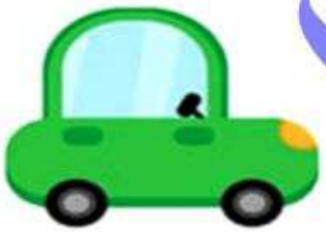
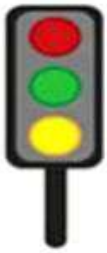
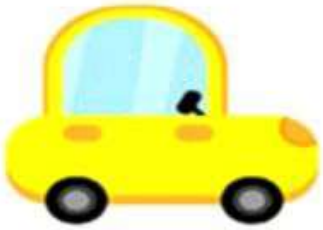
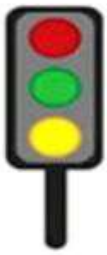

Look and trace;

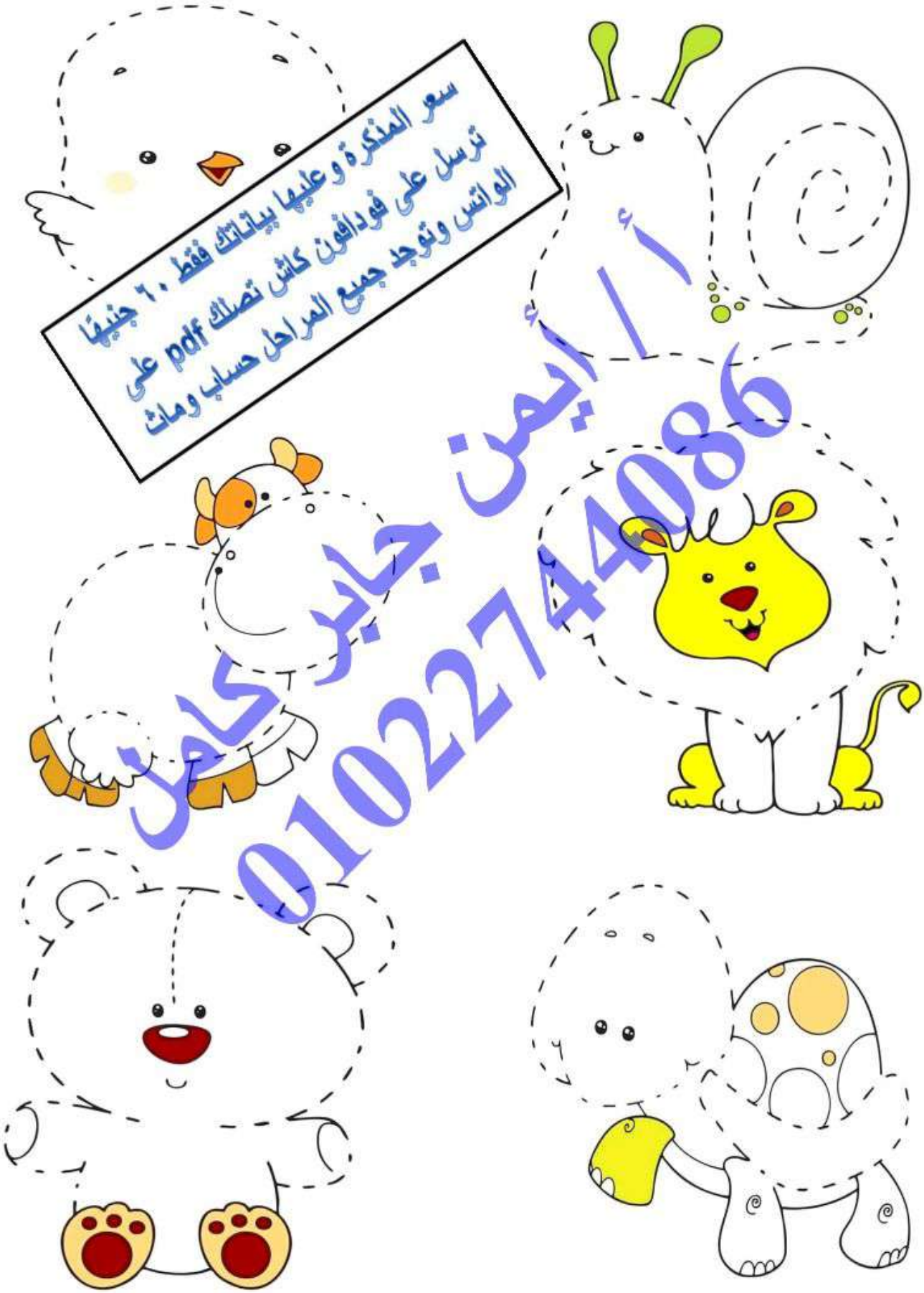

Look and trace;

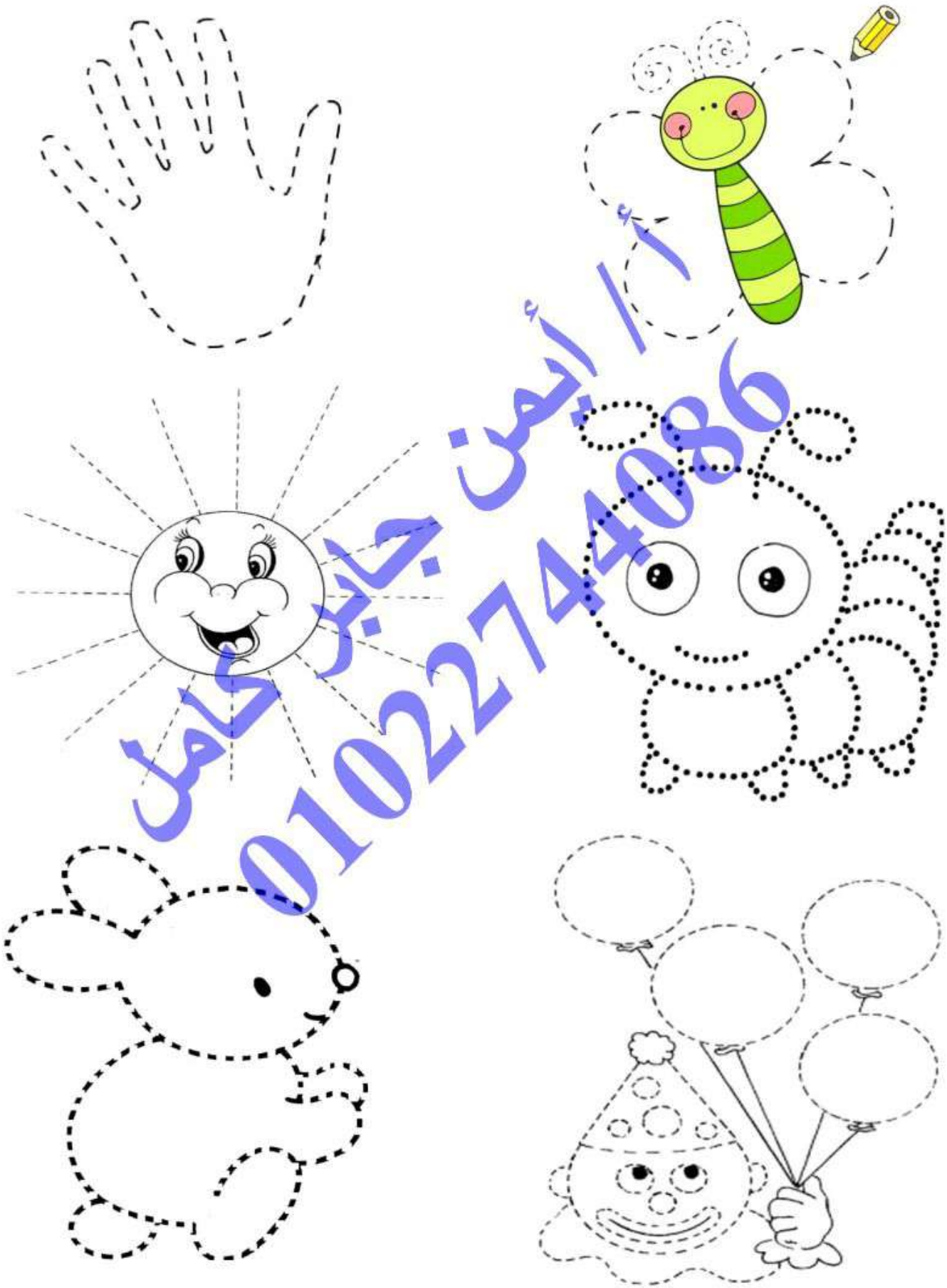

أ / أيمن جابر كامل 01022744086

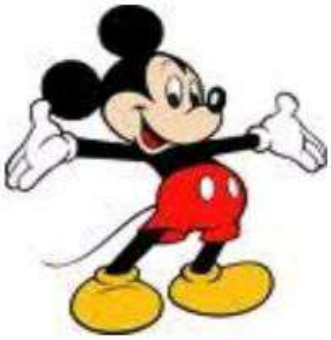

1

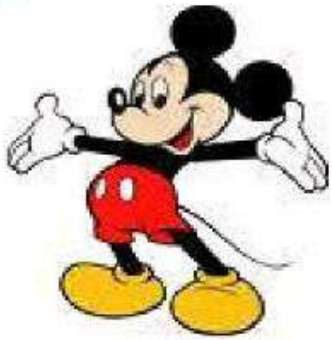

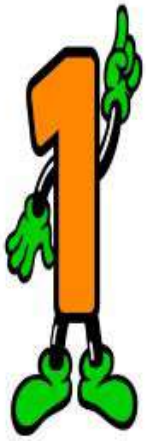

One	1

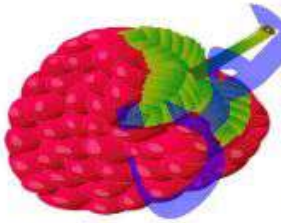

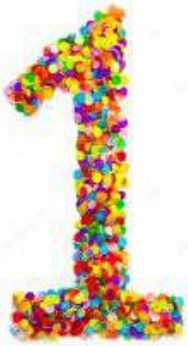

أ/ أيمن جابر كامل 01022744086

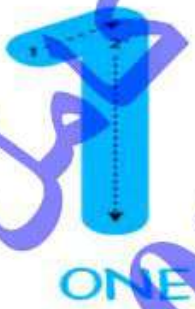

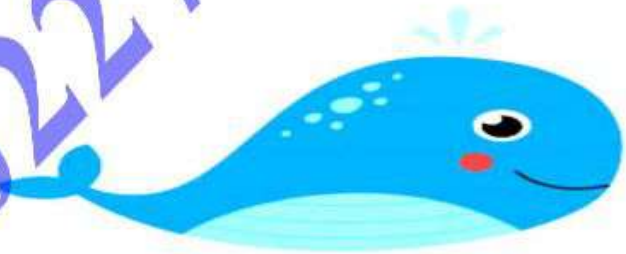

Say and trace;

1

1

1

1

سعر المذكرة وعليها بياناتك فقط ٦٠ جنيها
ترسل على فودافون كاش نصك pdf على
الواتس وتوجد جميع المراحل حساب وماث

Count and write the number;

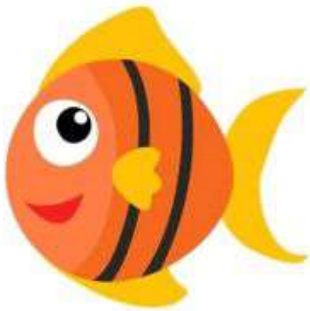	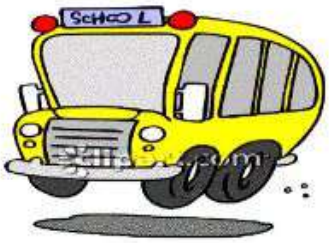	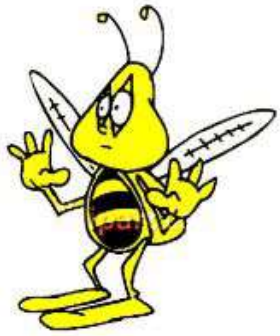
.....	.....	.....

Circle the group that has 1 element;

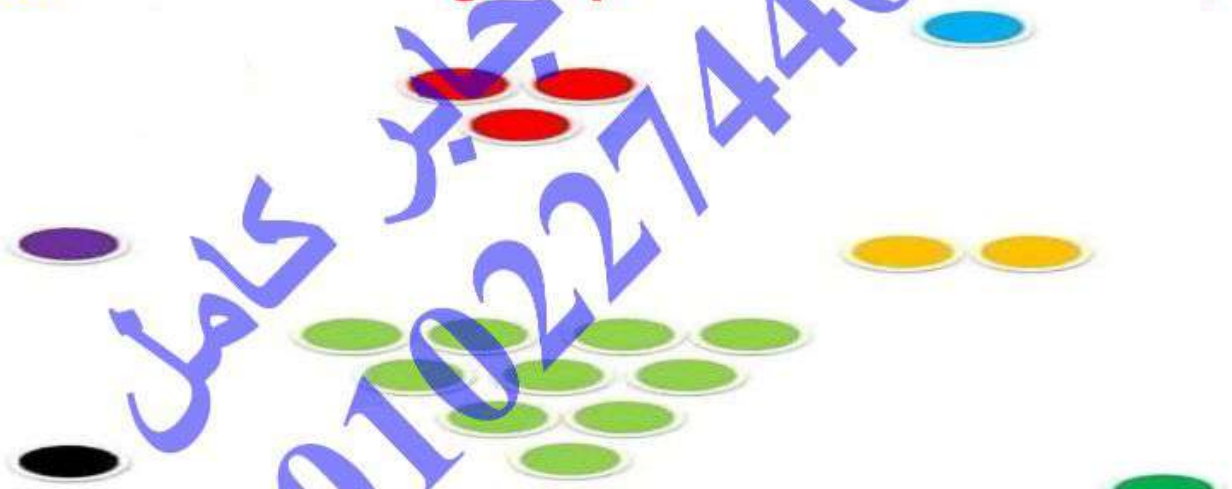

أ / أيمن جابر كامل 01022744086

Circle number 1;

1 - A - 3 - 4 - 1 - 5

0 - A - 1 - B - 7 - 1

Look, colour and learn;

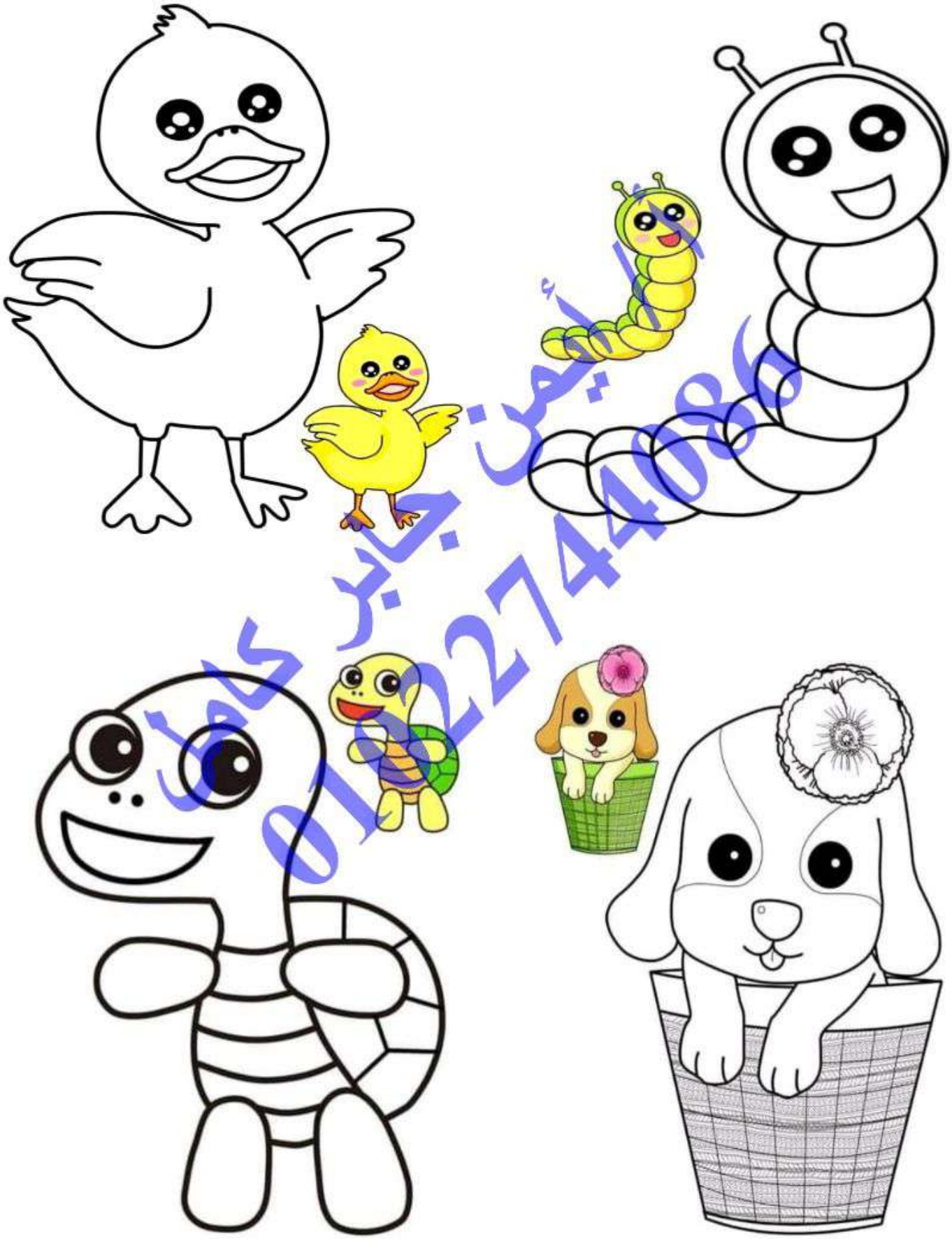

أ/ أيمن جابر كامل 01022744086

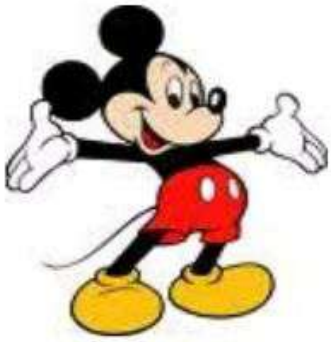

2

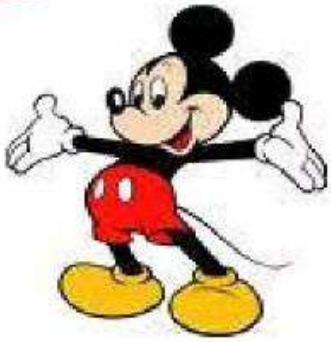

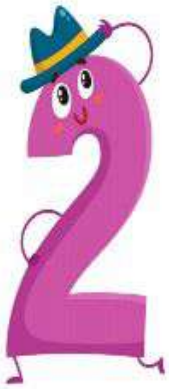

Two	2
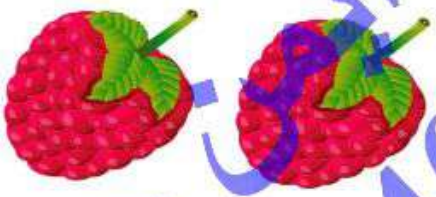	

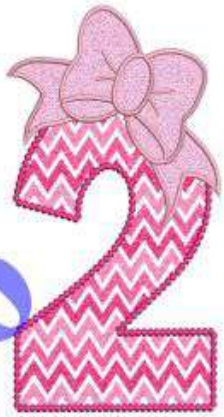

أ / أيمن جابر كامل 01022744086

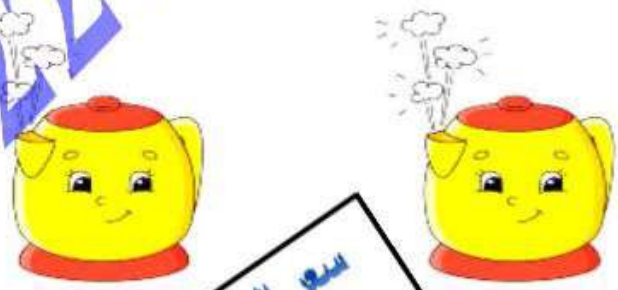

Say and trace;

2

2

2

2

2

سعر المذكرة وعليها بياناتك فقط ٦٠ جنيهًا
ترسل على فودافون كاش تصلك pdf على
الواتس وتوجد جميع المراحل حساب وماث

Circle number 2;

2 - A - 3 - 4 - 2 - 5

0 - A - 2 - B - 7 - 2

Count and write the number;

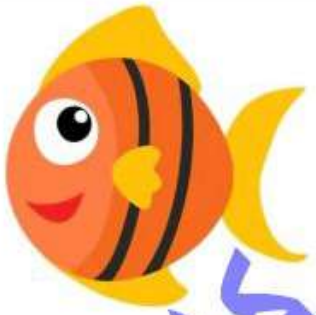	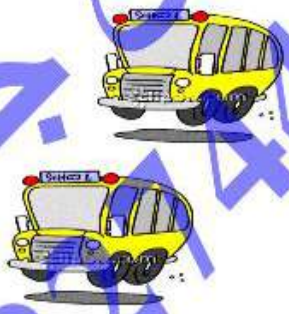	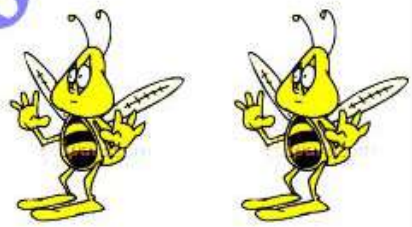
.....	.....	.....
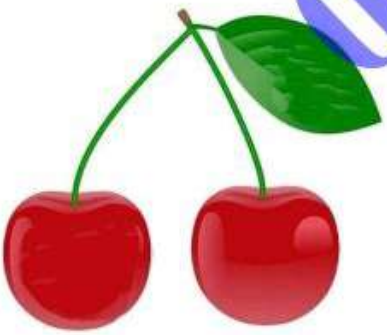	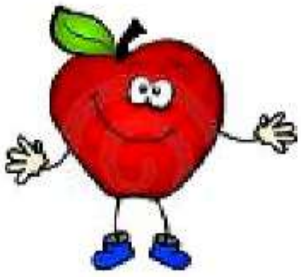	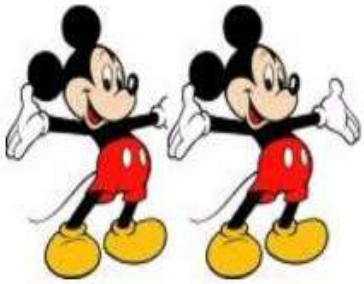
.....	.....	.....

أ / أيمن جابر كامل 01022744086

Count and match;

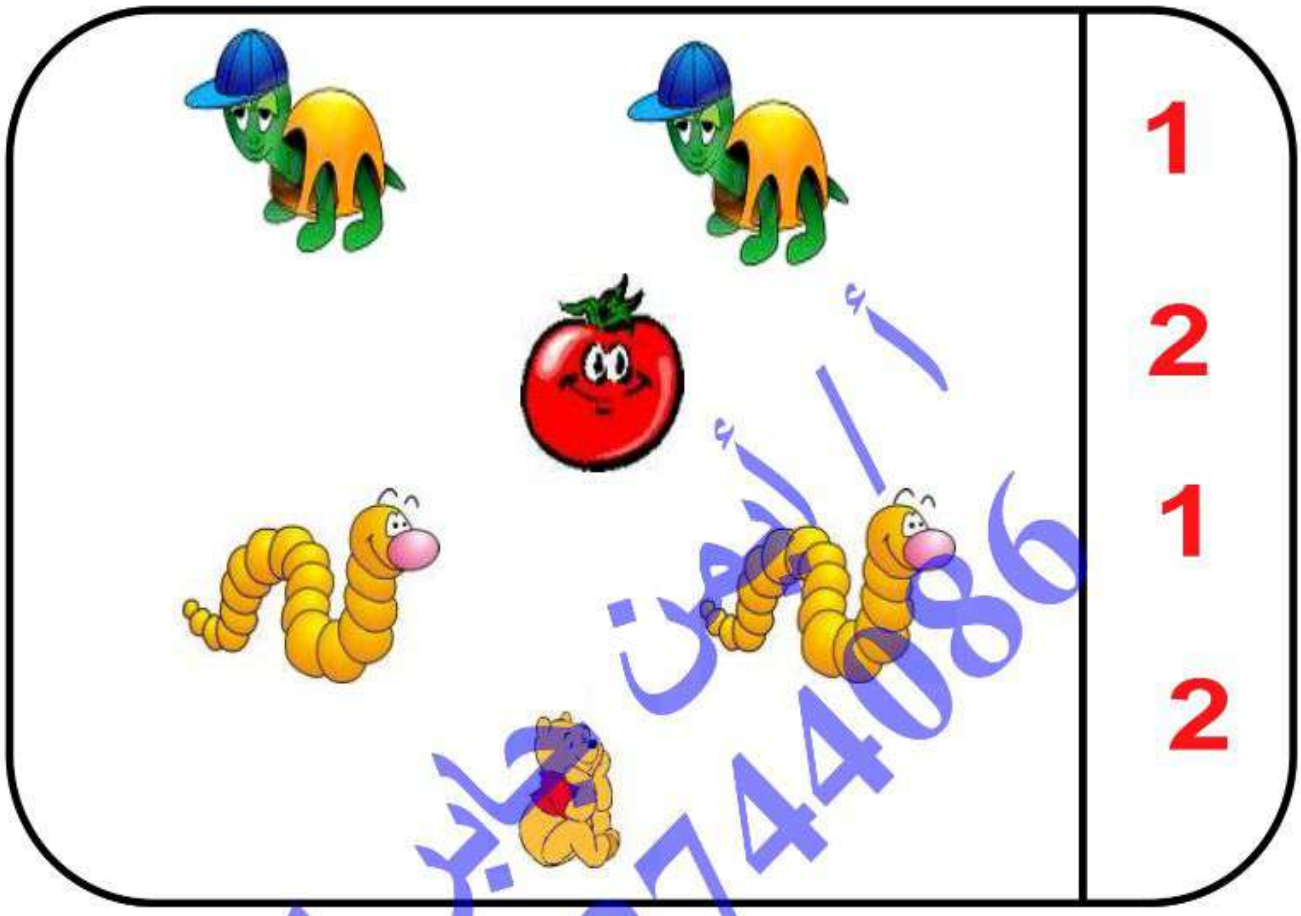

Circle the group that has 2 elements;

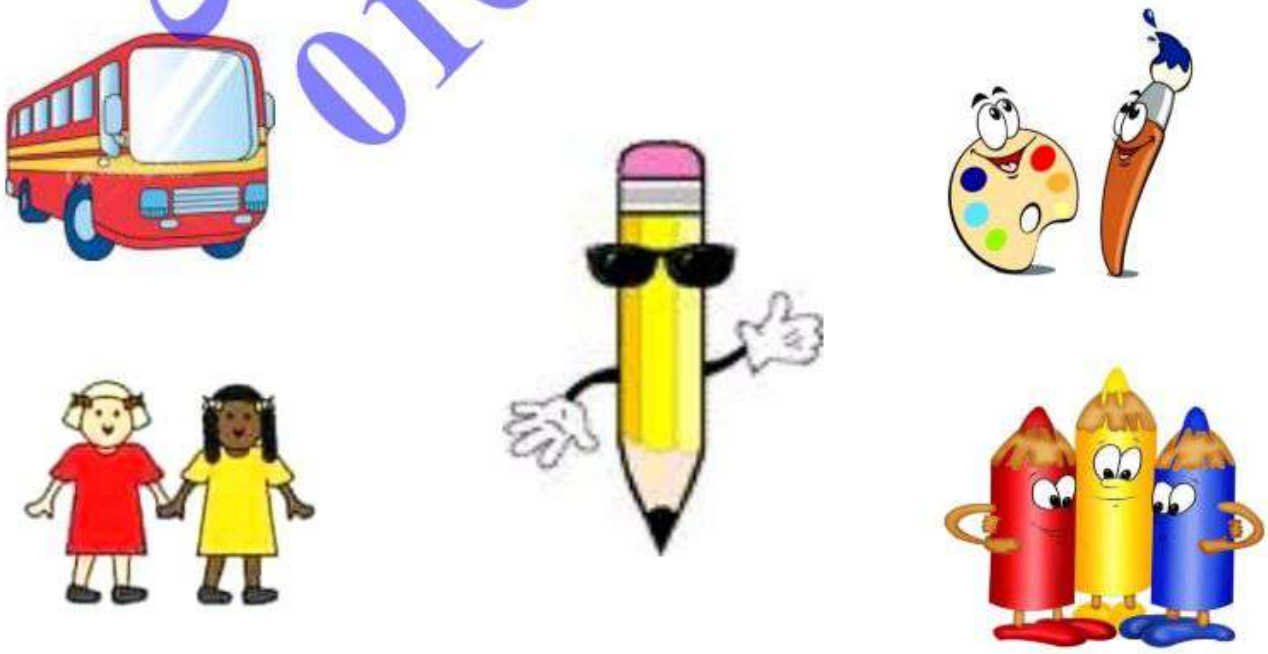

أ / أيمن جابر كامل 01022744086

Look and colour only 2 each row;

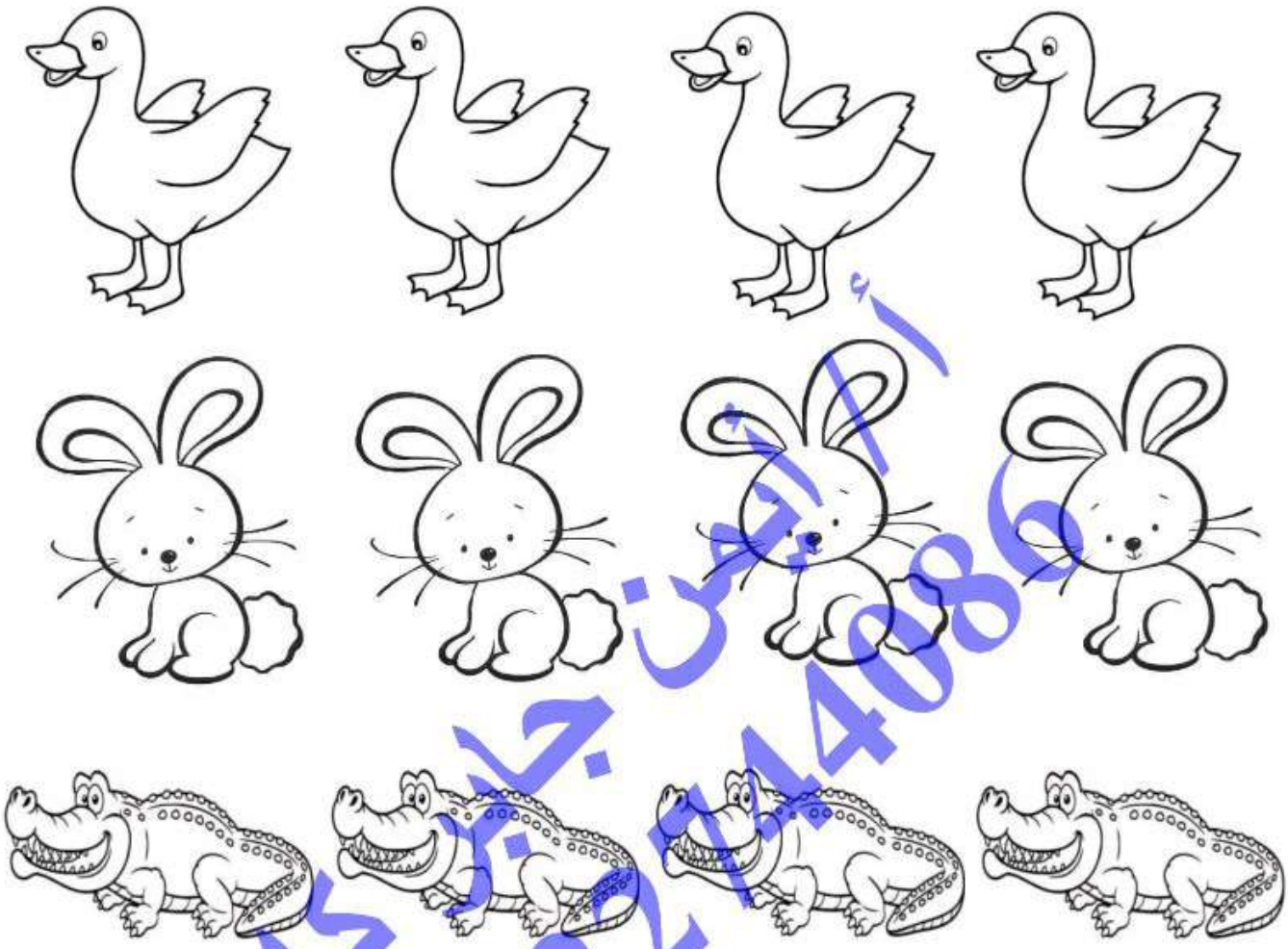

Look, colour and learn;

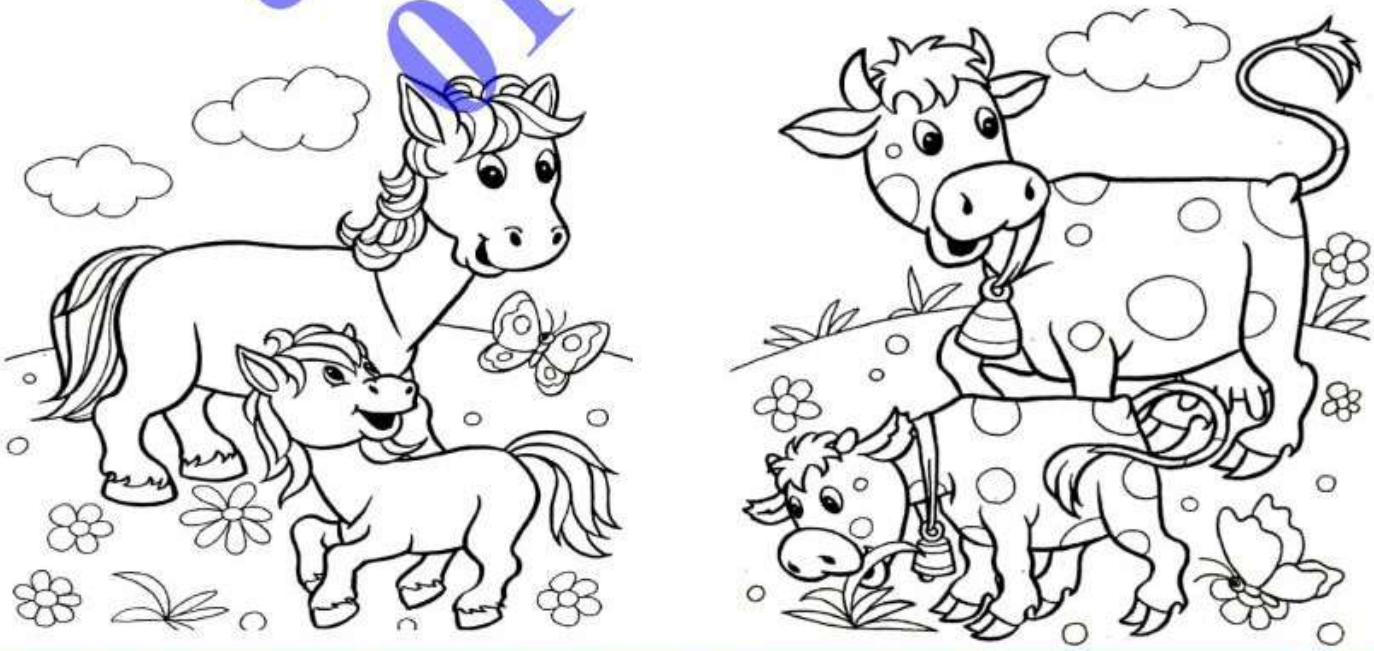

أ/ أيمن جابر كامل 01022744086

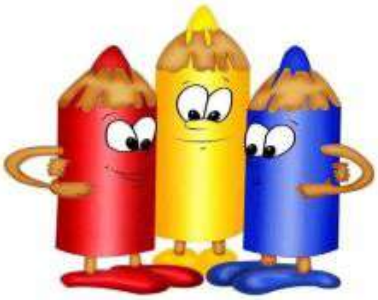

3

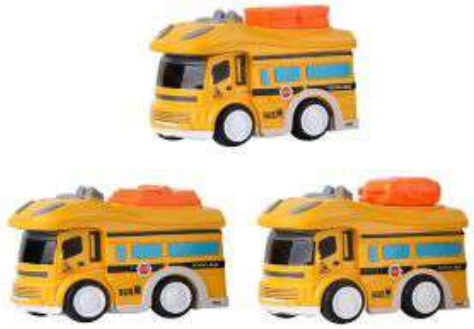

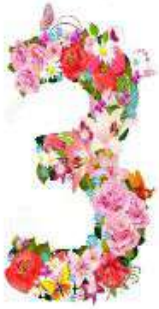

Three	3

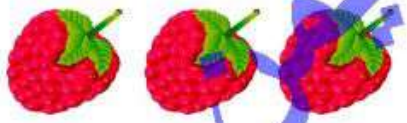

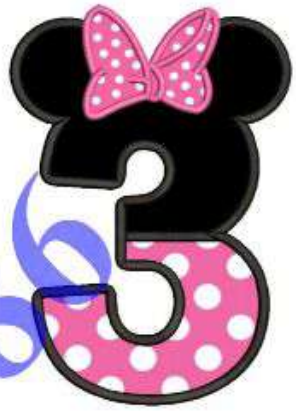

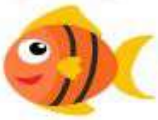

Say and trace;

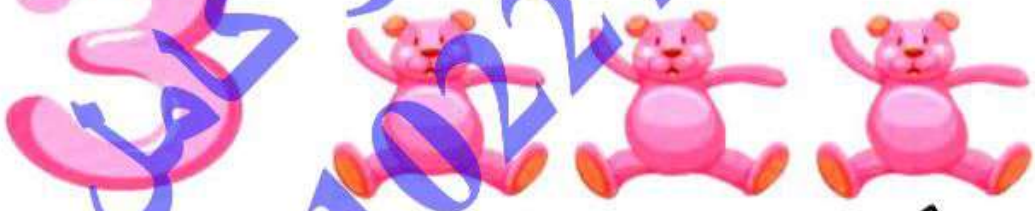

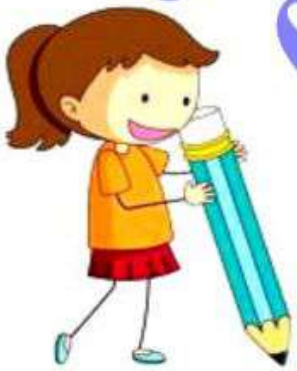

3 3 3 3

3 3 3

سعر المذكرة وعليها بياناتك فقط ٦٠ جنيها
ترسل على فودافون كاش تصلك pdf على
الواتس وتوجد جميع المراحل حساب وماث

أ / أيمن جابر كامل 01022744086

Circle number 3;

3 - A - 3 - 4 - 2 - 5

0 - A - 3 - B - 7 - 3

Count and write the number;

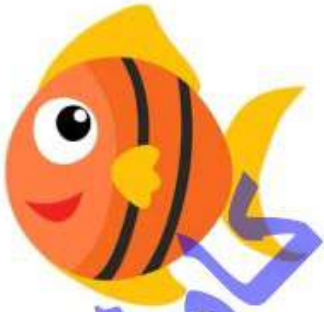	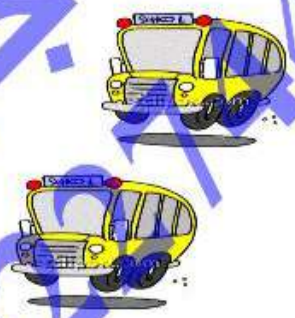	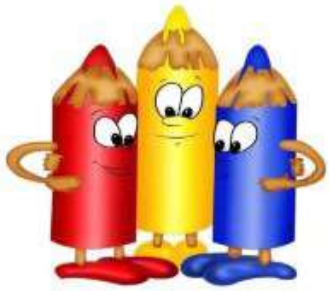
.....	.....	.....
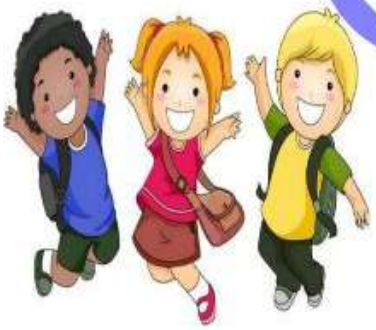	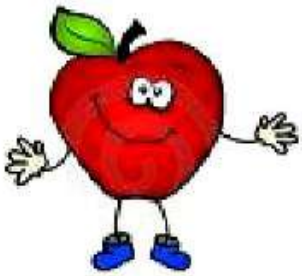	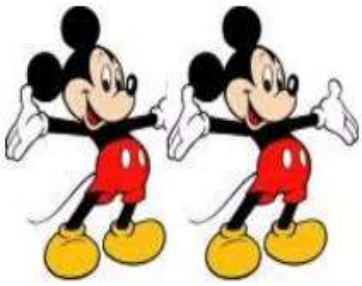
.....	.....	.....

أ / أيمن جابر كامل 01022744086

Circle the group that has 3 elements;

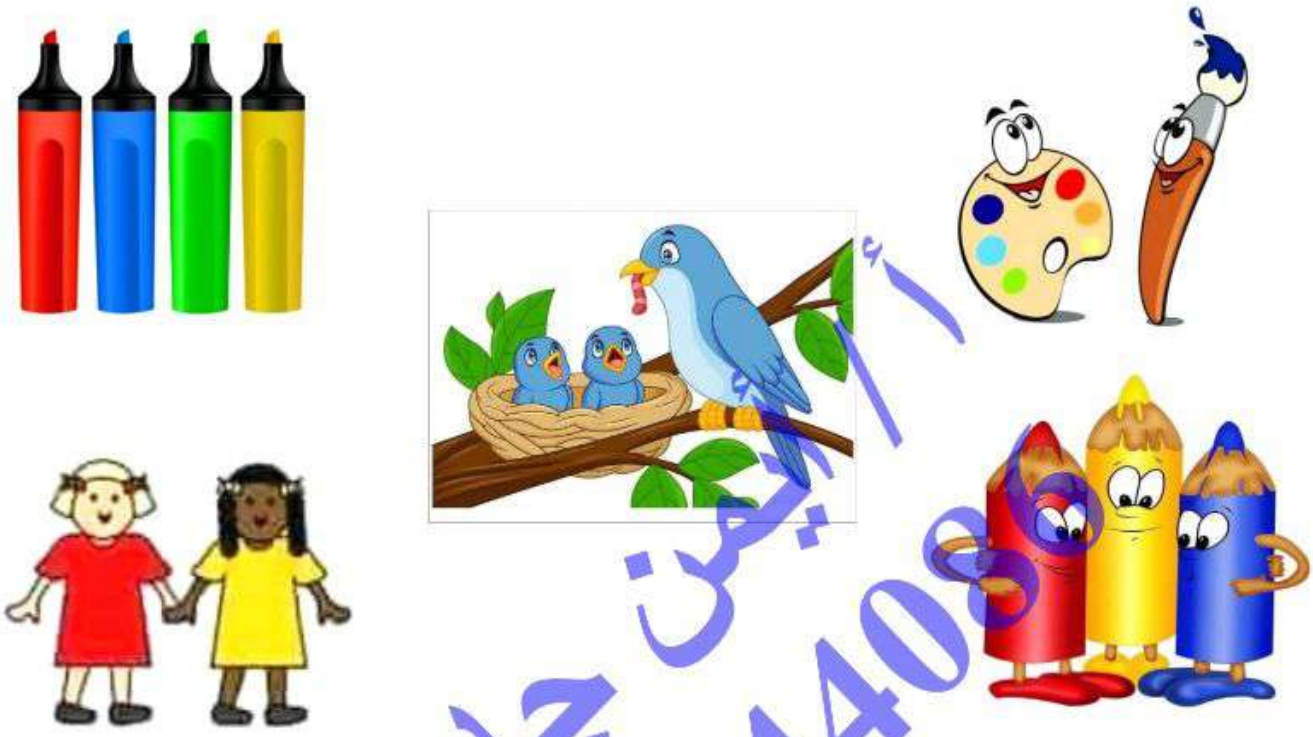

Count and write the number;

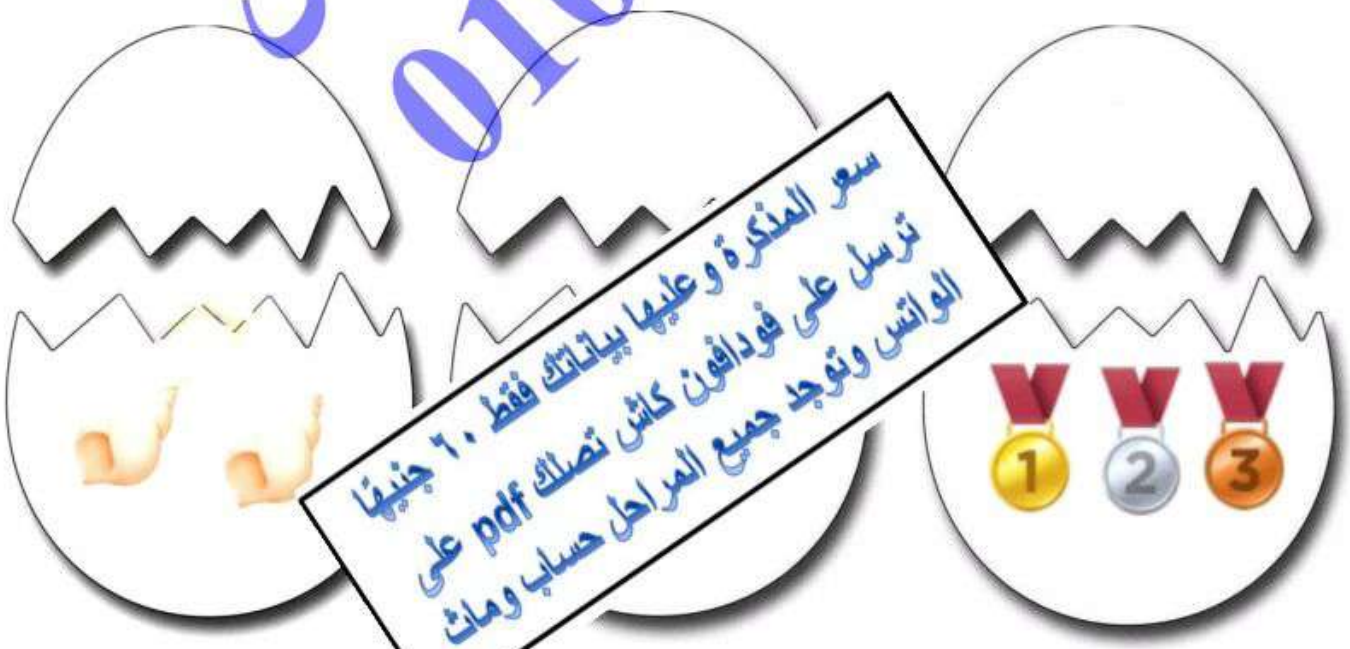

أ/ أيمن جابر كامل 01022744086
سعر المذكرة وعليها بياناتك فقط ٦٠ جنيها
ترسل على فودافون كاش تصلك pdf على
الواتس وتوجد جميع المراحل حساب وماث

Count and circle the correct number;

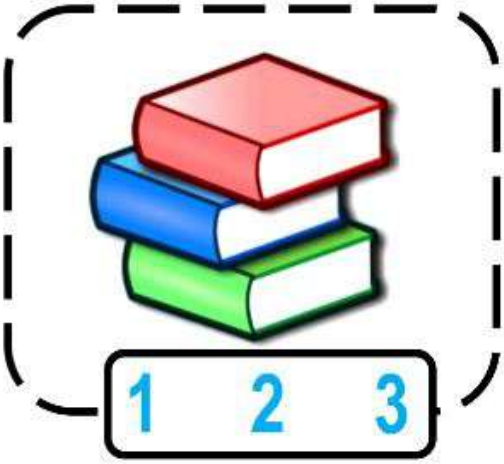

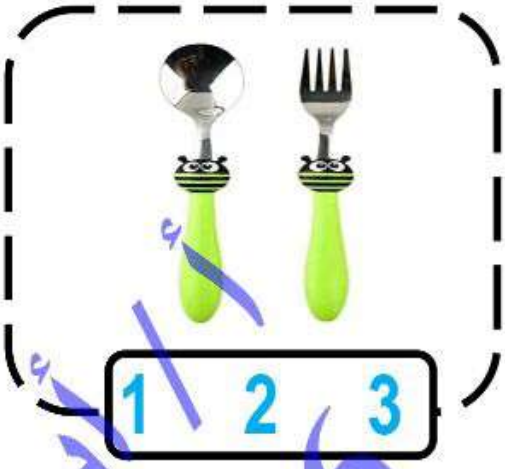

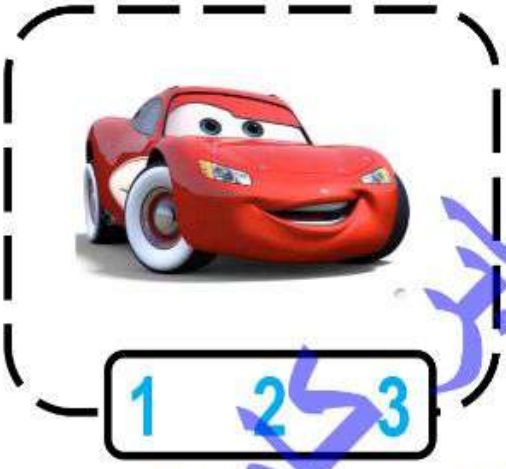

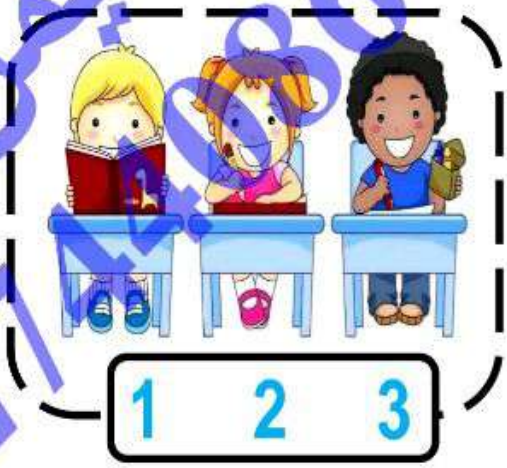

أ/ أيمن جابر كامل 01022744086

Count and write the number;

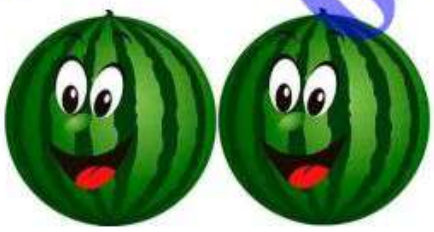

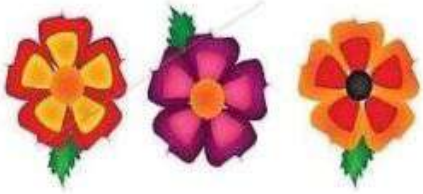

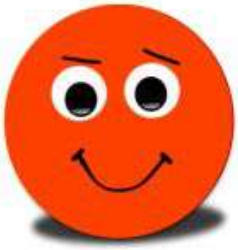

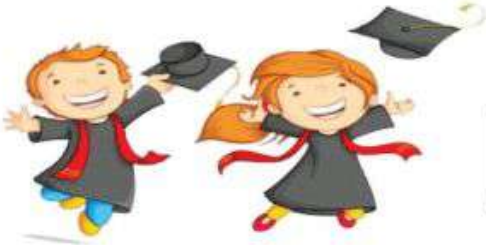

Look and colour only 3 each row;

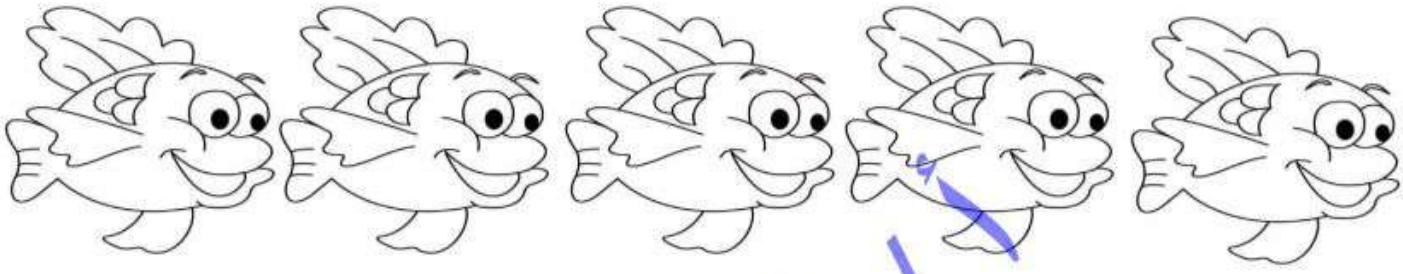

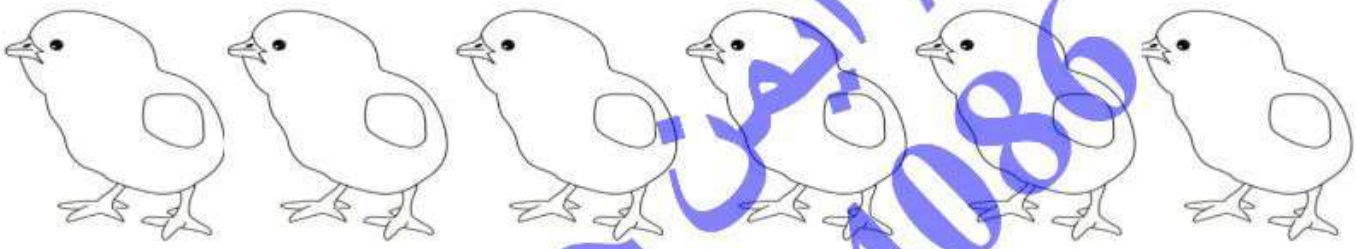

Count and match;

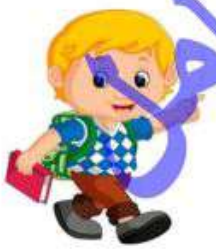

2

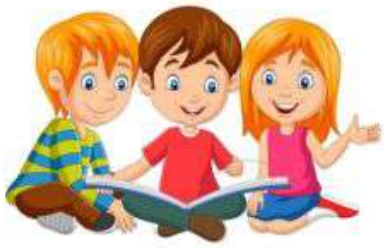

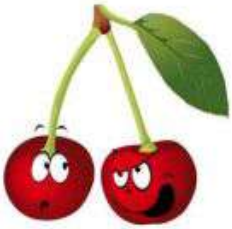

1

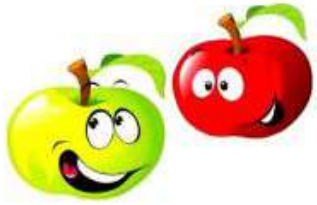

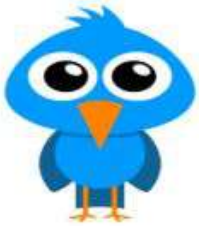

3

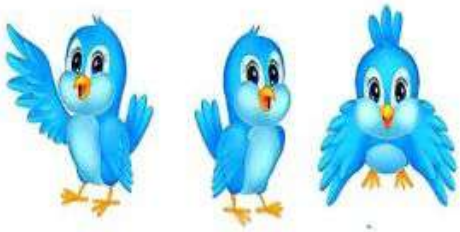

أ / أيمن جابر كامل 01022744086

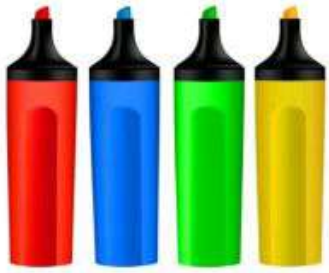

4

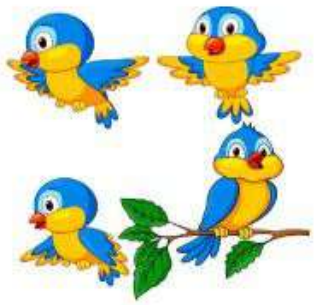

4

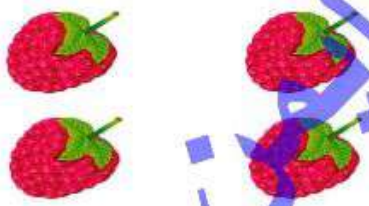

Four	4

4

Say and trace;

4

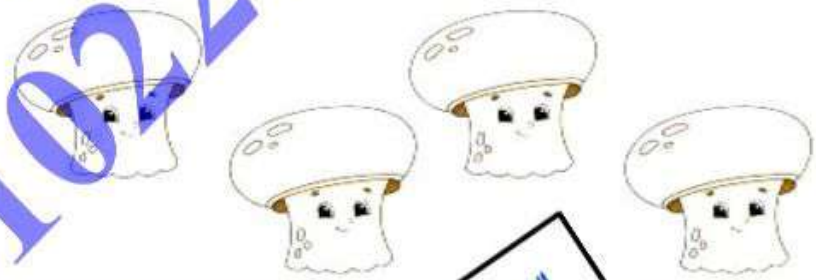

4

4

4

4

أ / أيمن جابر كامل 01022744086

سعر المذكرة و عليها بياناتك فقط ٦٠ جنيها
ترسل على فودافون كاش تصلك pdf على
الواتس وتوجد جميع المراحل حساب وماث

Circle number 4;

4 - A - 3 - 4 - 2 - 5

0 - A - 4 - B - 7 - 4

Count and write the number;

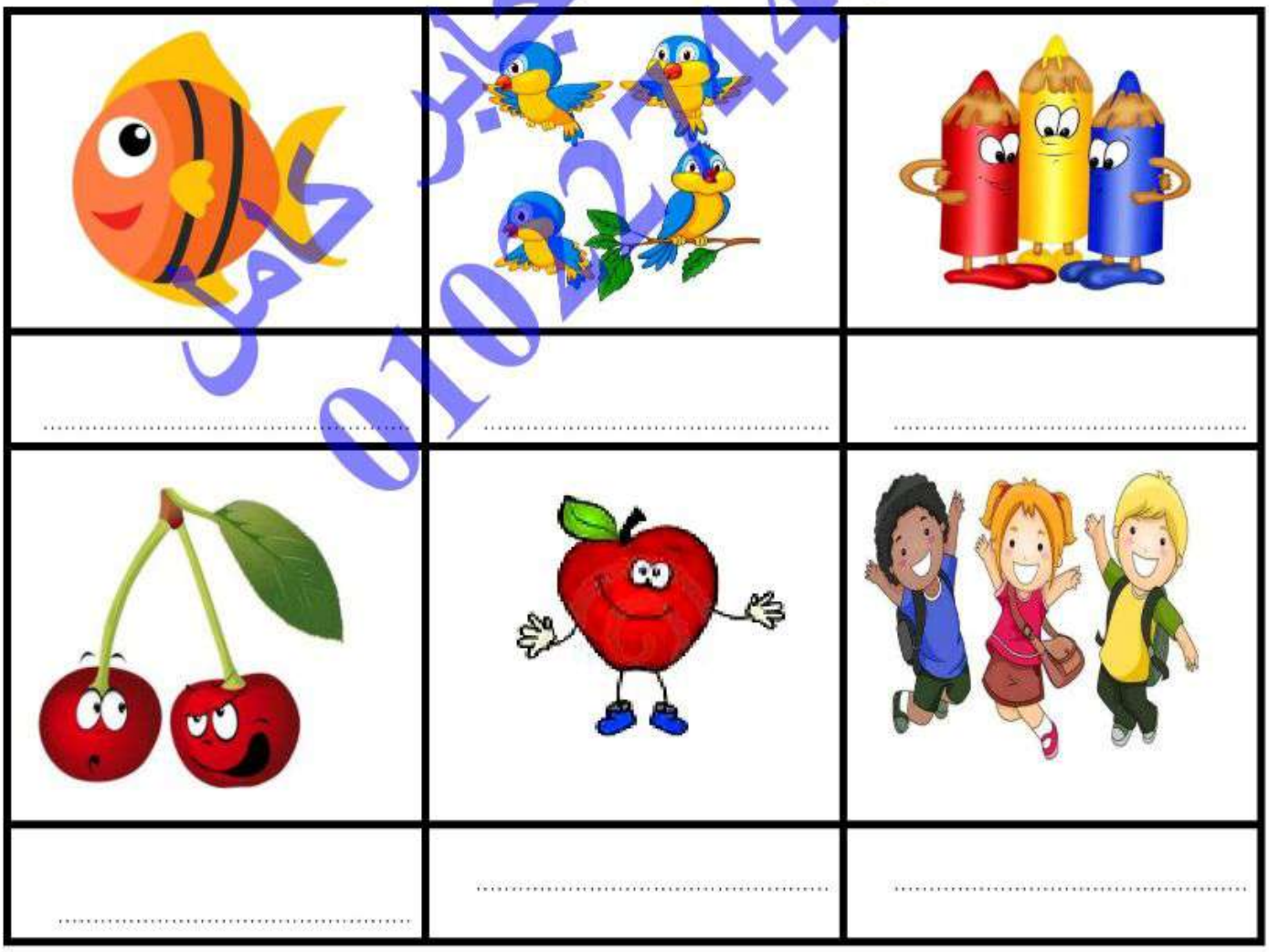

أ/ أيمن جابر كامل 01022744086

Circle the group that has 4 elements;

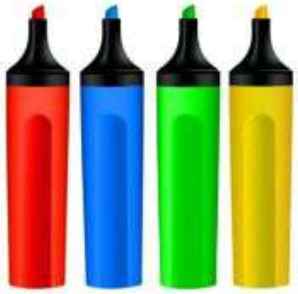

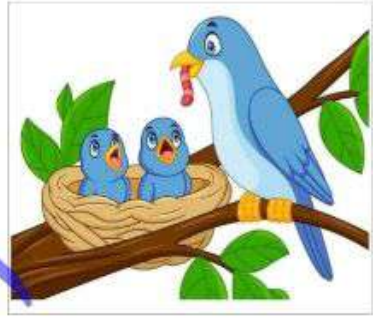

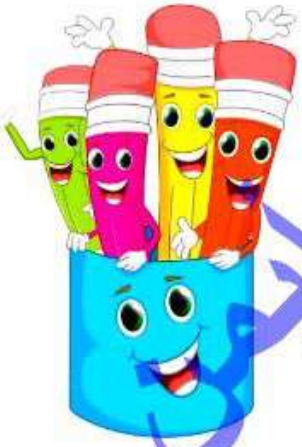

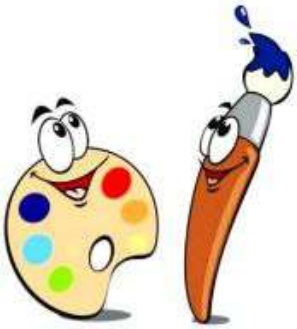

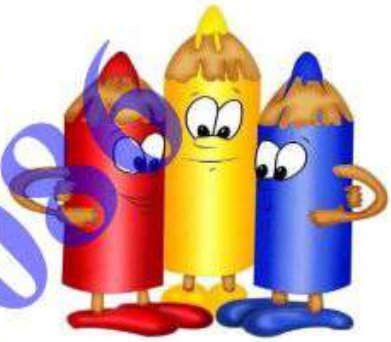

Count and write the number;

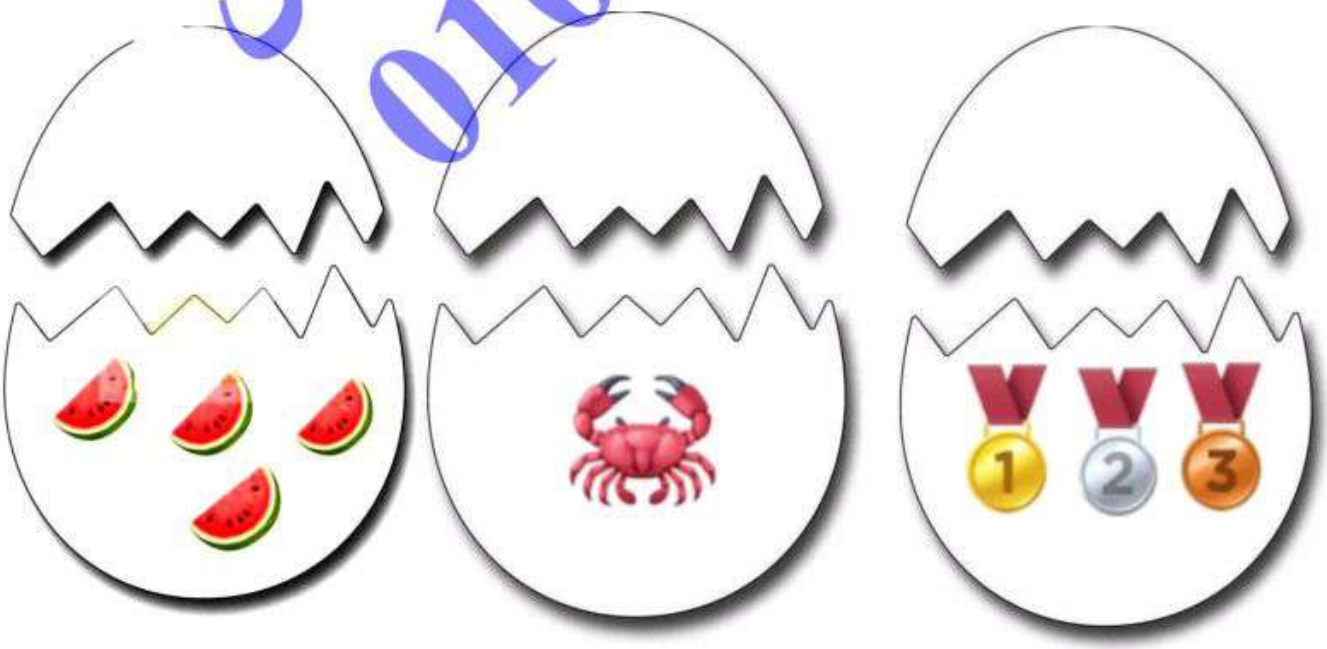

أ / أيمن جابر كامل 01022744086

Count and circle the correct number;

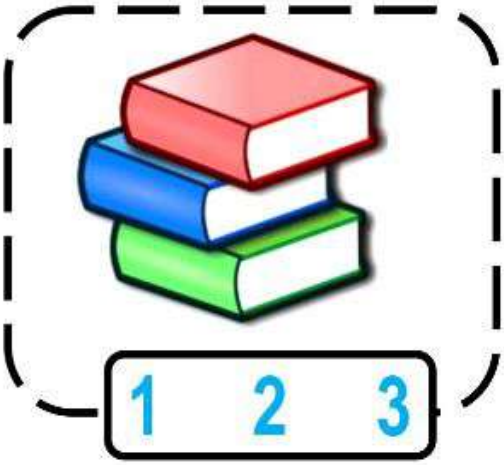

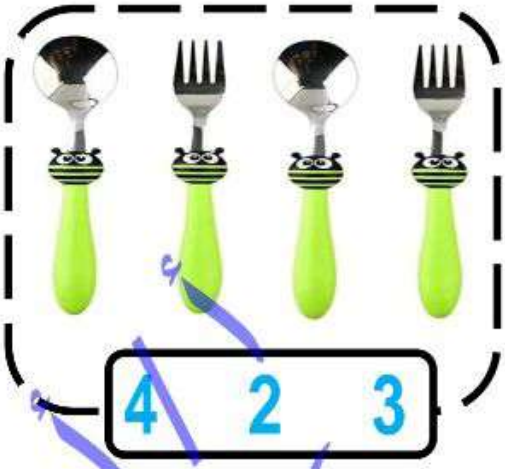

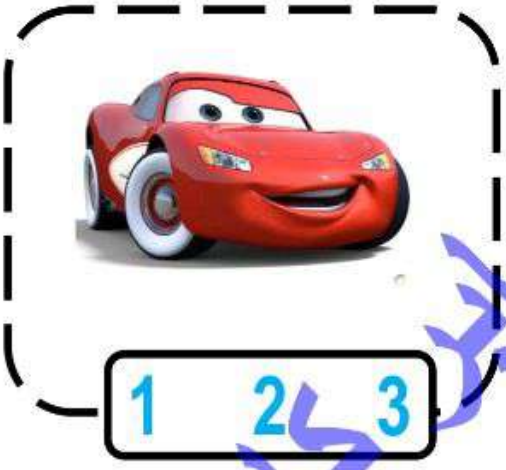

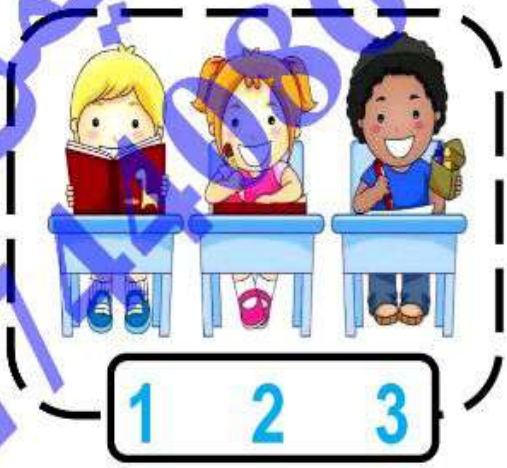

أ / أيمن جابر كامل 01022744086

Count and write the number;

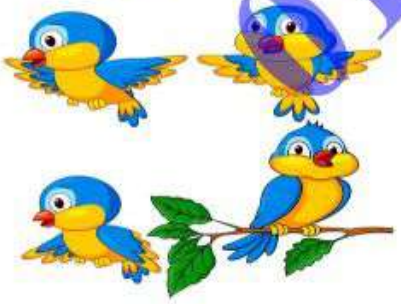

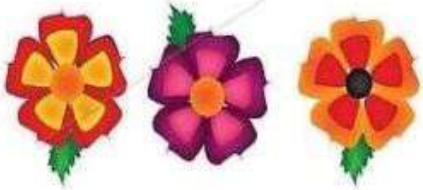

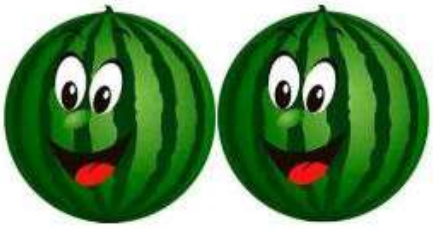

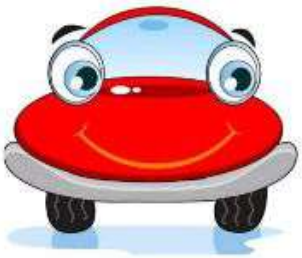

Look and colour only 4 each row;

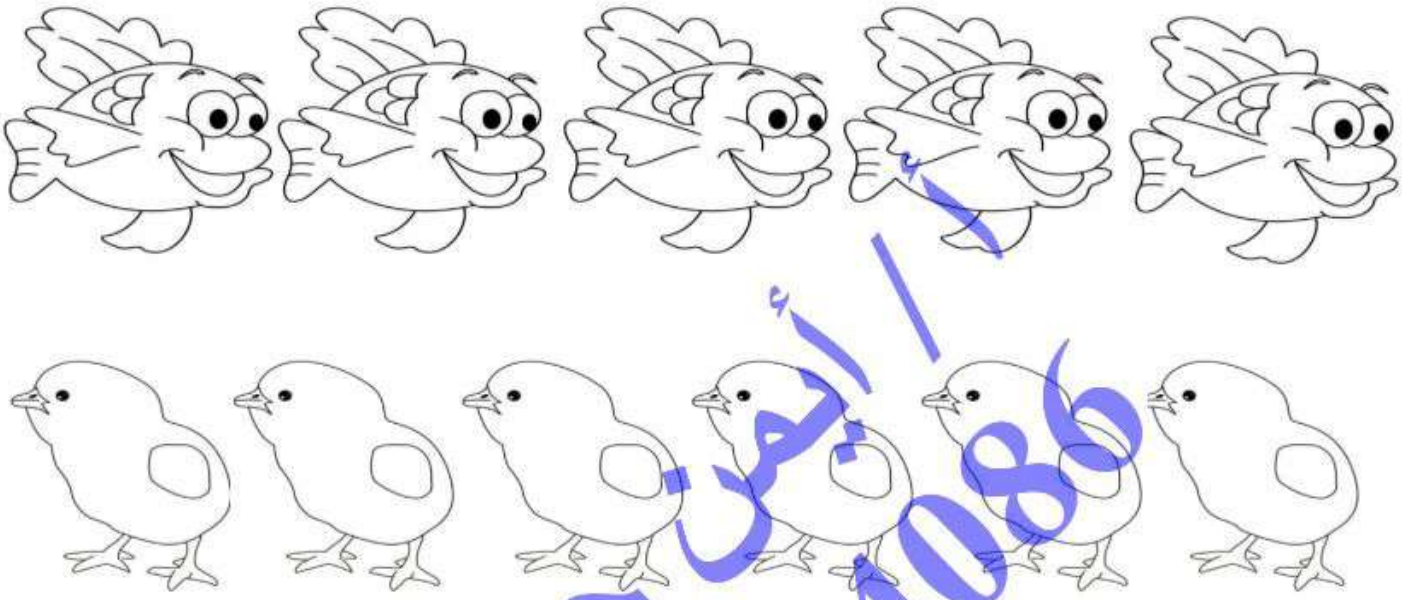

Count and match;

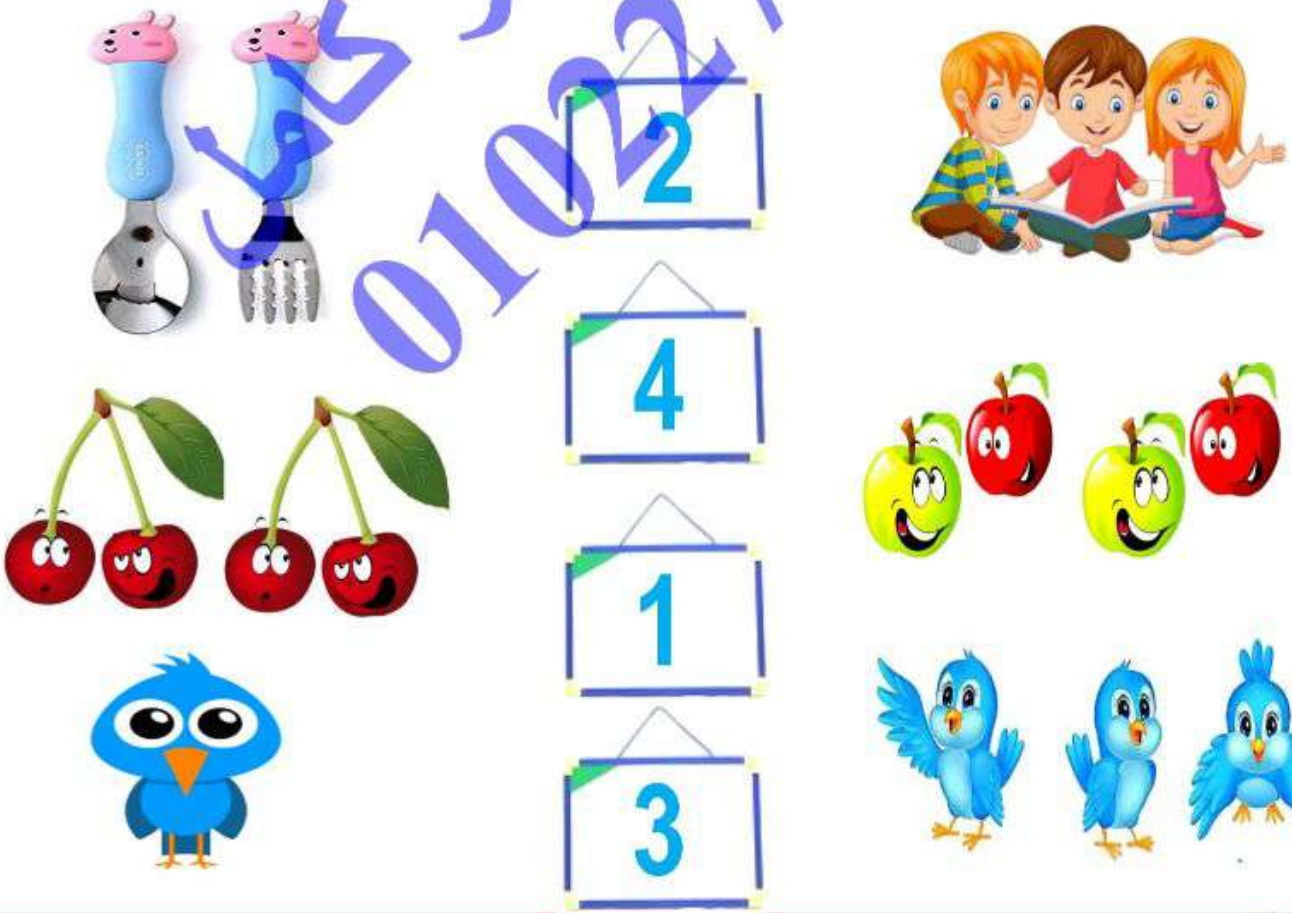

أ / أيمن جابر كامل 01022744086

Colour and write the number;

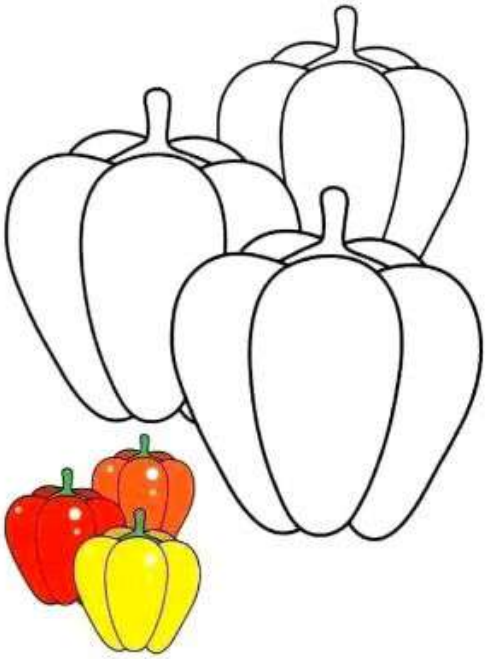

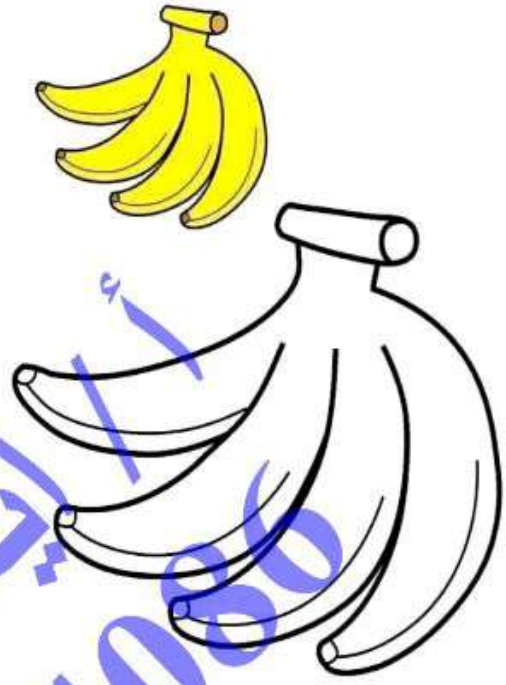

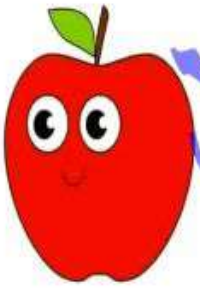

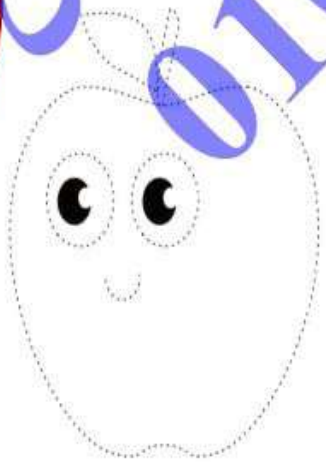

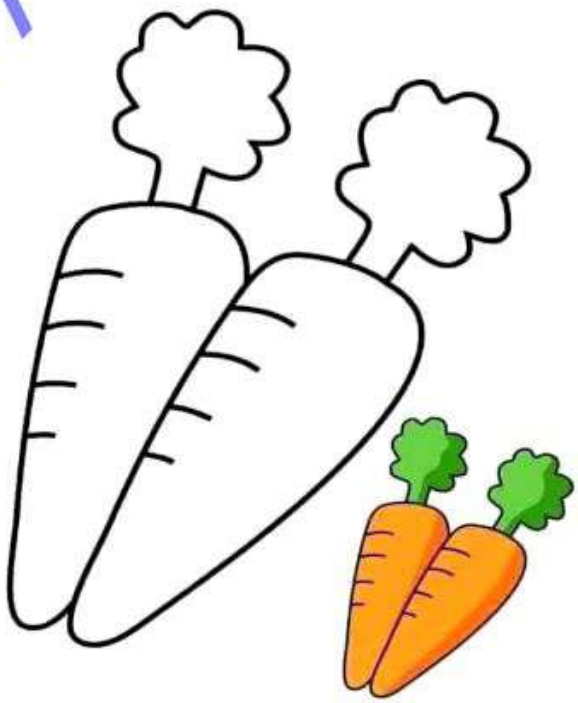

أ/ أيمن جابر كامل 01022744086

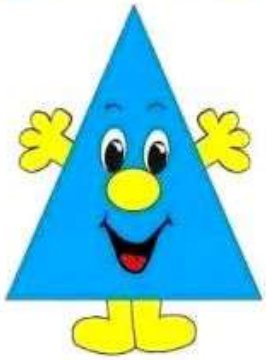

Triangle

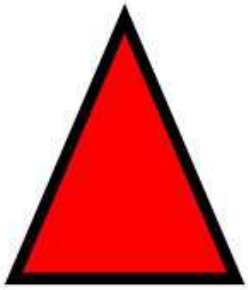

Trace to draw the triangle;

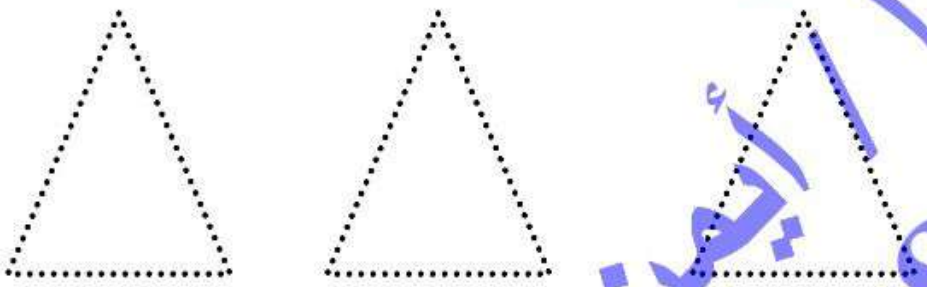

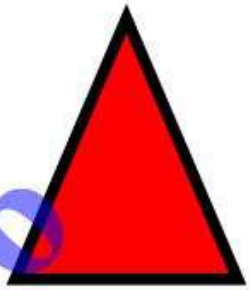

Colour the triangle;

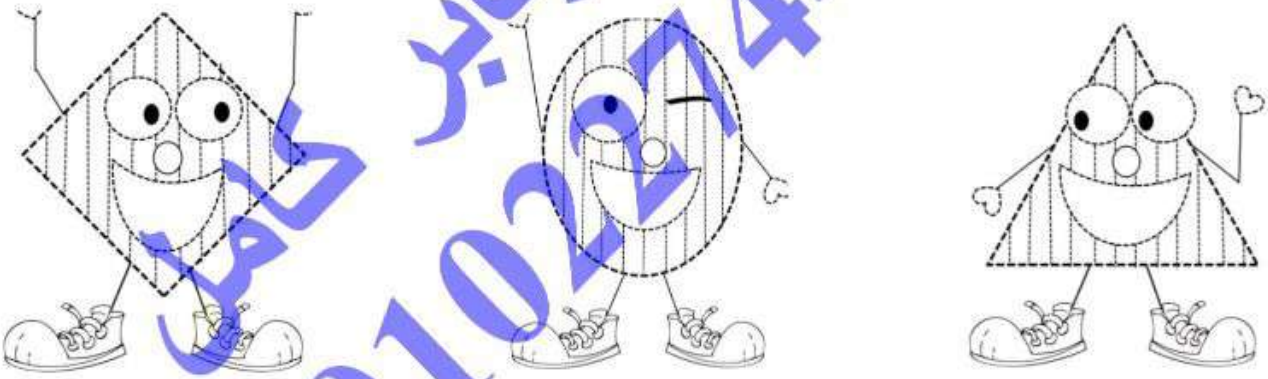

Circle the triangle;

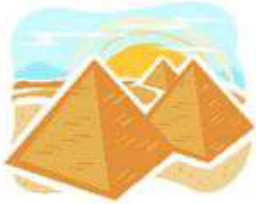

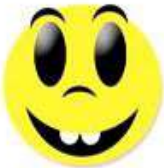

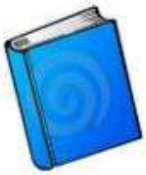

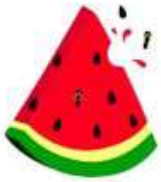

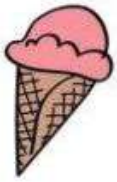

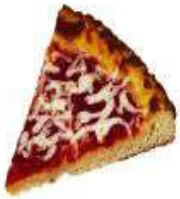

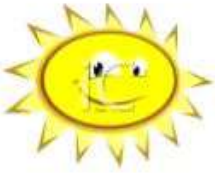

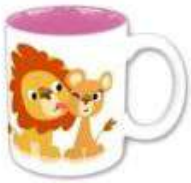

أ / أيمن جابر كامل 01022744086

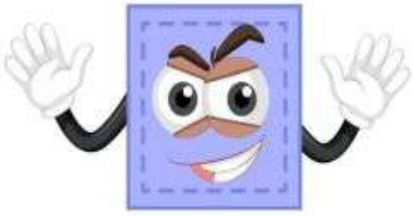

Square

Trace to draw the square;

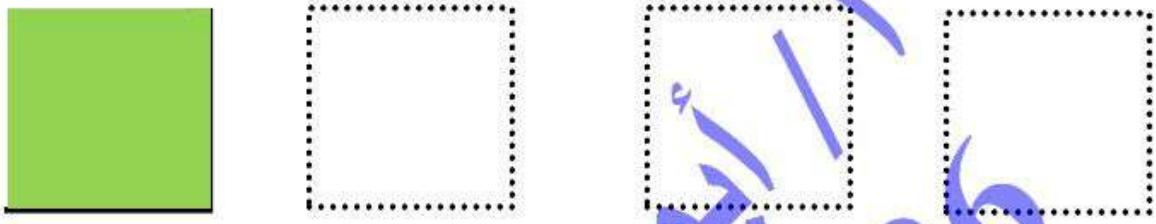

Colour the square;

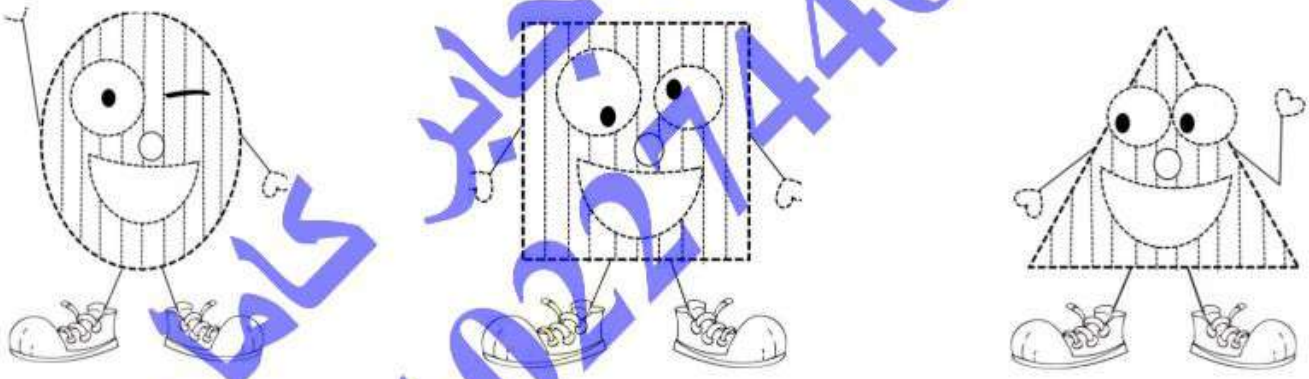

Circle the square;

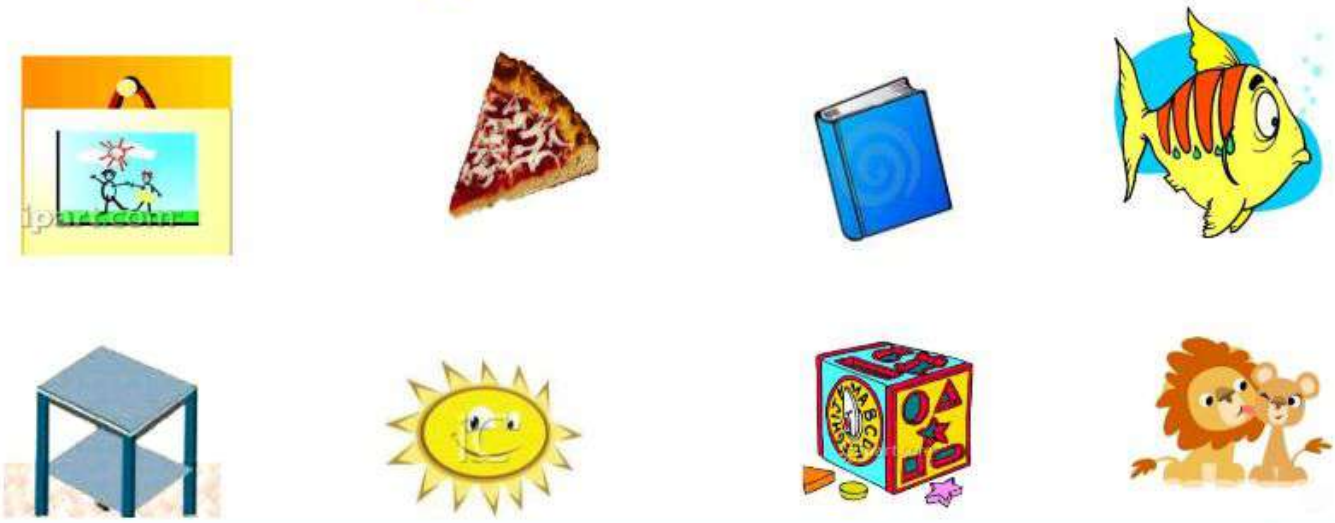

أ / أيمن جابر كامل 01022744086

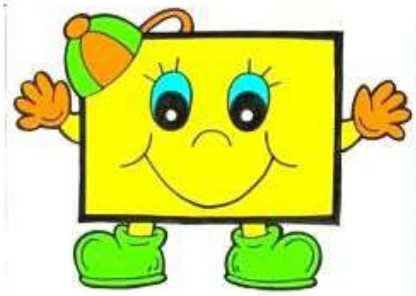

Rectangle

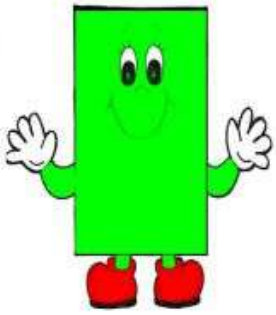

Trace to draw the rectangle;

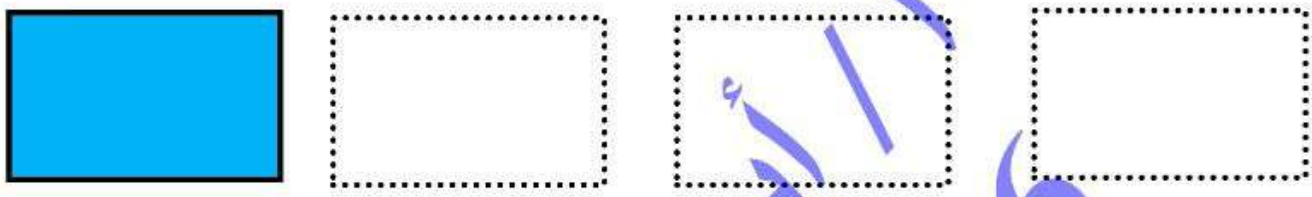

Colour the rectangle;

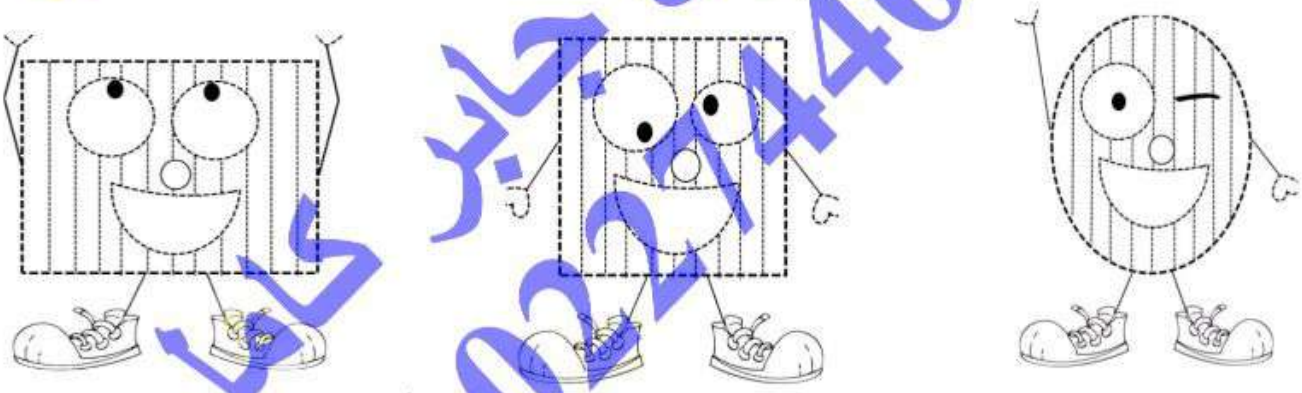

Circle the rectangle;

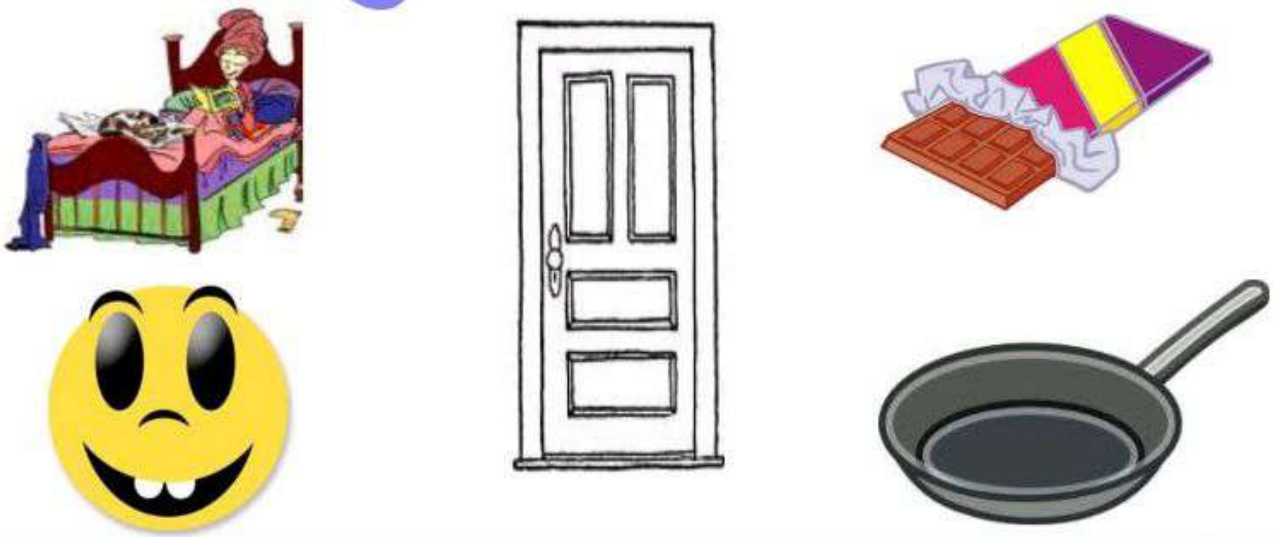

أ / أيمن جابر كامل 01022744086

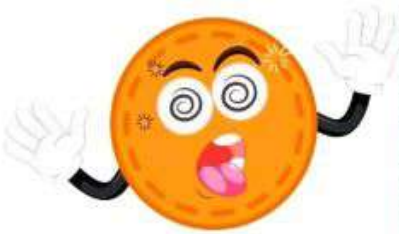

Circle

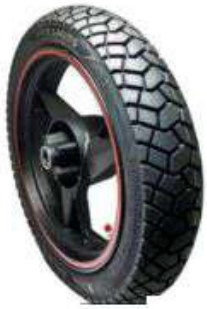

Trace to draw the circle;

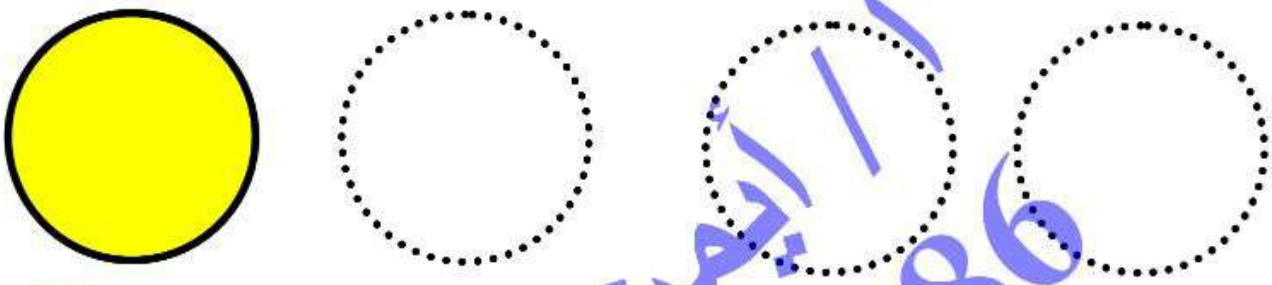

Colour the circle;

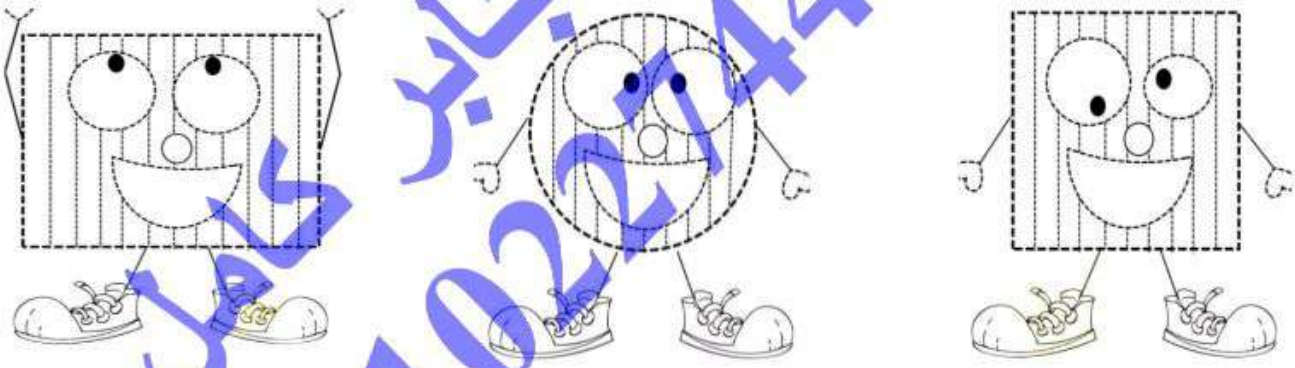

Circle the circle;

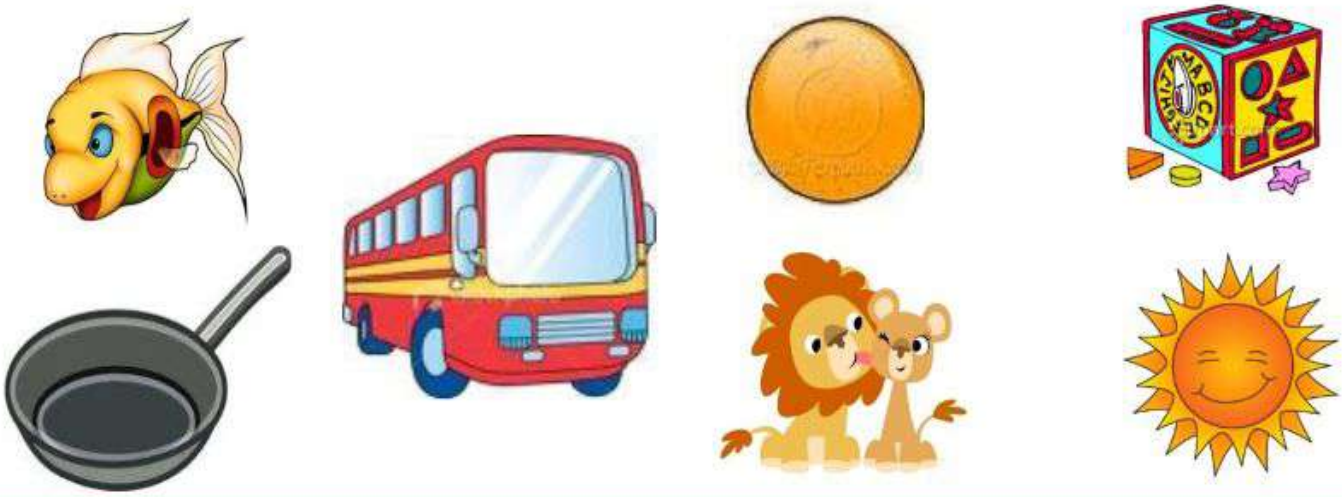

أ / أيمن جابر كامل 01022744086

Colour as in the example;

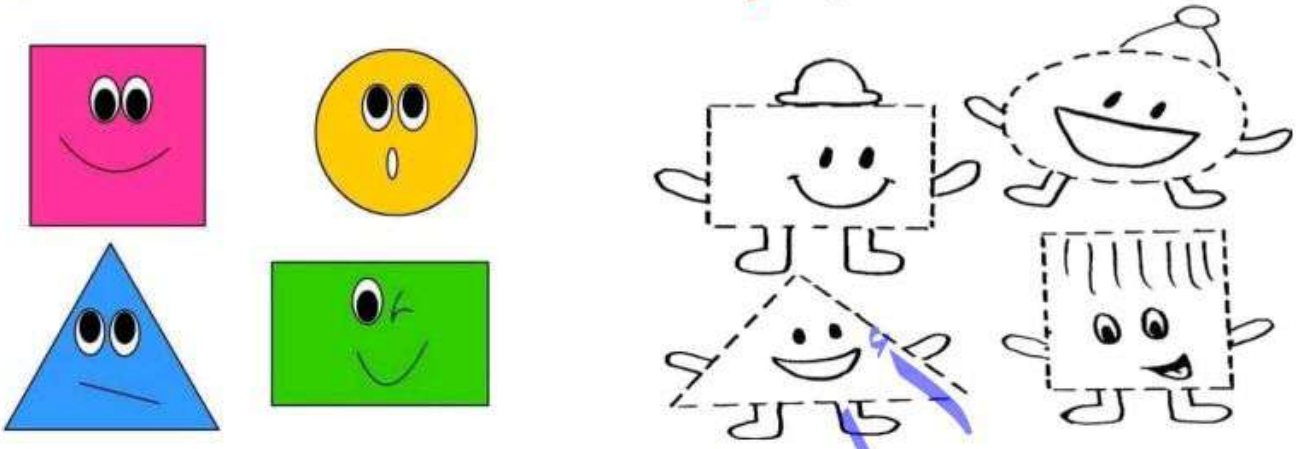

Look and colour ;

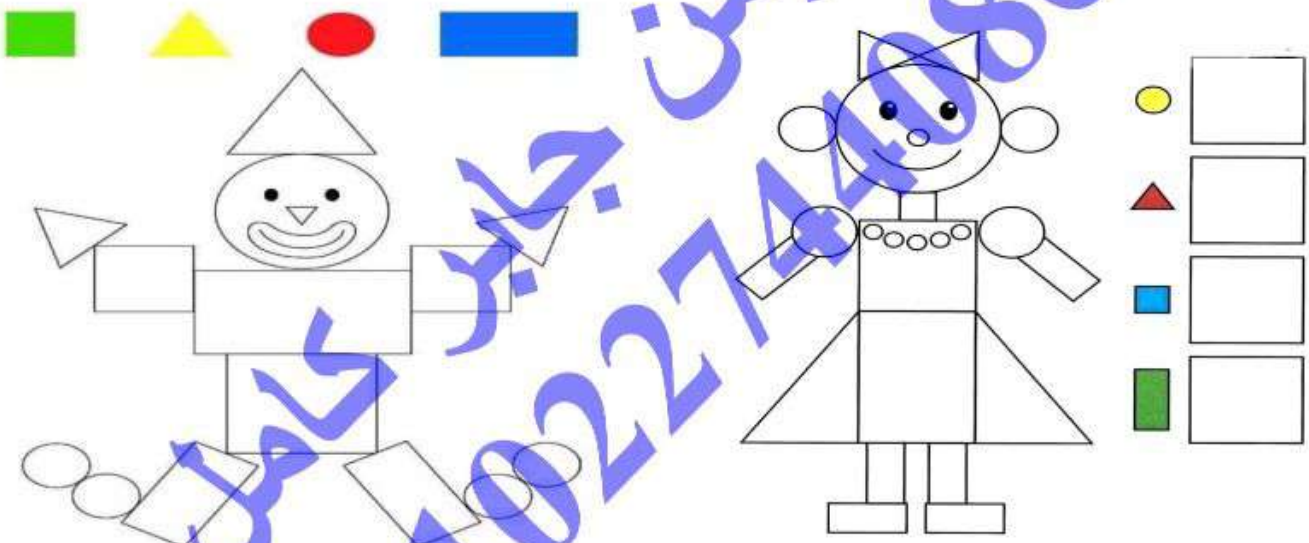

Look and match;

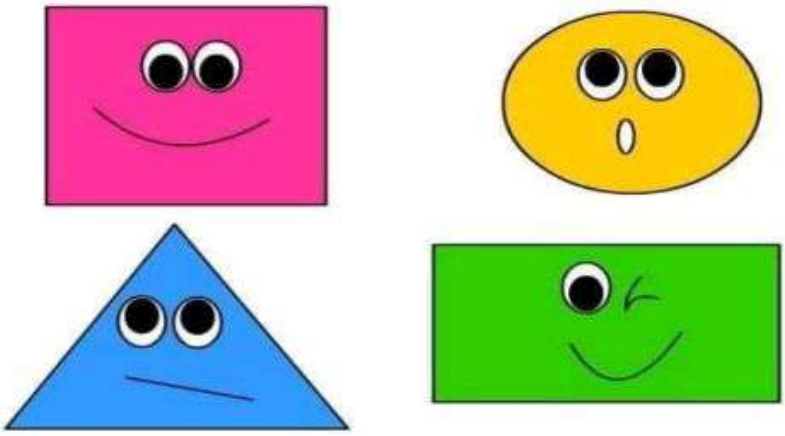

Circle

Rectangle

Square

Triangle

أ / أيمن جابر كامل 01022744086

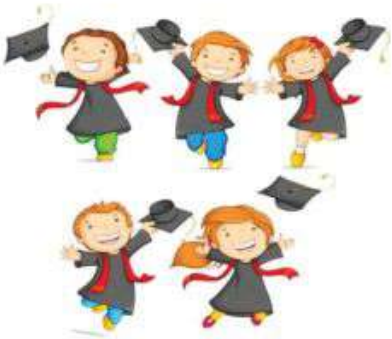

5

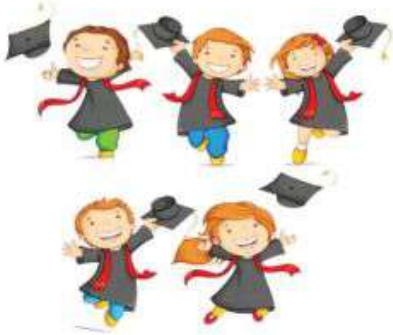

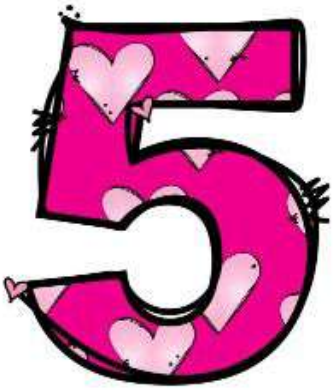

Five	5

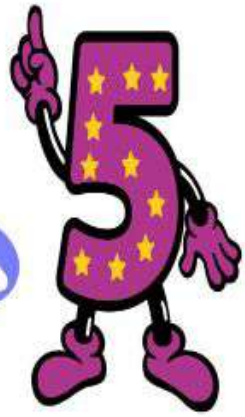

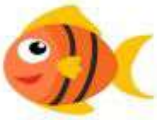

Say and trace:

5

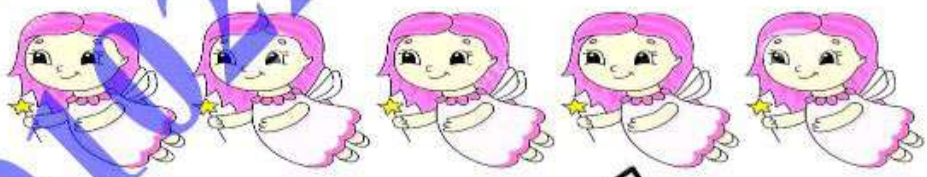

5 5 5 5 5 5 5 5

5 5 5 5 5

5 5 5 5 5 5 5

5 5 5

سعر المذكرة وعليها بياناتك فقط ٦٠ جنيهًا
ترسل على فودافون كاش تصلك pdf على
الواتس وتوجد جميع المراحل حساب وماث

أ/ أيمن جابر كامل 01022744086

Circle number 5;

5 - A - 5 - 4 - 2 - 5

0 - A - 5 - B - 5 - 3

Count and write the number;

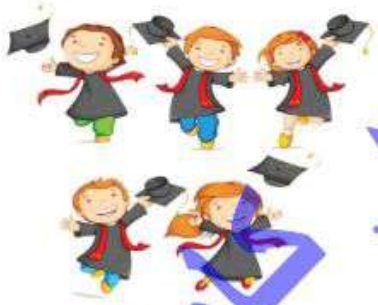	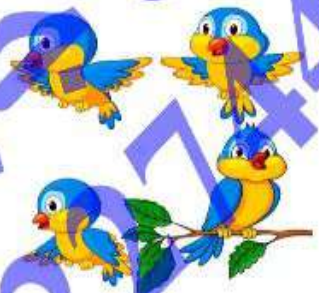	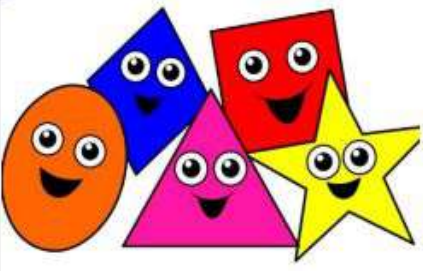
.....	.....	.....
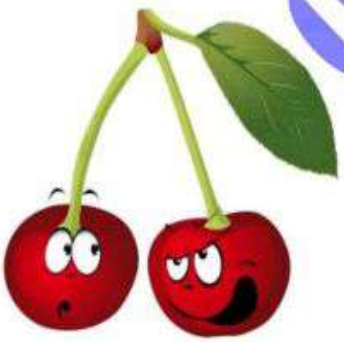	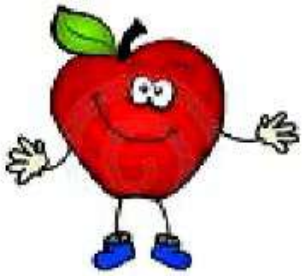	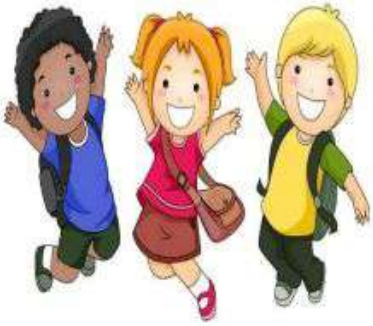
.....	.....	.....

أ / أيمن جابر كامل 01022744086

Circle the group that has 5 elements;

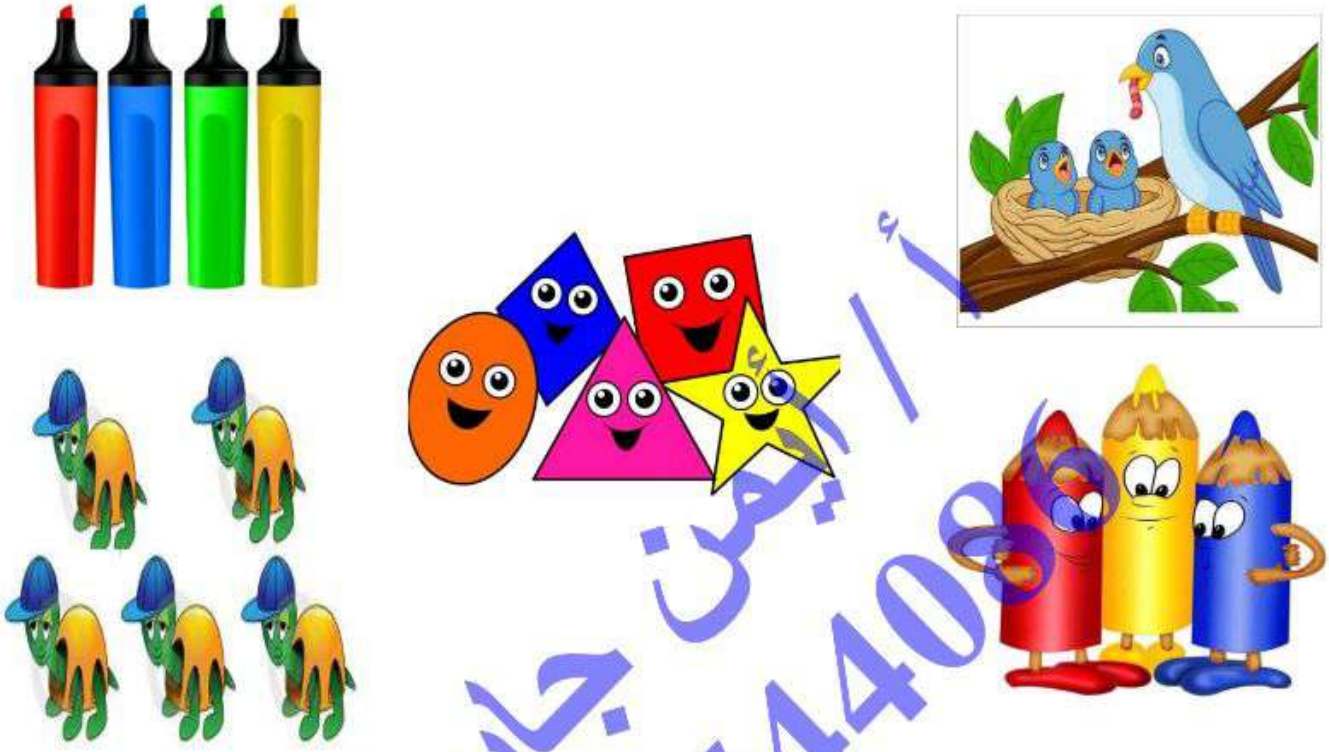

أ / أيمن جابر كامل 01022744086

Circle the group that has 5 elements;

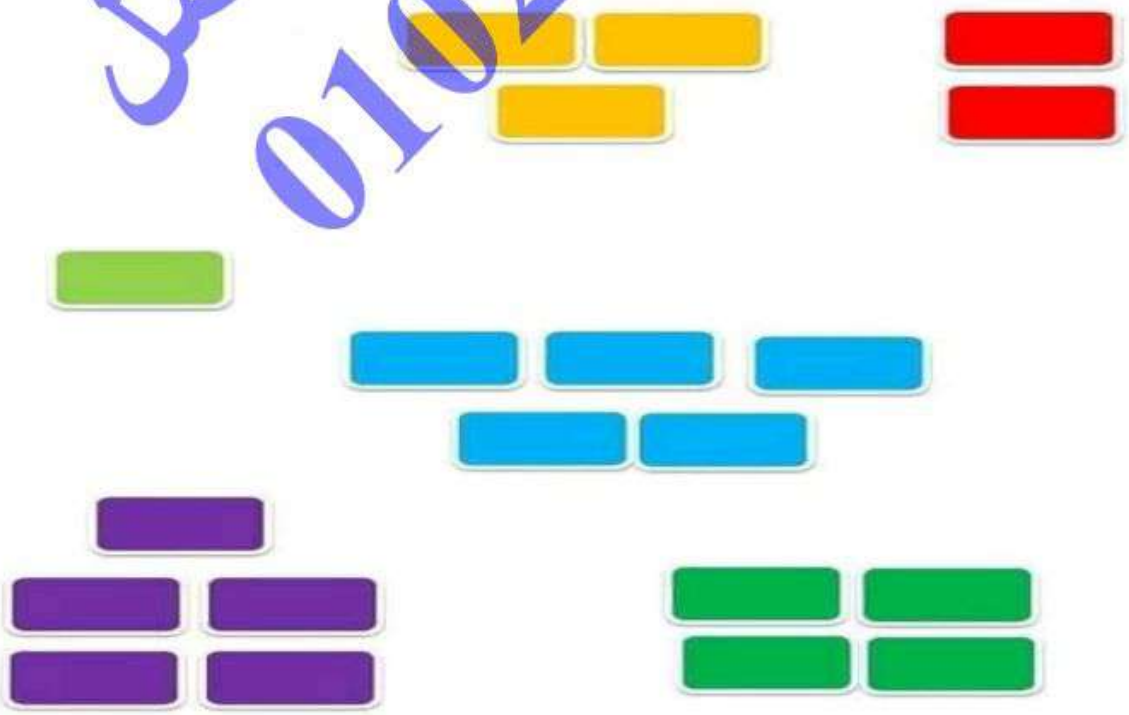

Count and circle the correct number;

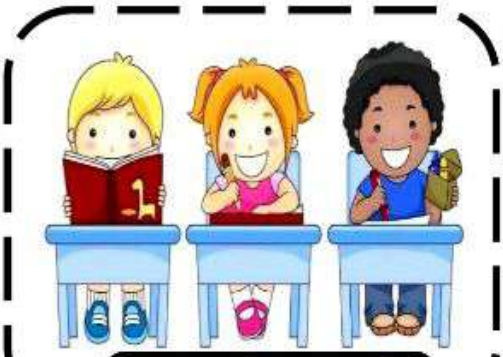

1 2 3

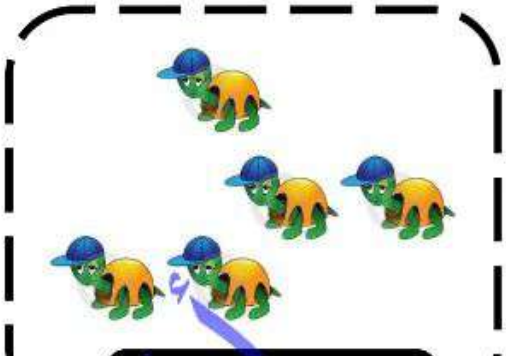

5 2 3

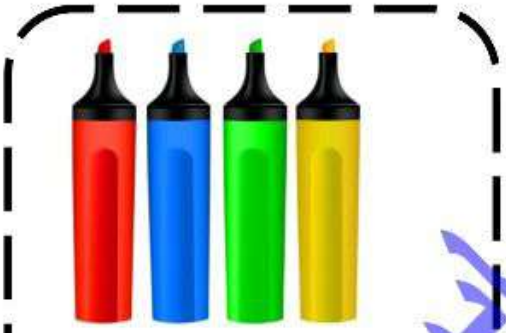

1 4 3

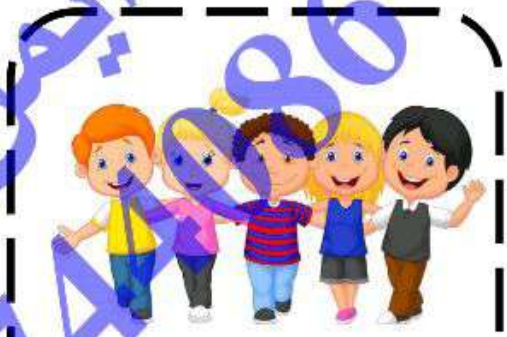

3 2 5

أ / أيمن جابر كامل 01022744086

Count and write the number;

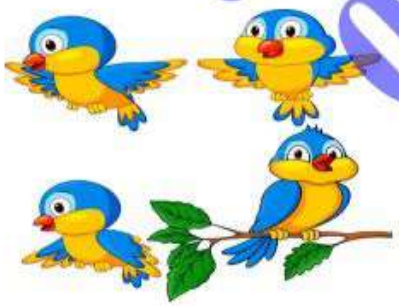

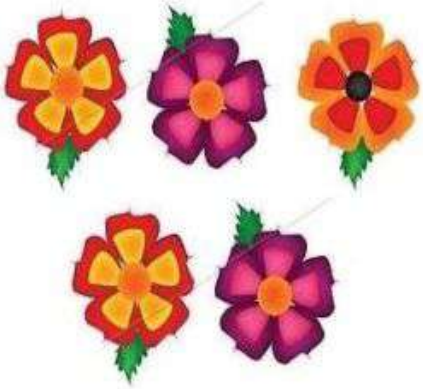

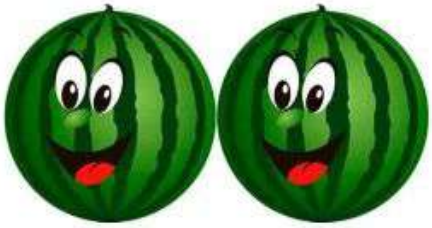

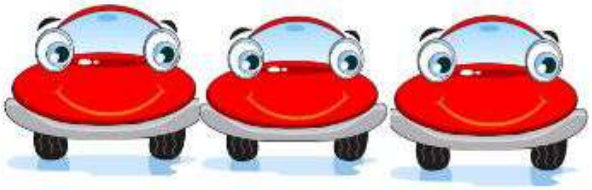

Look and colour only 5 each row;

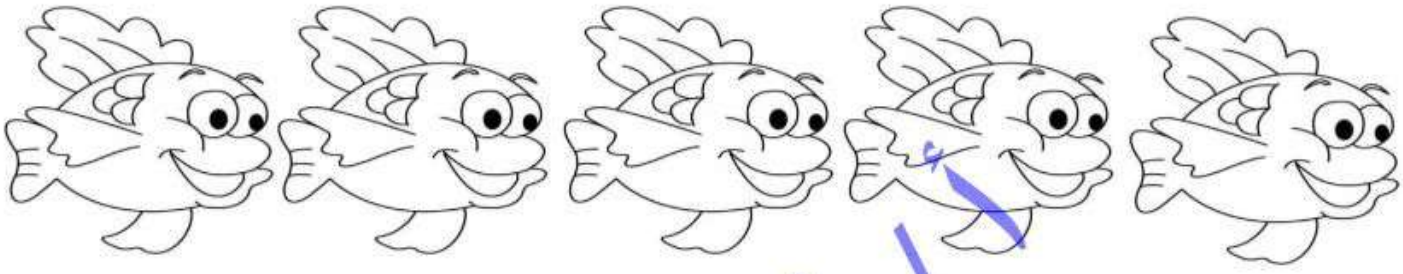

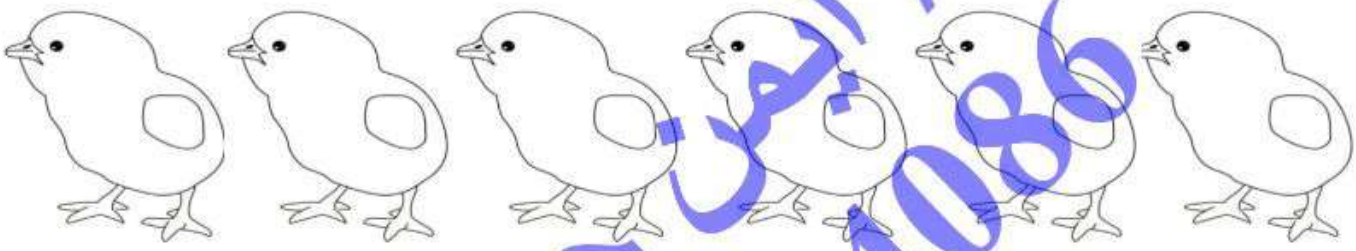

Count and match;

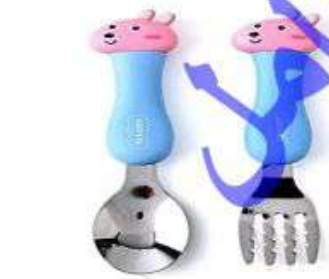

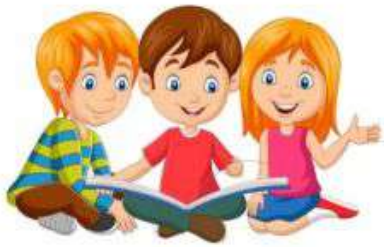

2

5

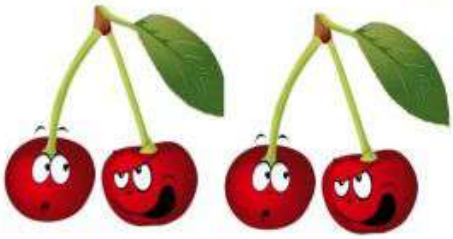

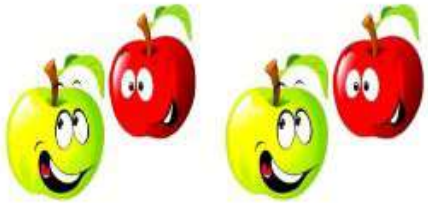

4

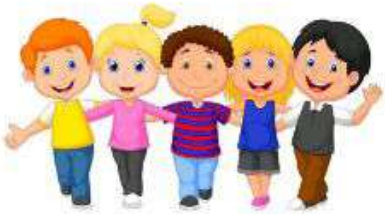

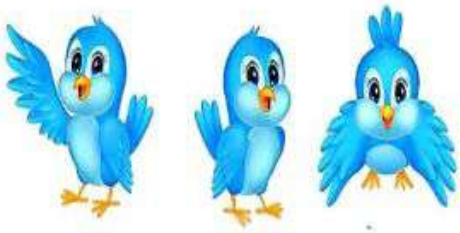

3

أ / أيمن جابر كامل 01022744086

Look and complete:

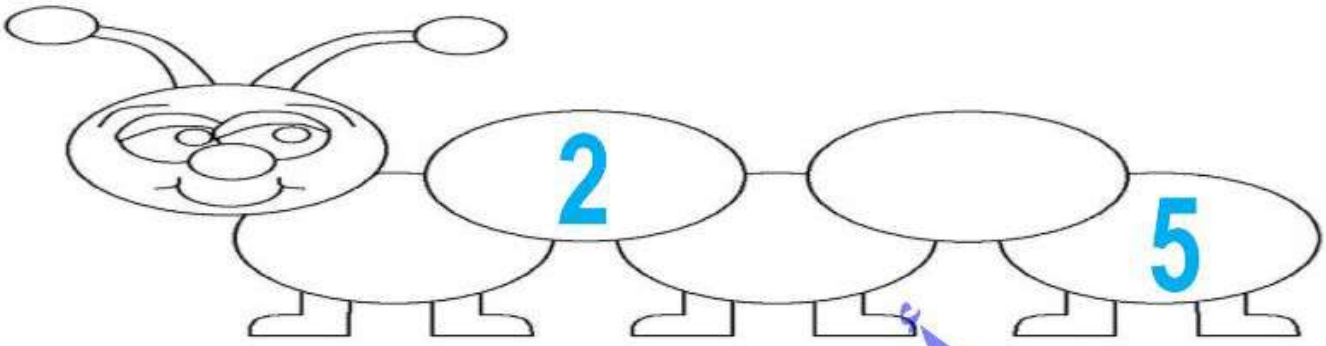

Look and draw dots according to the given number:

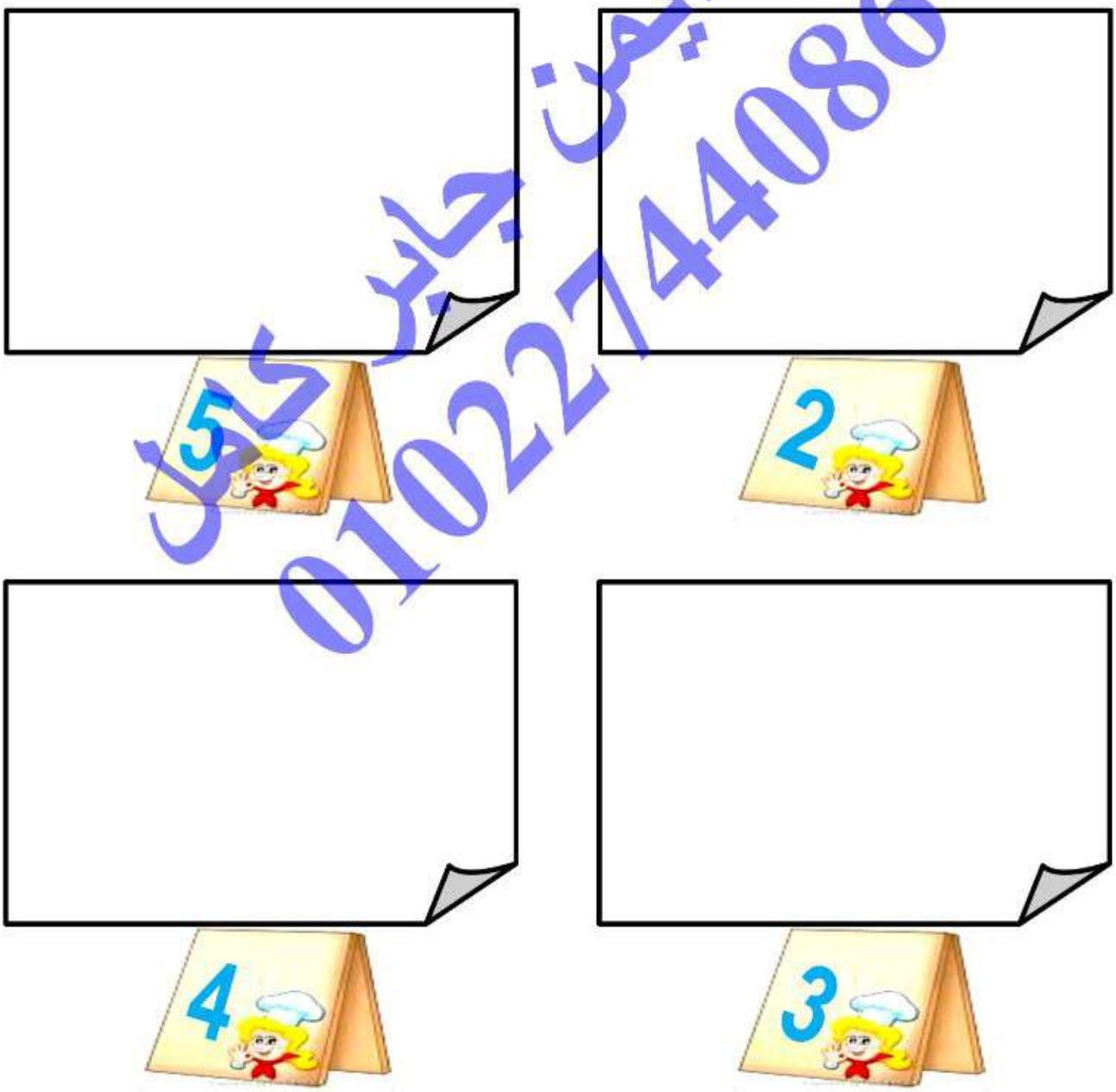

أ / أيمن جابر كامل 01022744086

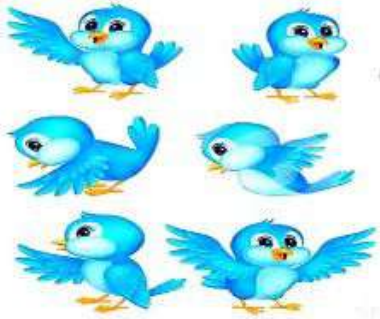

6

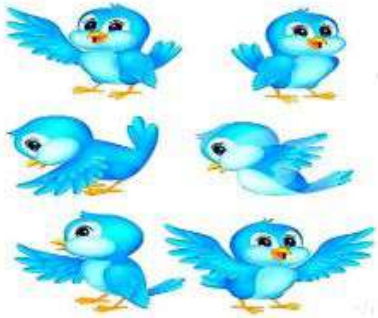

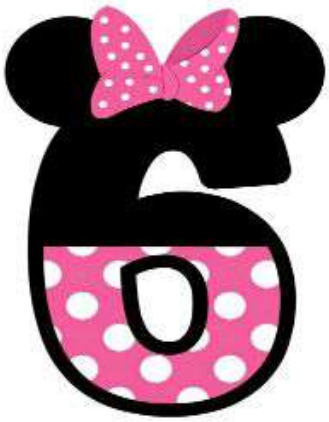

Six	6

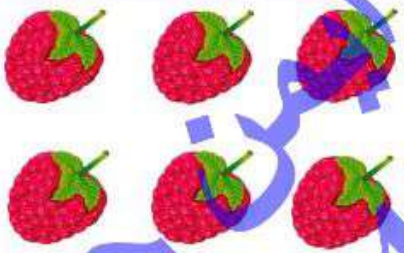

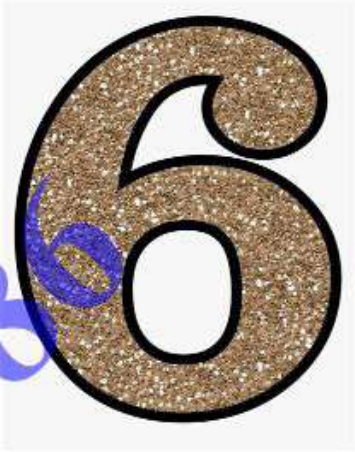

أ/ أيمن جابر كامل 01022744086

Say and trace;

6

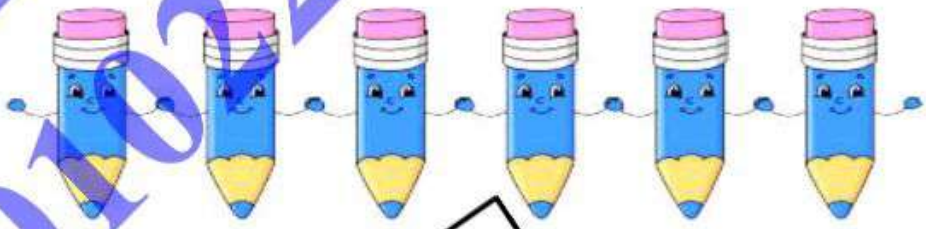

6

6

6

6

سعر المذكرة و عليها بياناتك فقط ٦٠ جنيها
ترسل على فودافون كاش تصلك pdf على
الواتس وتوجد جميع المراحل حساب وماث

Circle number 6;

6 - A - 6 - 4 - 2 - 6

0 - A - 6 - B - 6 - 3

Count and write the number;

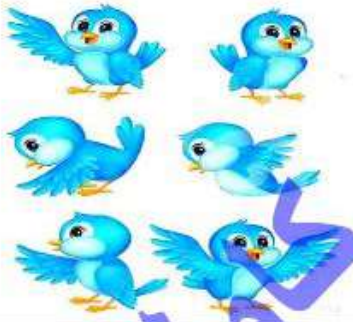	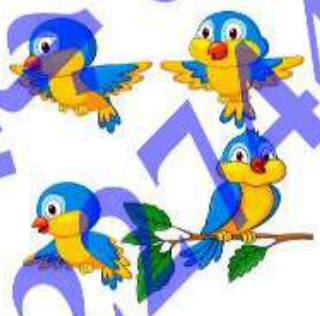	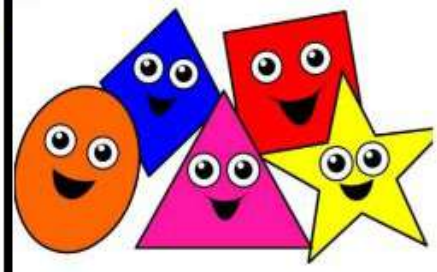
.....	.....	.....
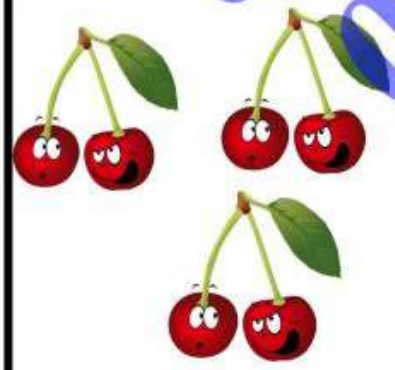	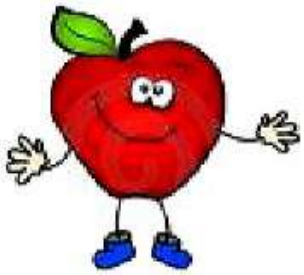	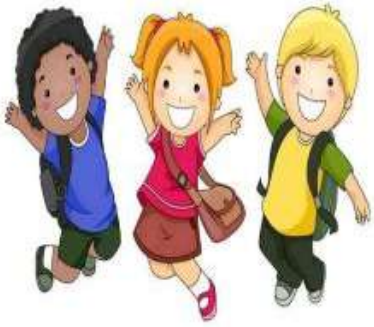
.....	.....	.....

أ / أيمن جابر كامل 01022744086

Circle the group that has 6 elements;

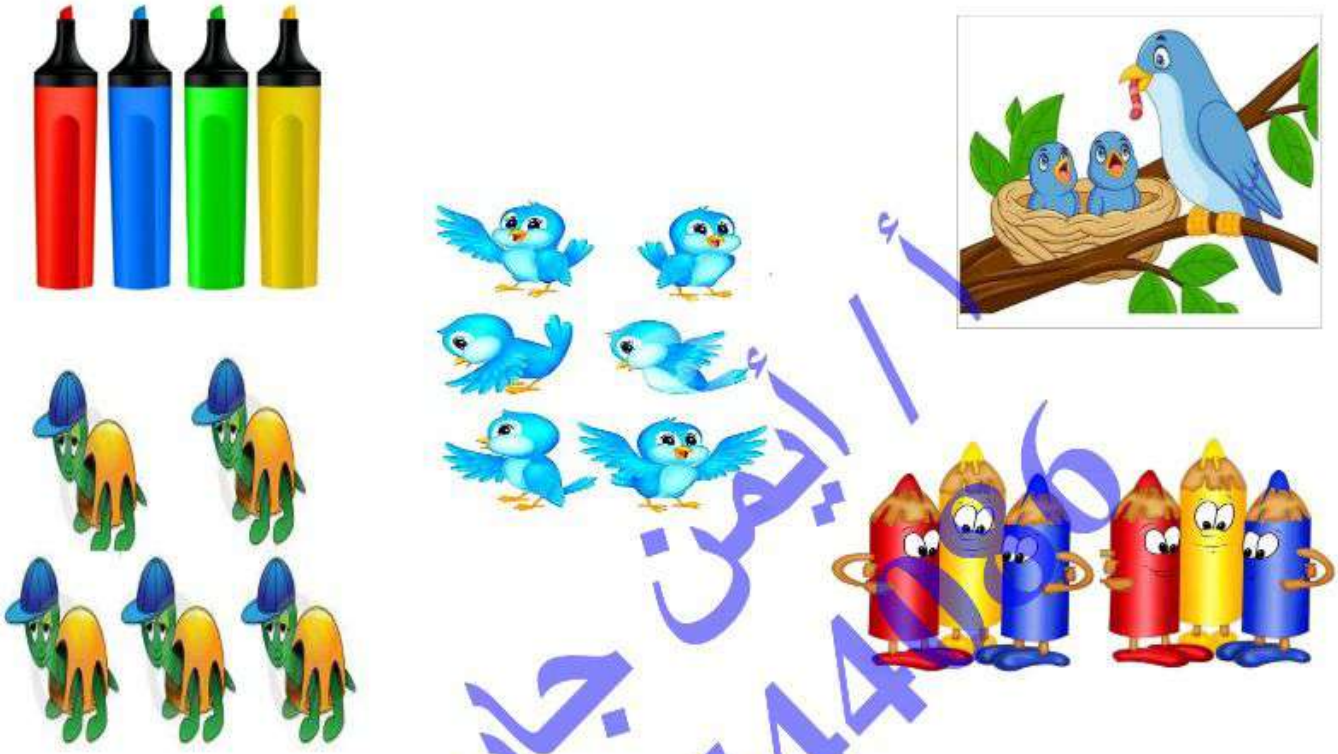

أ / أيمن جابر كامل 01022744086

Circle the group that has 6 elements;

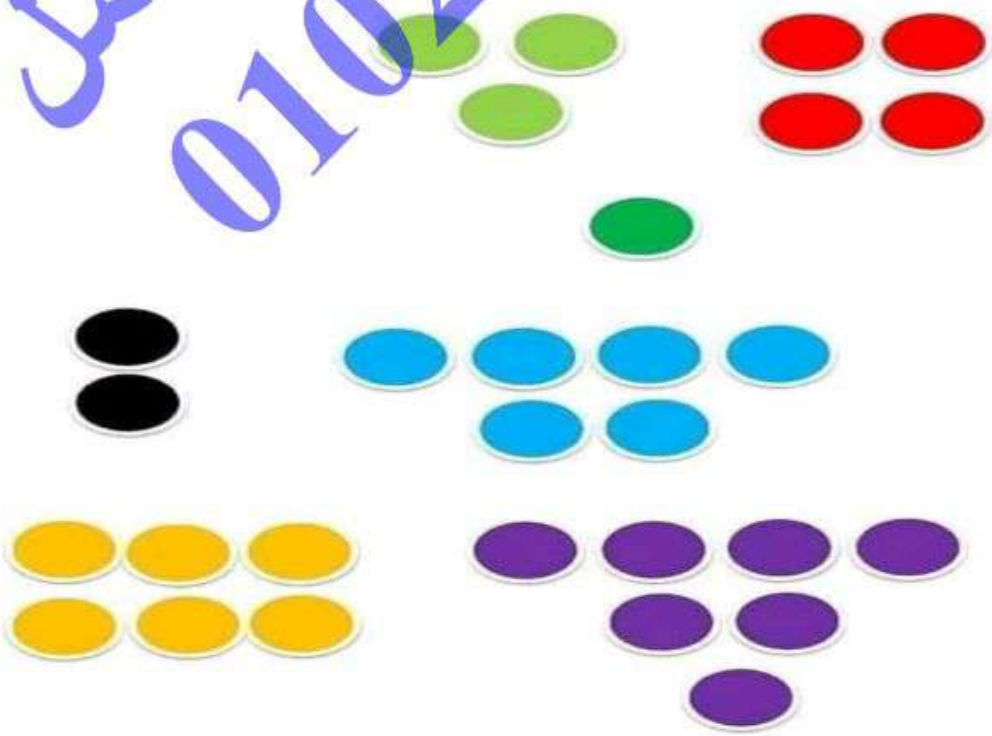

Count and circle the correct number;

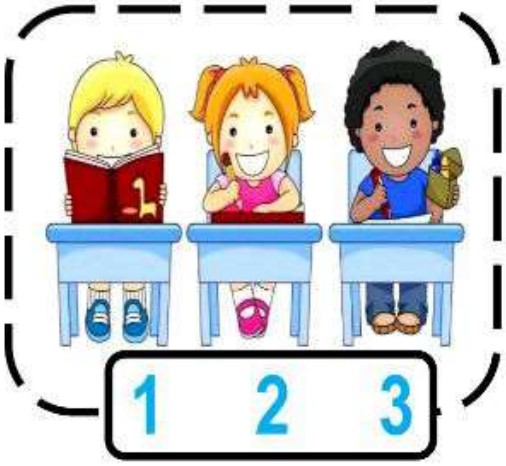

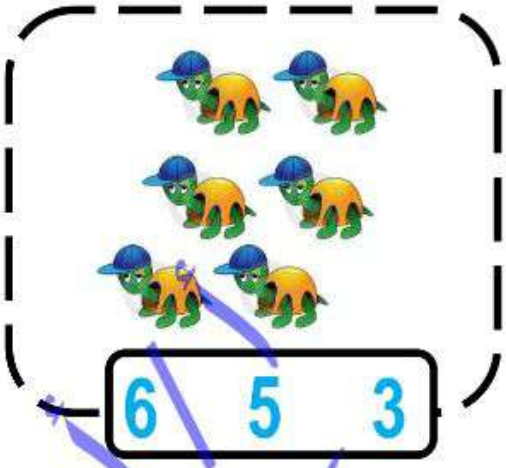

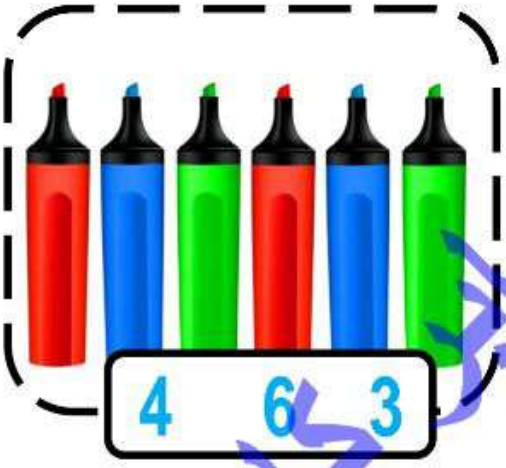

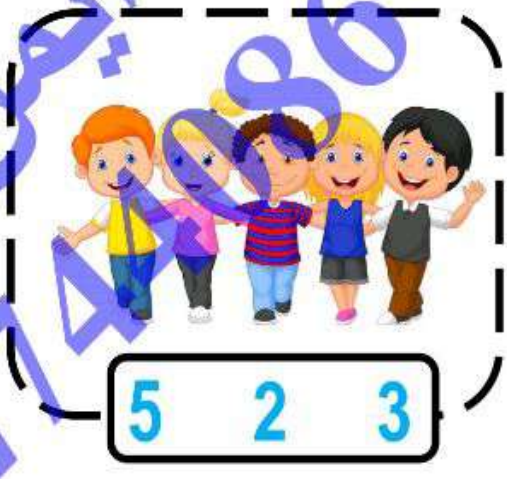

Count and write the number;

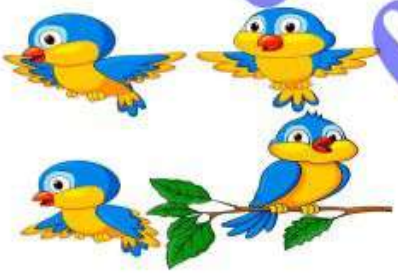

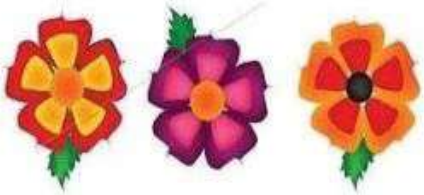

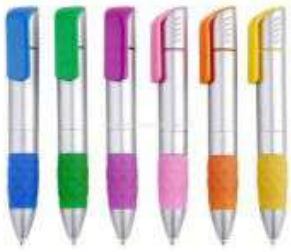

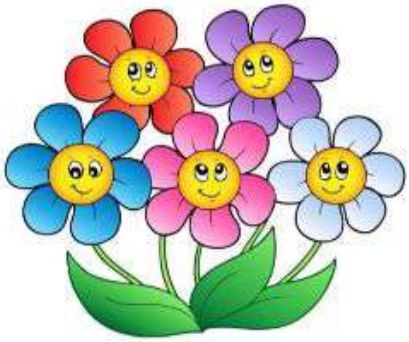

أ / أيمن جابر كامل 01022744086

Look and colour only 6 each row;

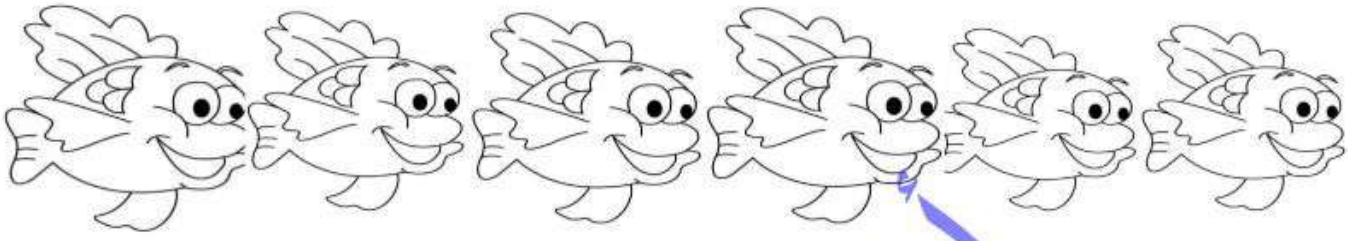

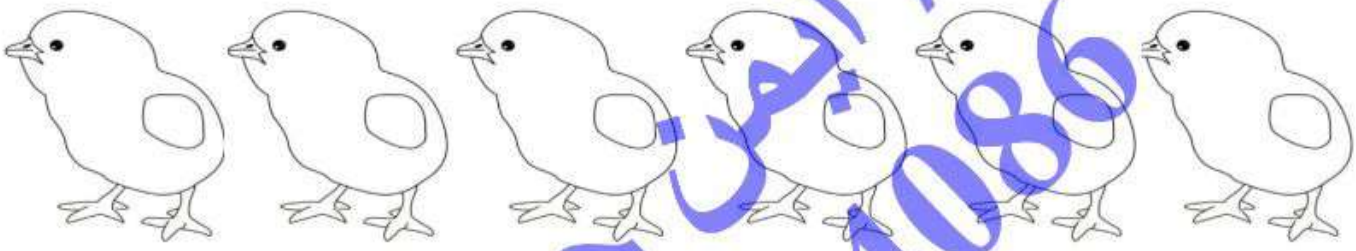

Count and match;

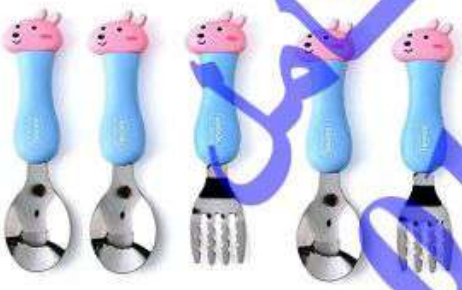

6

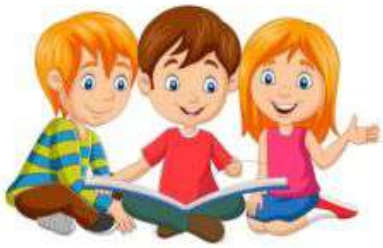

3

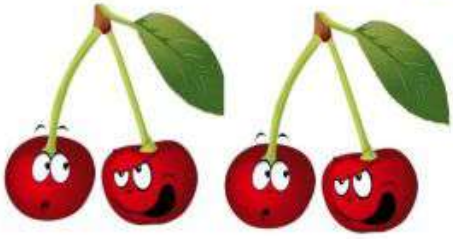

5

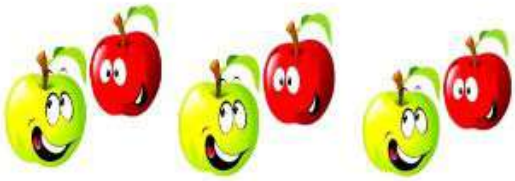

4

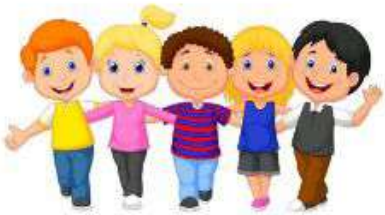

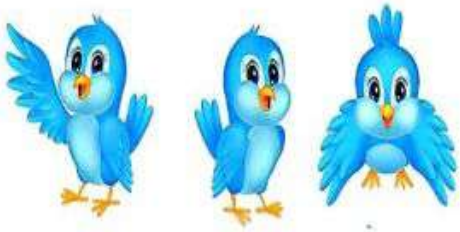

أ / أيمن جابر كامل 01022744086

Look and draw dots according to the given number:

4

6

3

1

أ/ أيمن جابر كامل 01022744086

Circle according to the given number;

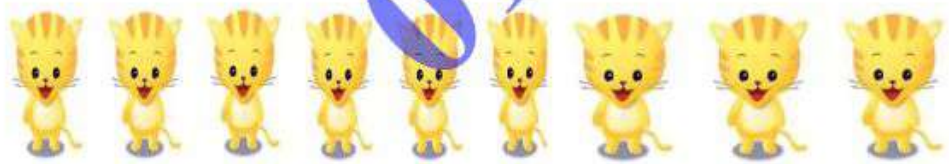

3

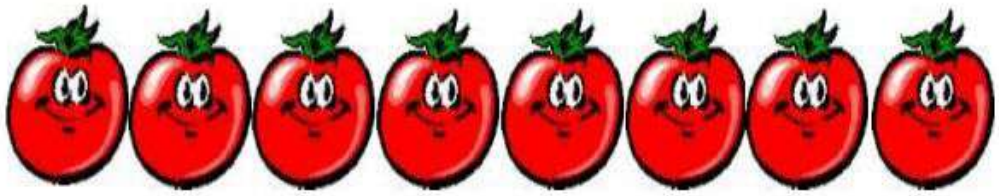

5

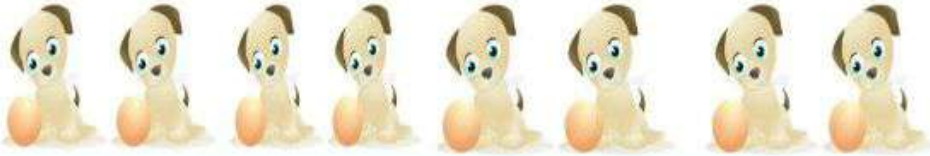

4

7

Seven	7

Say and trace;

SEVEN

7

7

7

7

سعر المذكرة وعليها بياناتك فقط ٦٠ جنيهًا
ترسل على فودافون كاش نصك pdf على
الواتس وتوجد جميع المراحل حساب وماث

أ / أيمن جابر كامل 01022744086

Circle number 7;

7 - A - 7 - 4 - 2 - 7

0 - A - 7 - B - 7 - 3

Count and write the number;

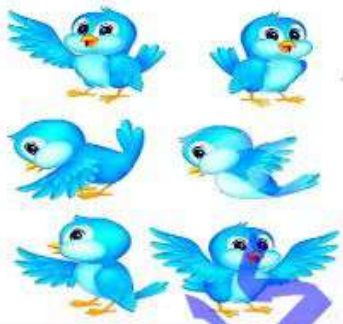	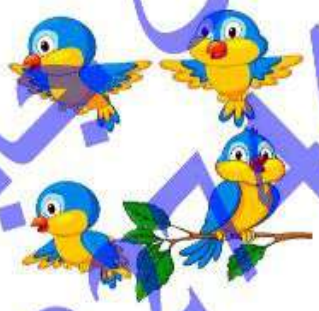	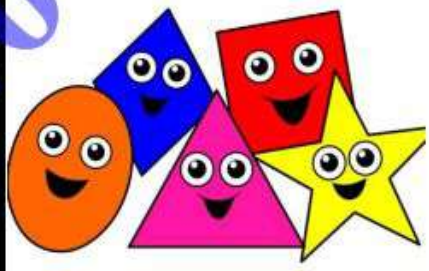
.....	.....	.....
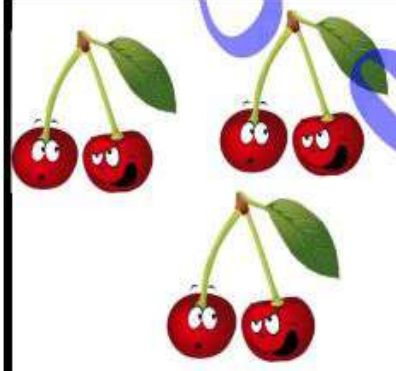	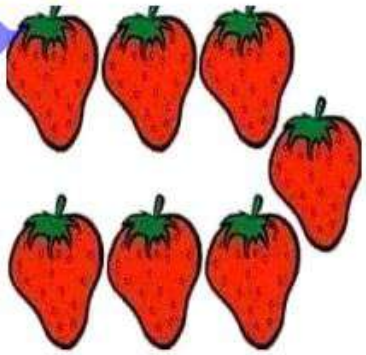	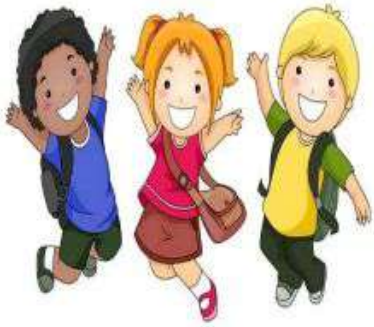
.....	.....	.....

أ / أيمن جابر كامل 01022744086

Circle the group that has 7 elements;

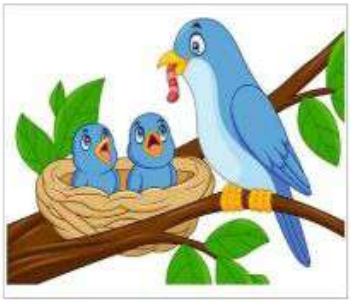

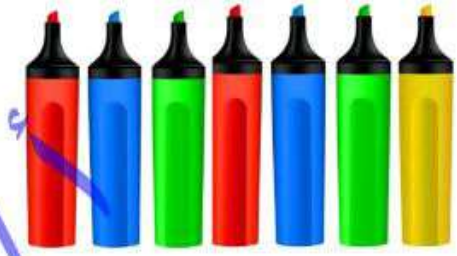

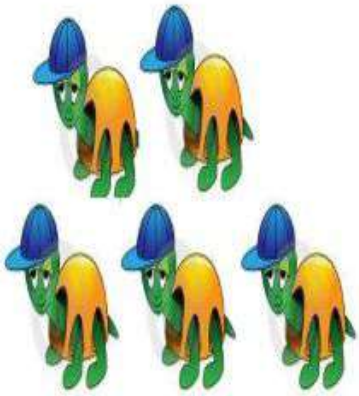

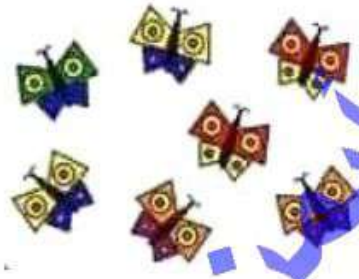

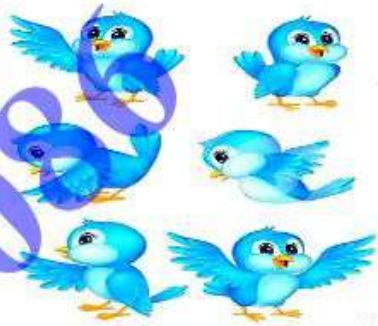

أ / أيمن جابر كامل 01022744086

Circle the group that has 7 elements;

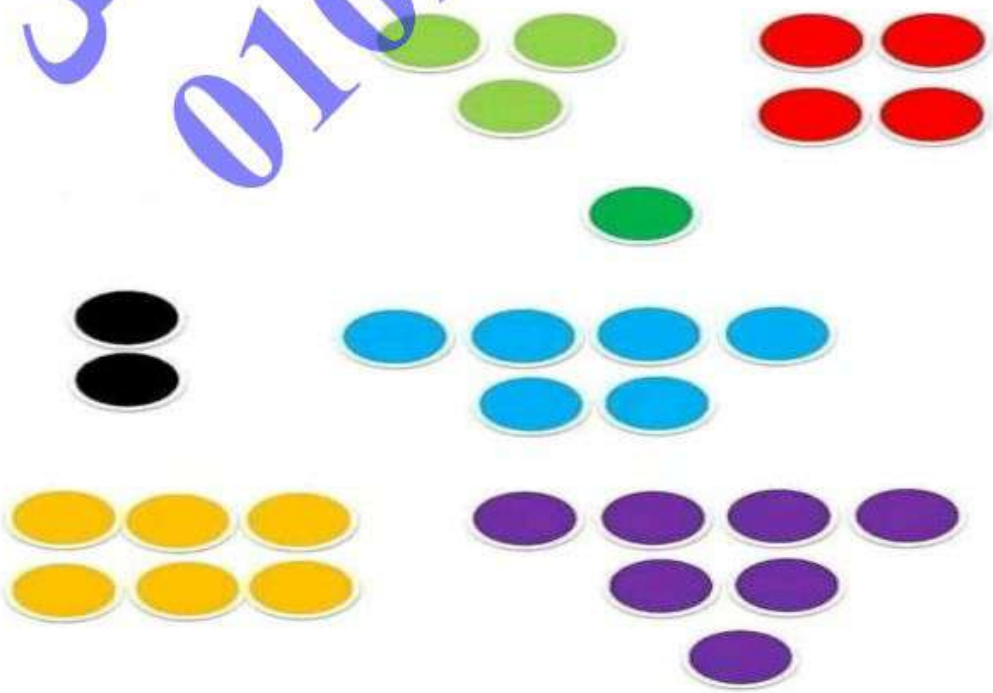

Count and circle the correct number;

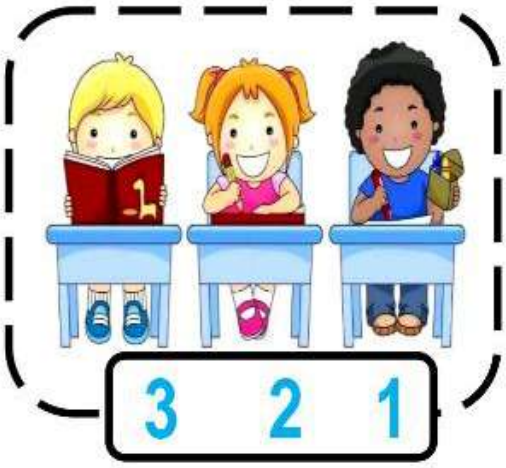

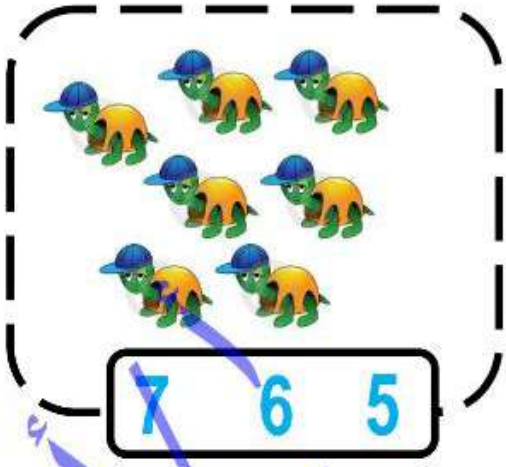

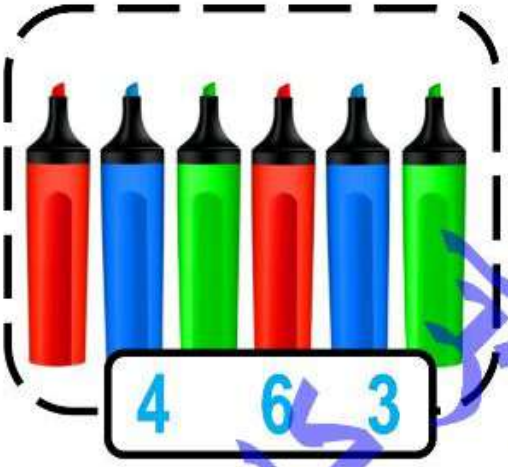

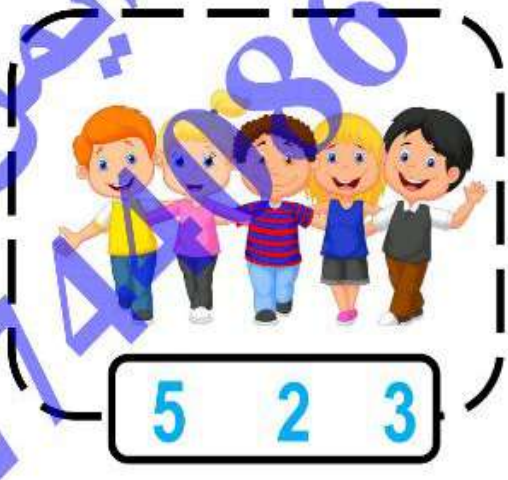

Count and write the number;

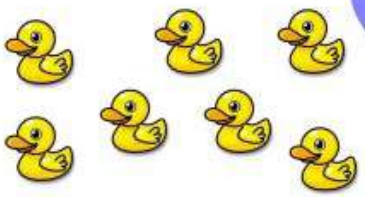

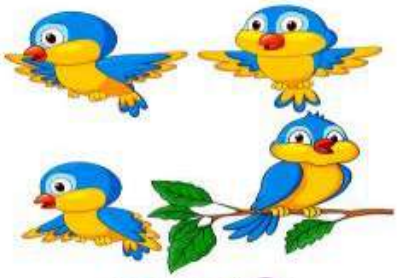

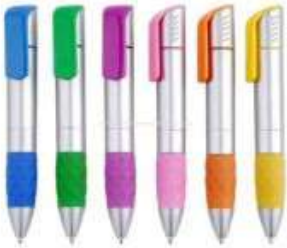

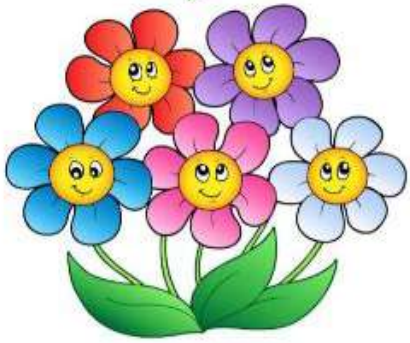

أ / أيمن جابر كامل 01022744086

Look and draw dots according to the given number:

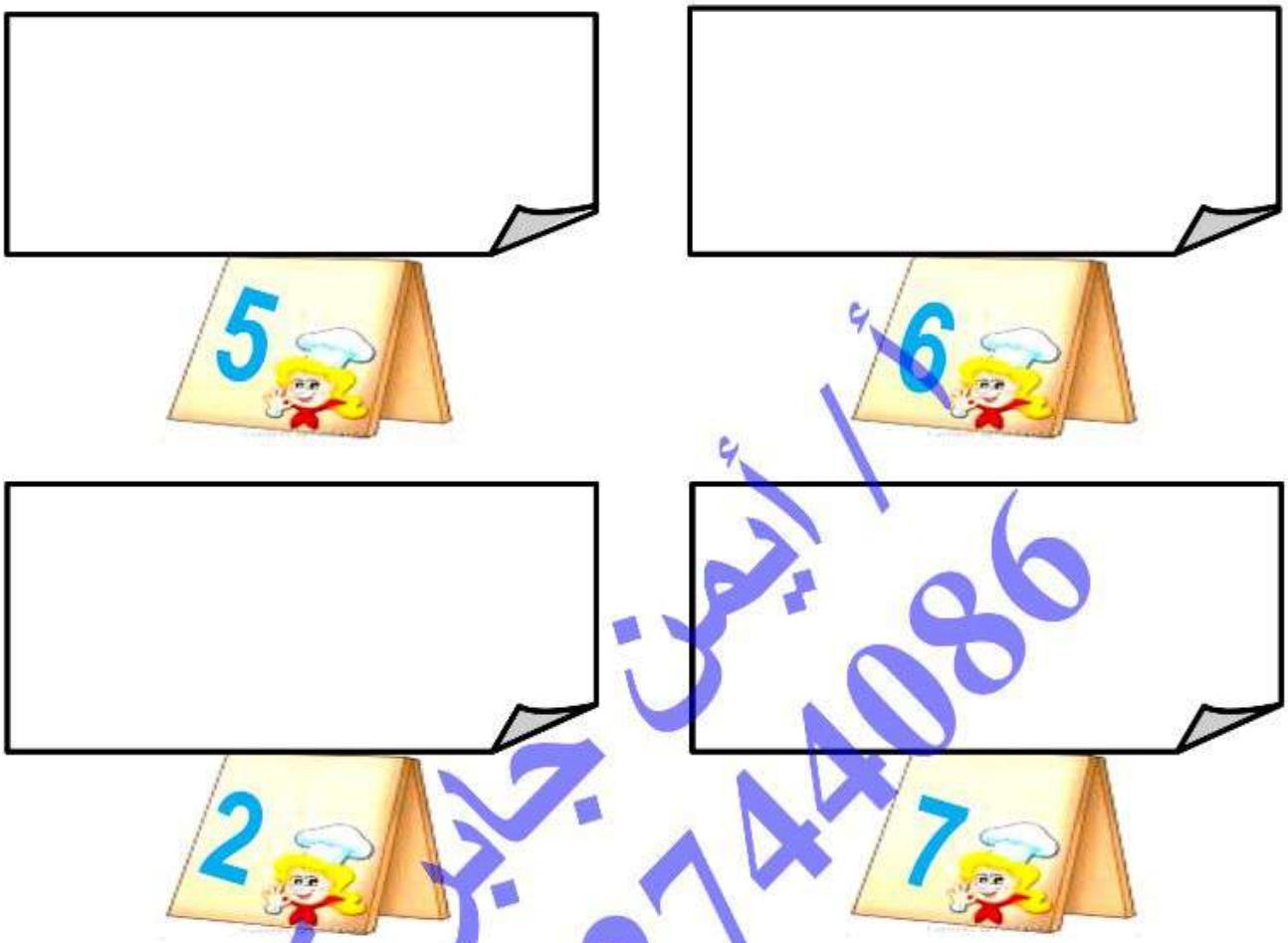

أ / أيمن جابر كامل 01022744086

Look and colour only 7 each row;

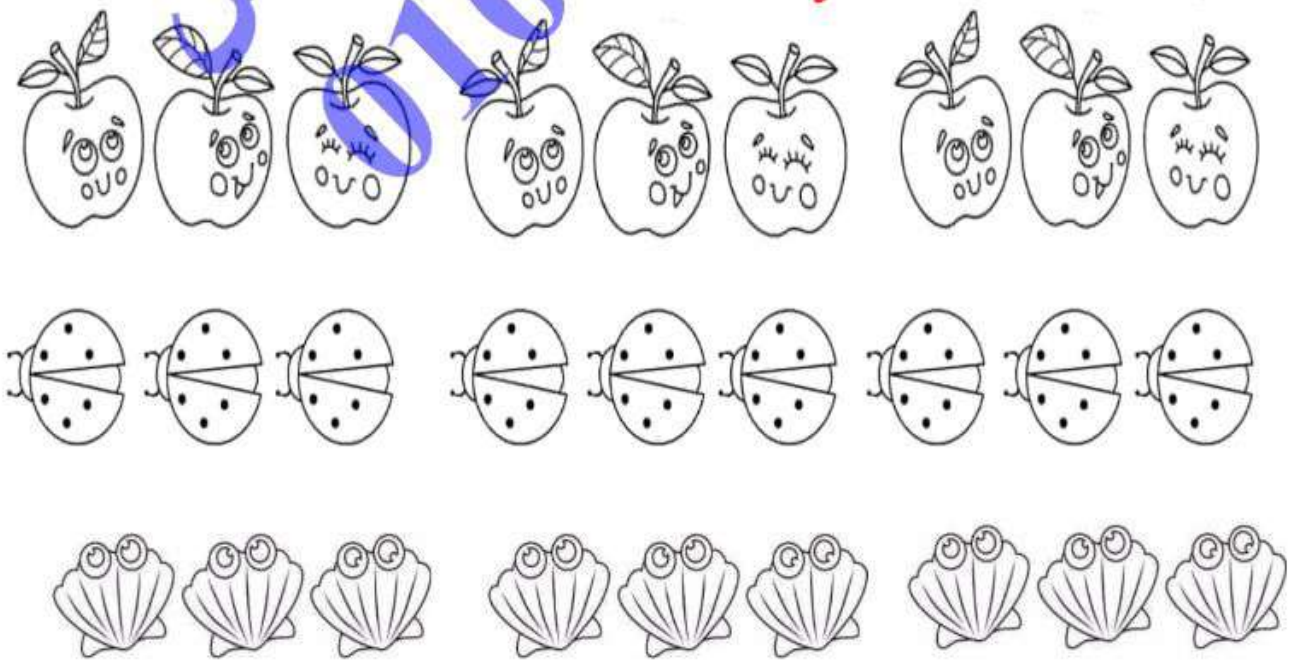

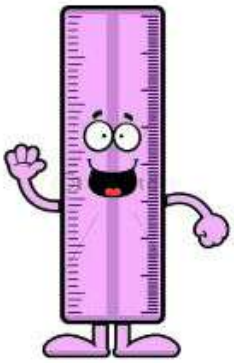

Compare the lengths

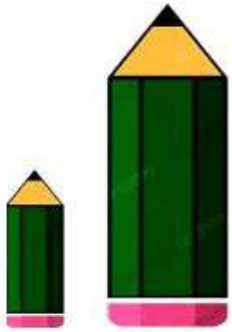

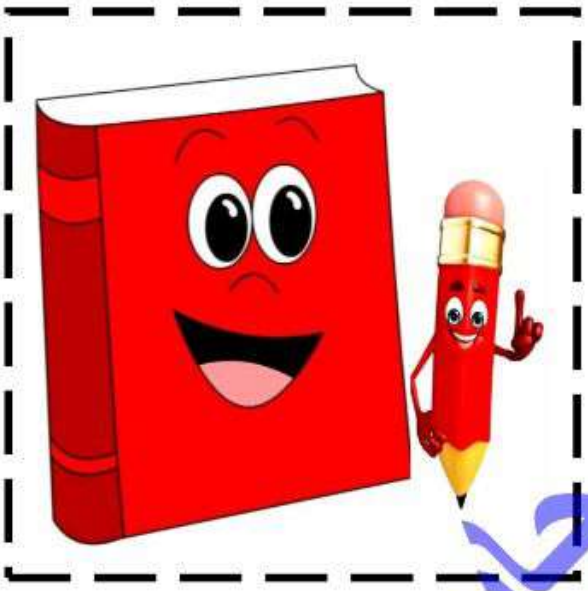

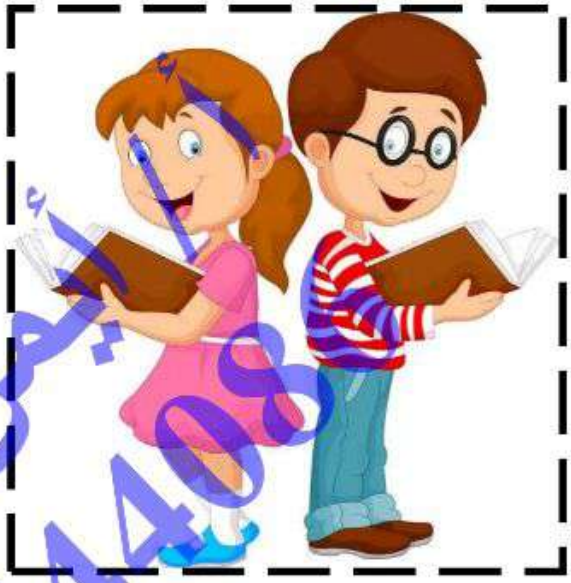

The pen is shorter than the book

The boy is taller than the girl

أ/ أيمن جابر كامل 01022744086

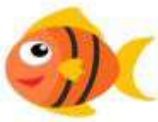

Put [✓] under the taller shape;

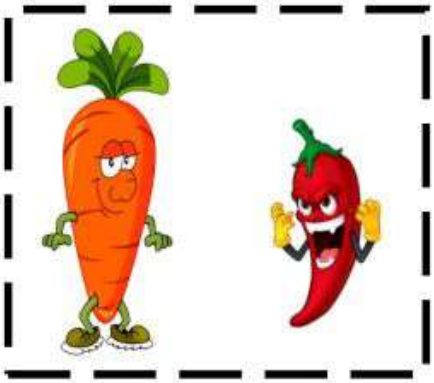

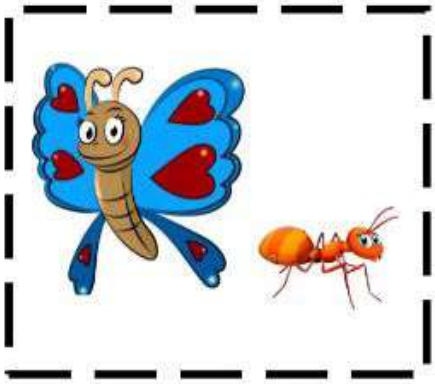

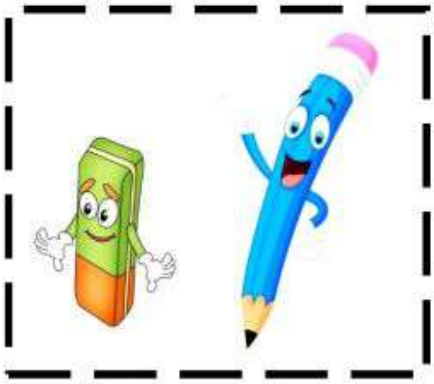

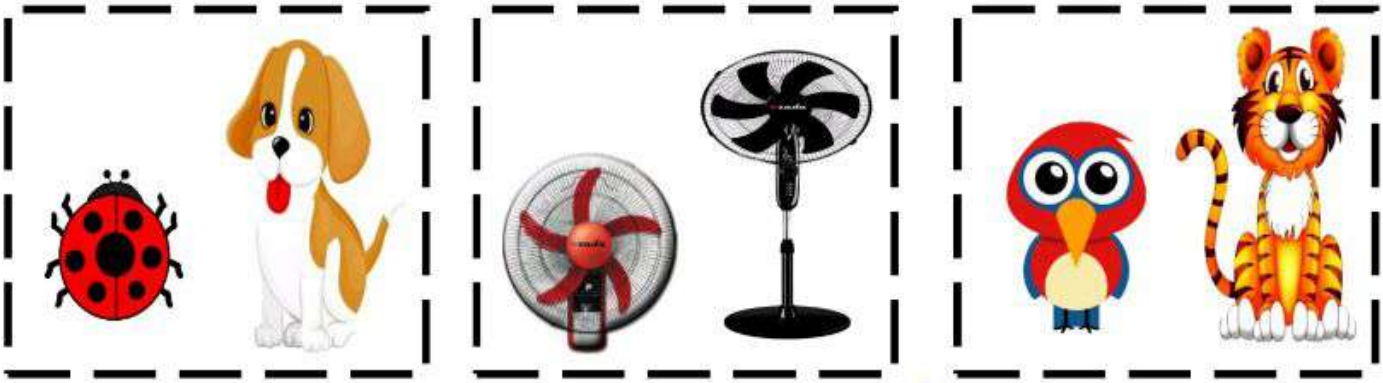

Put [✓] under the short shape;

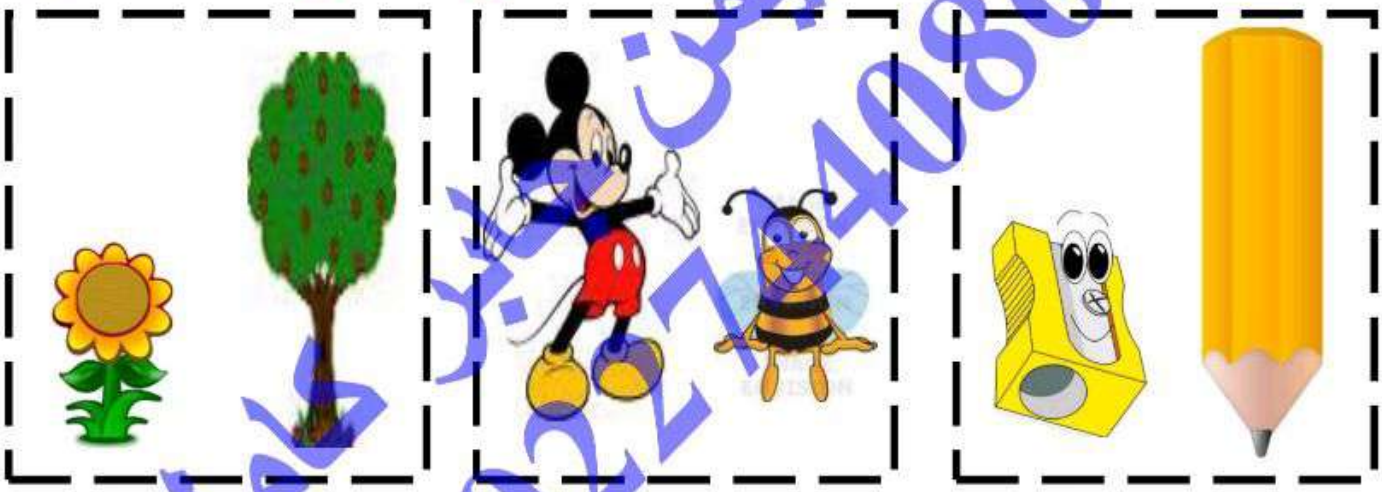

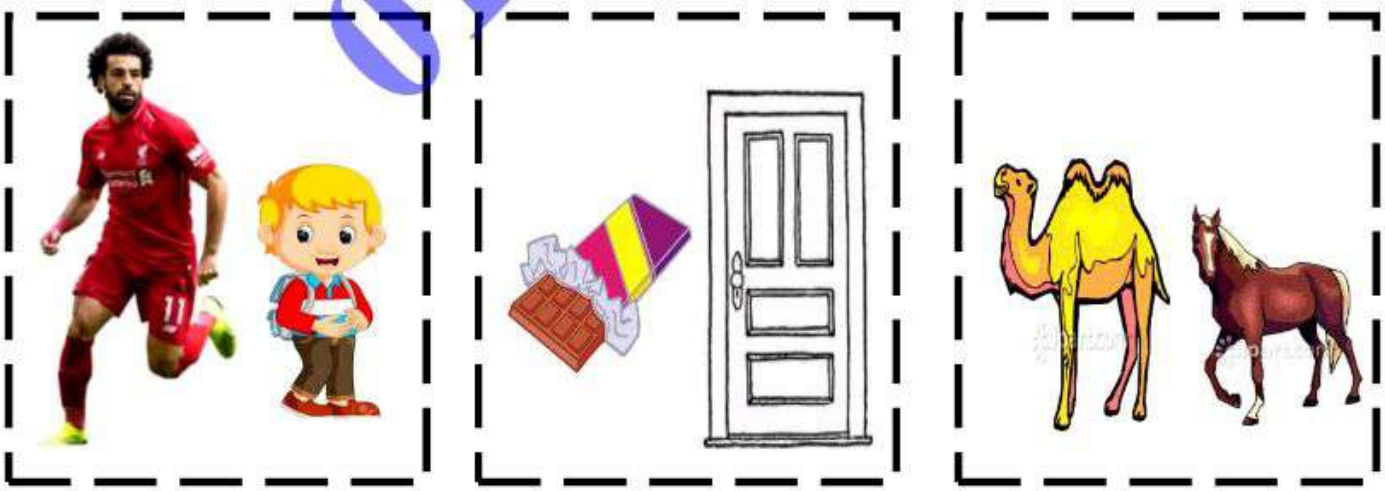

أ / أيمن جابر كامل 01022744086

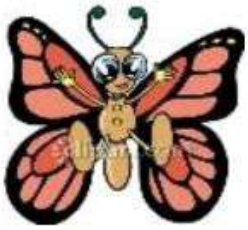

More than / less than

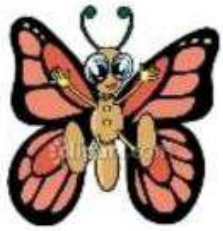

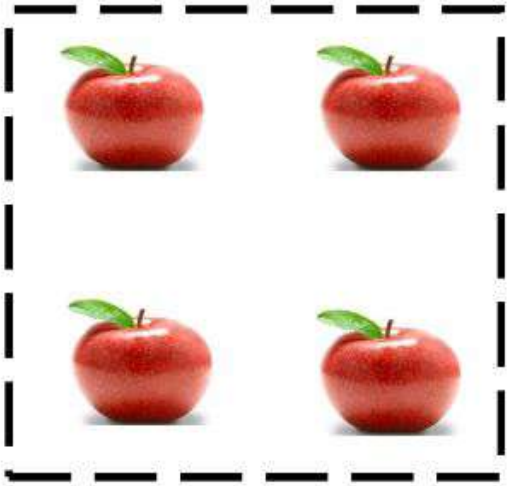

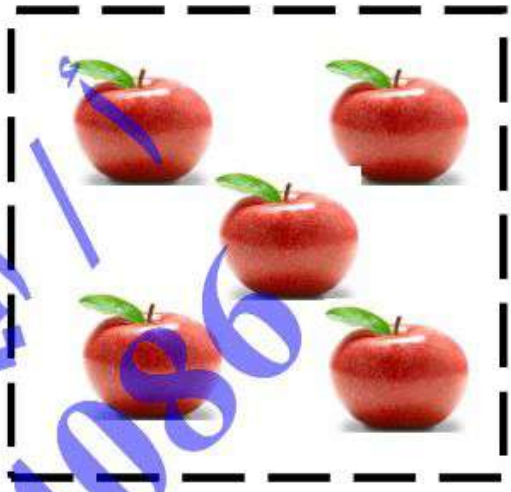

4 Apples are less than 5 apples

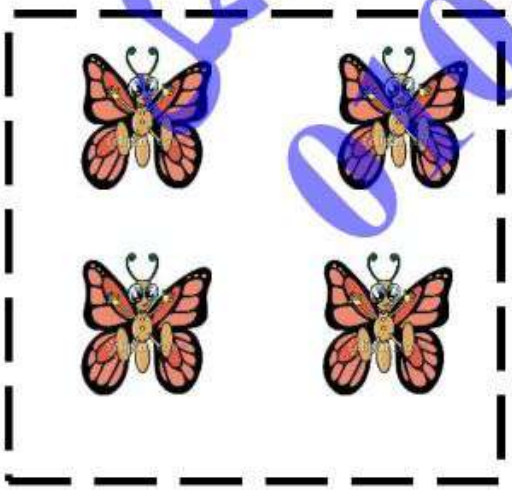

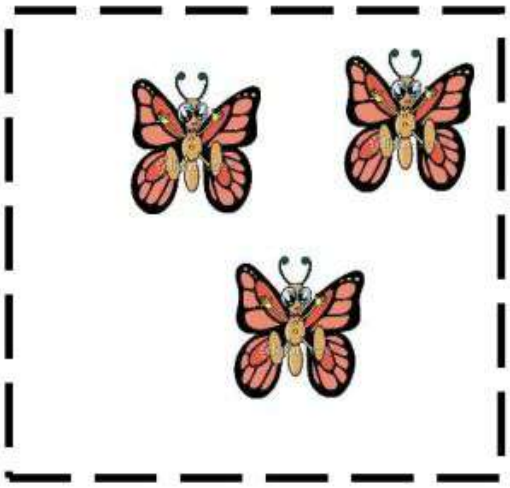

4 butterflies are more than 3 butterflies

أ / أيمن جابر كامل 01022744086

Circle the picture that has small number of elements;

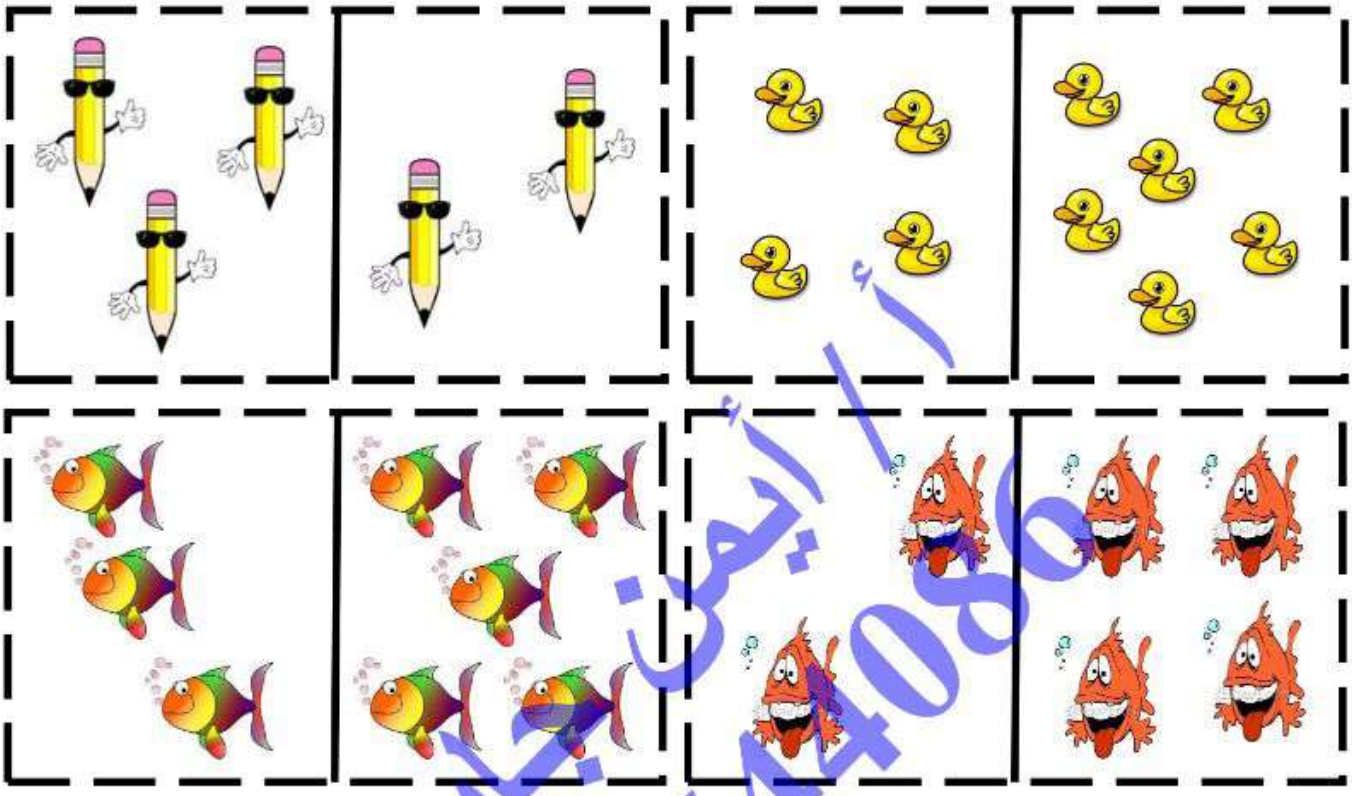

Circle the picture that has big number of elements;

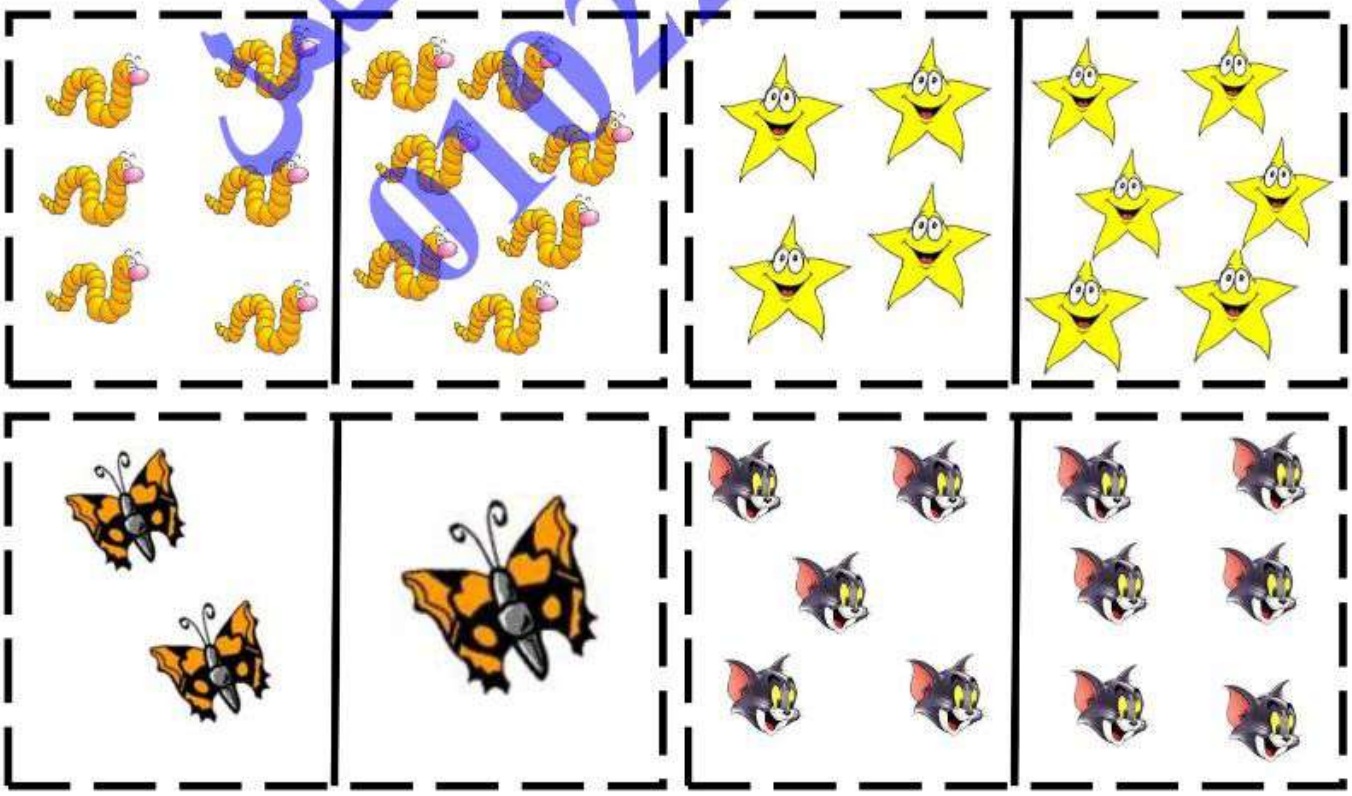

أ / أيمن جابر كامل 01022744086

Look and answer as in the example;

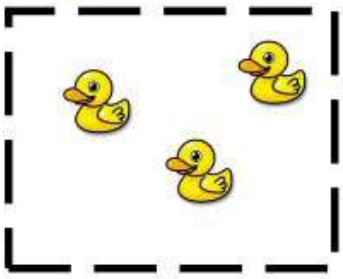

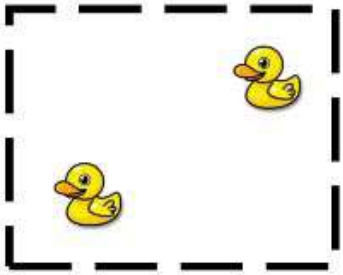

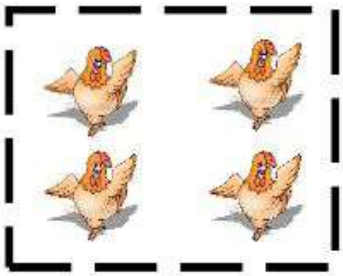

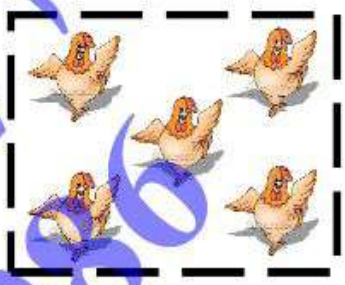

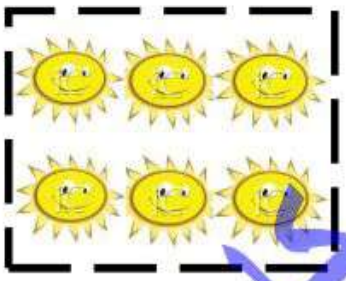

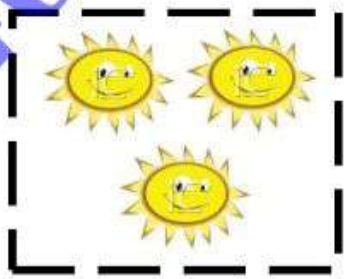

More than

Less than

More than

Less than

More than

Less than

Colour according to the given number as in the example;

4

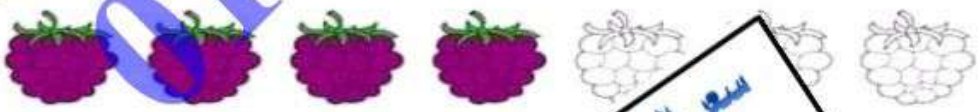

6

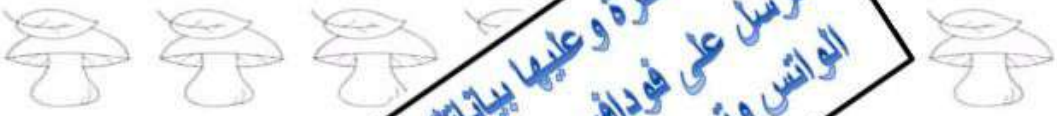

2

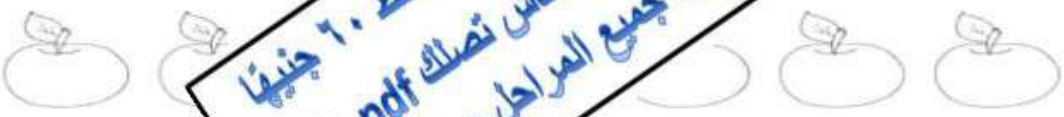

5

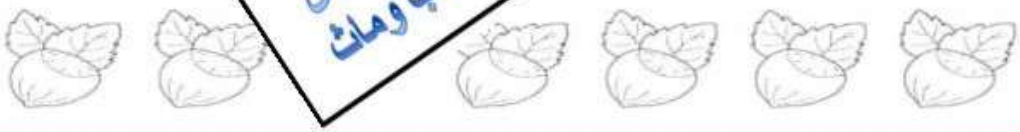

سعر المذكرة وعليها بياناتك فقط ٦٠ جنيها
ترسل على فودافون كاش تصلك pdf على
الواتس وتوجد جميع المراحل حساب وماث

أ/ أيمن جابر 01022744086

Colour each kind of fruit and write its number;

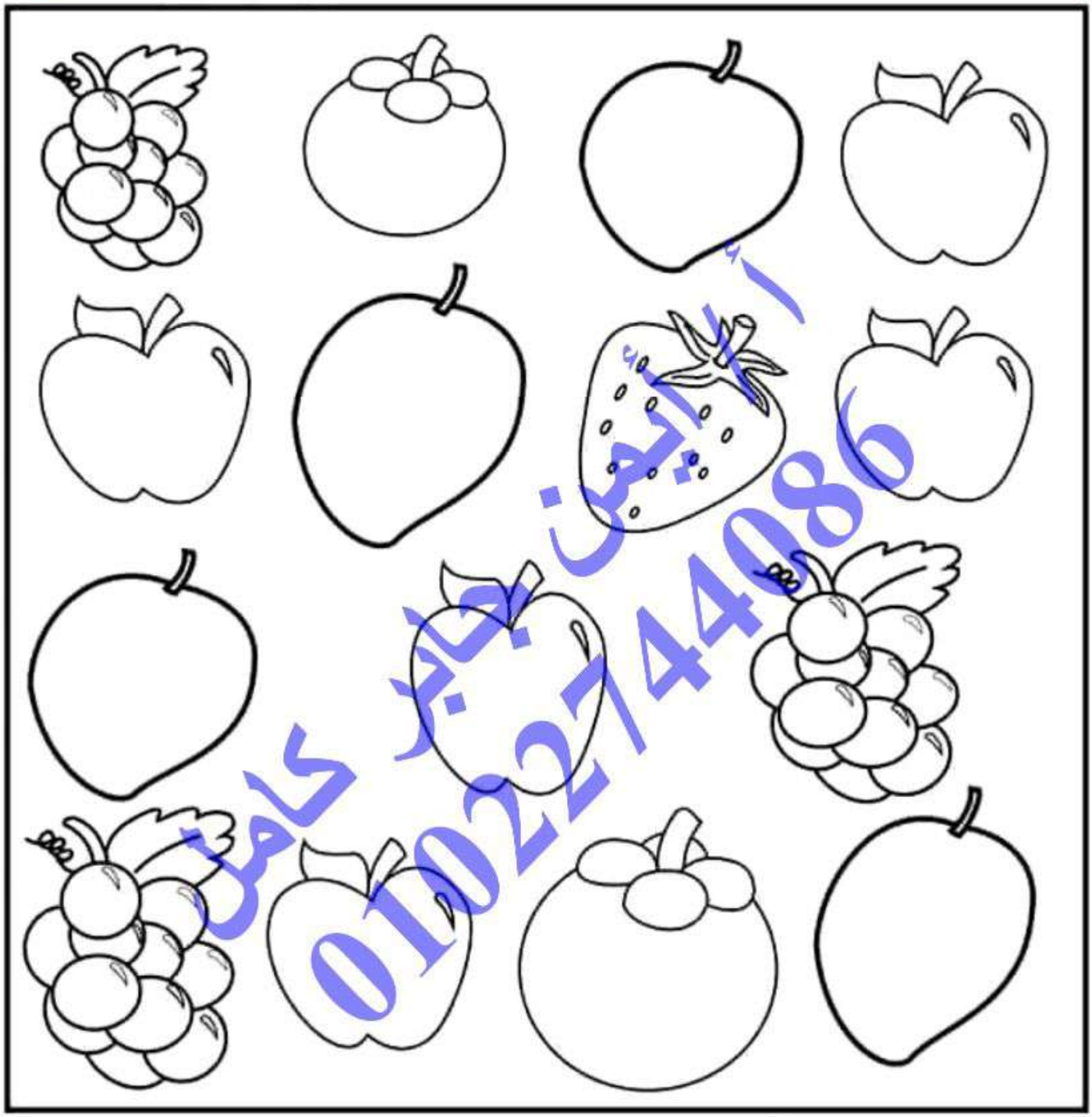

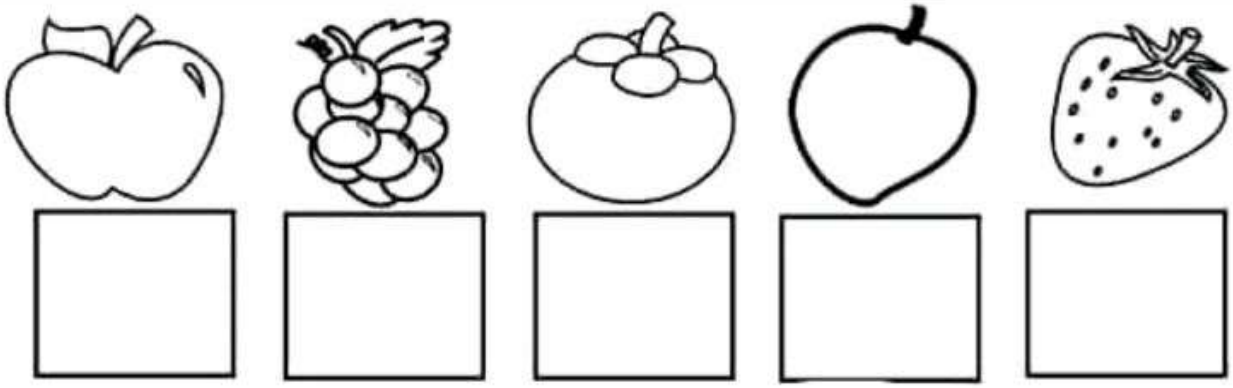

أ/ أيمن جابر كامل 01022744086

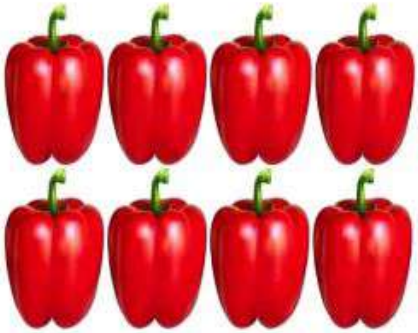

8

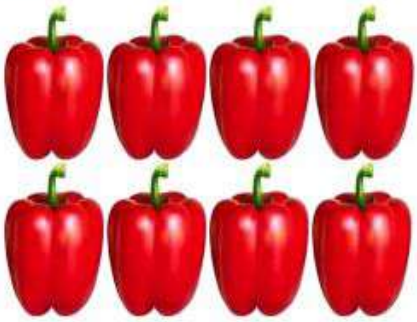

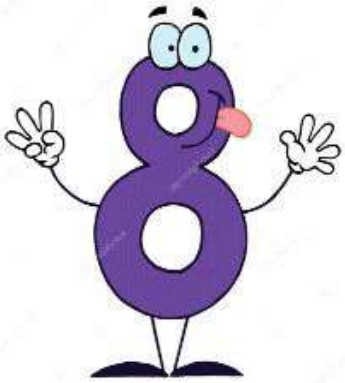

Eight	8

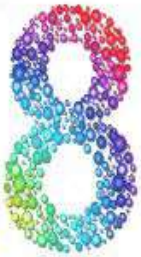

Say and trace;

8

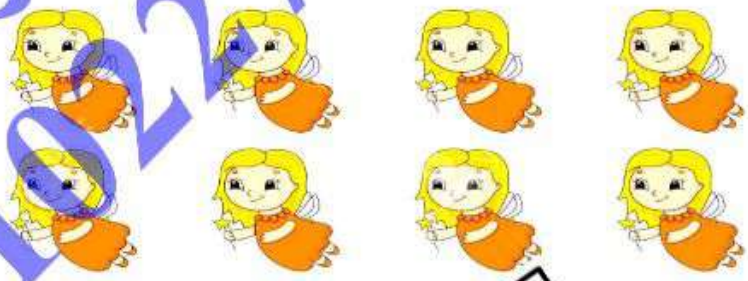

8

8

8

8

أ/ أيمن جابر كامل 01022744086

سعر المذكرة وعليها بياناتك فقط ٦٠ جنيها
ترسل على فودافون كاش تصلك pdf على
الواتس وتوجد جميع المراحل حساب وماث

Circle number 8;

8 - A - 8 - 4 - 2 - 8

0 - A - 8 - B - 8 - 3

Count and write the number;

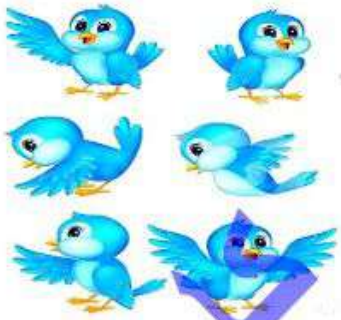	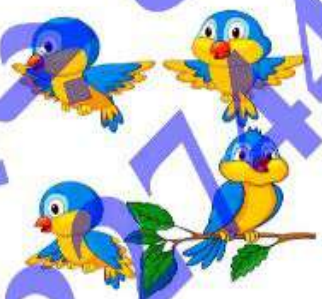	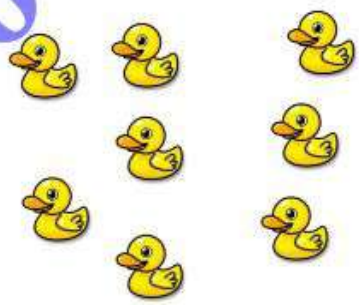
.....	.....	.....
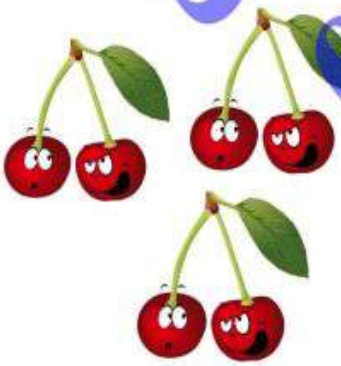	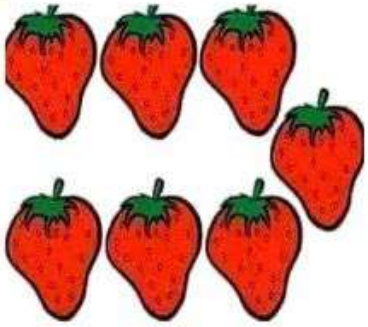	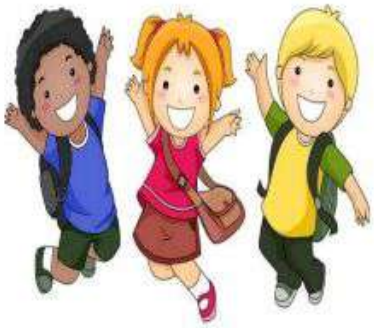
.....	.....	.....

أ / أيمن جابر كامل 01022744086

Circle the group that has 8 elements;

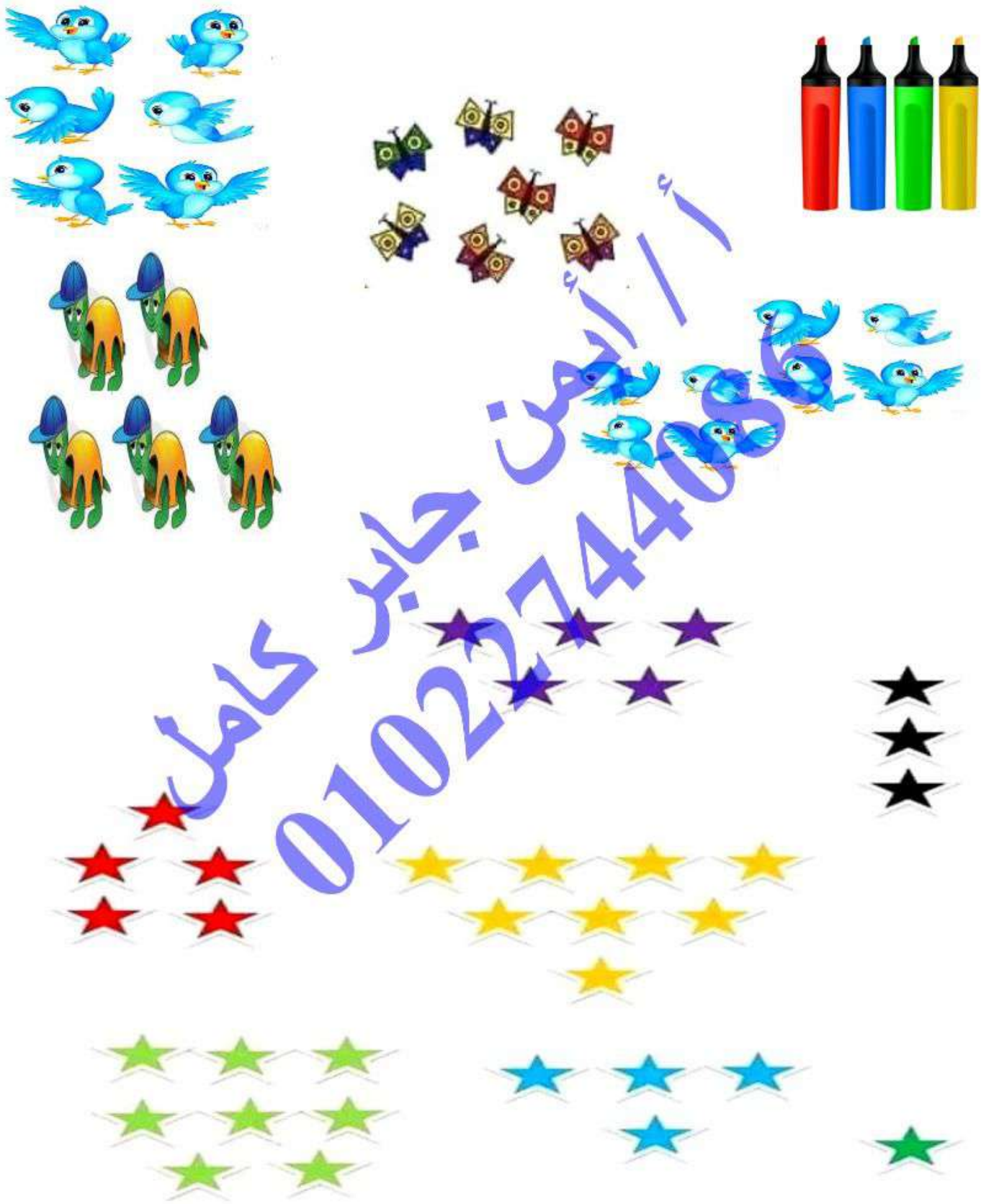

أ / أيمن جابر كامل 01022744086

Count and circle the correct number;

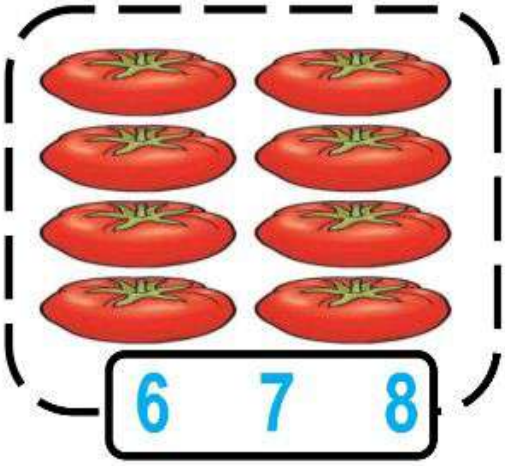

6 7 8

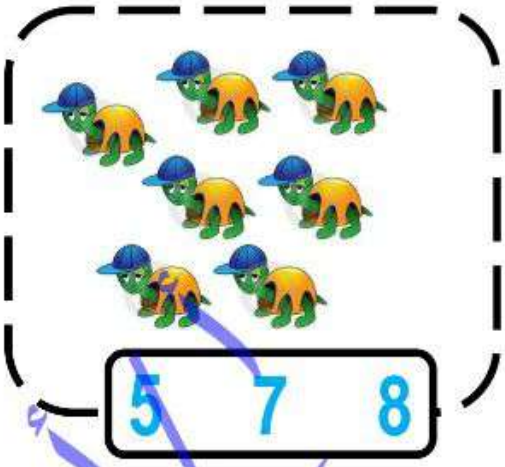

5 7 8

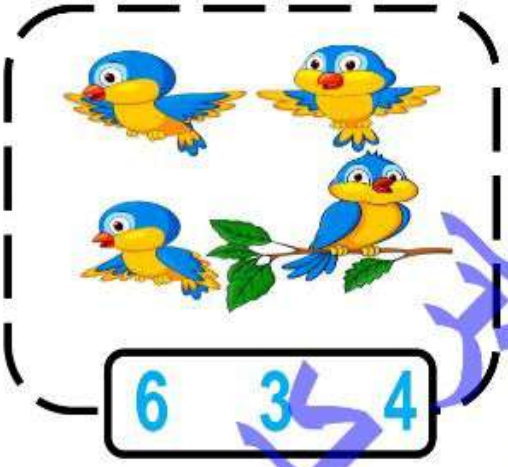

6 3 4

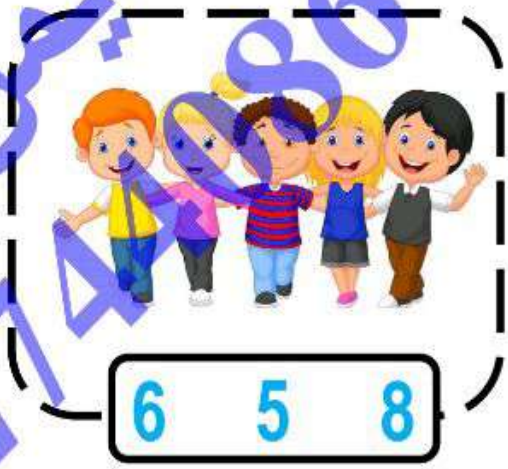

6 5 8

أ / أيمن جابر كامل 01022744086

Count and write the number;

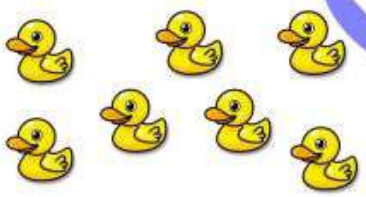

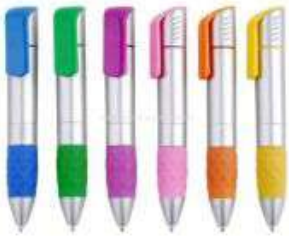

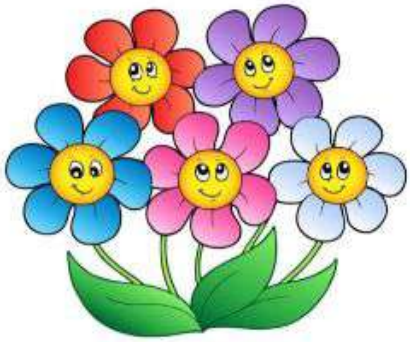

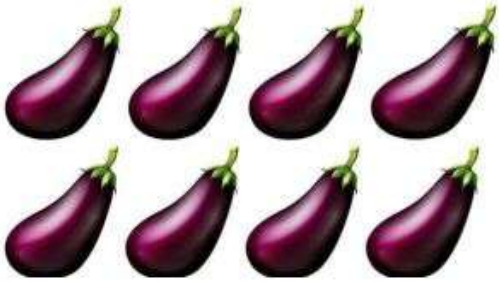

Look and draw dots according to the given number:

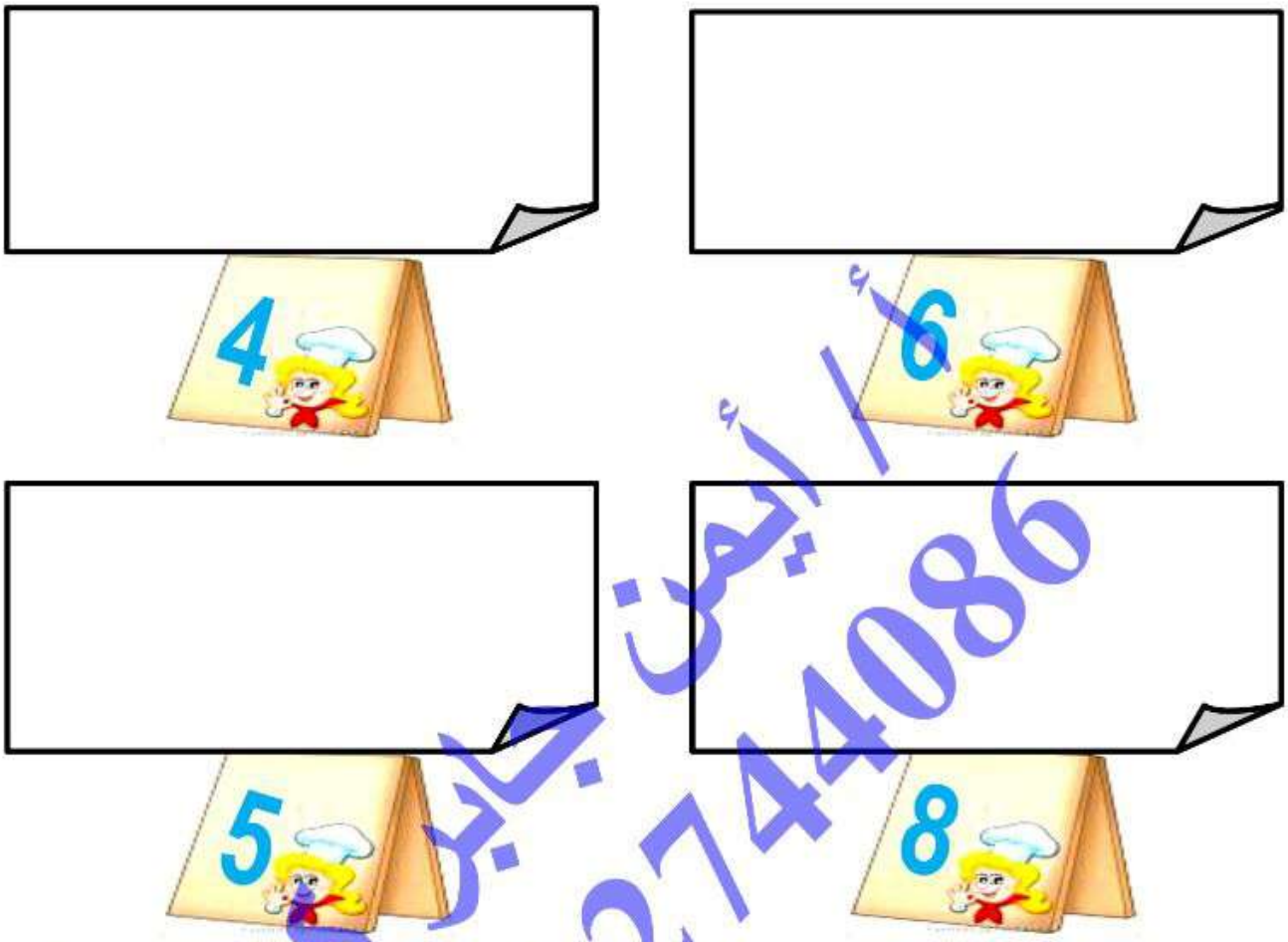

أ / أيمن جابر كامل 01022744086

Look and colour only 8 each row;

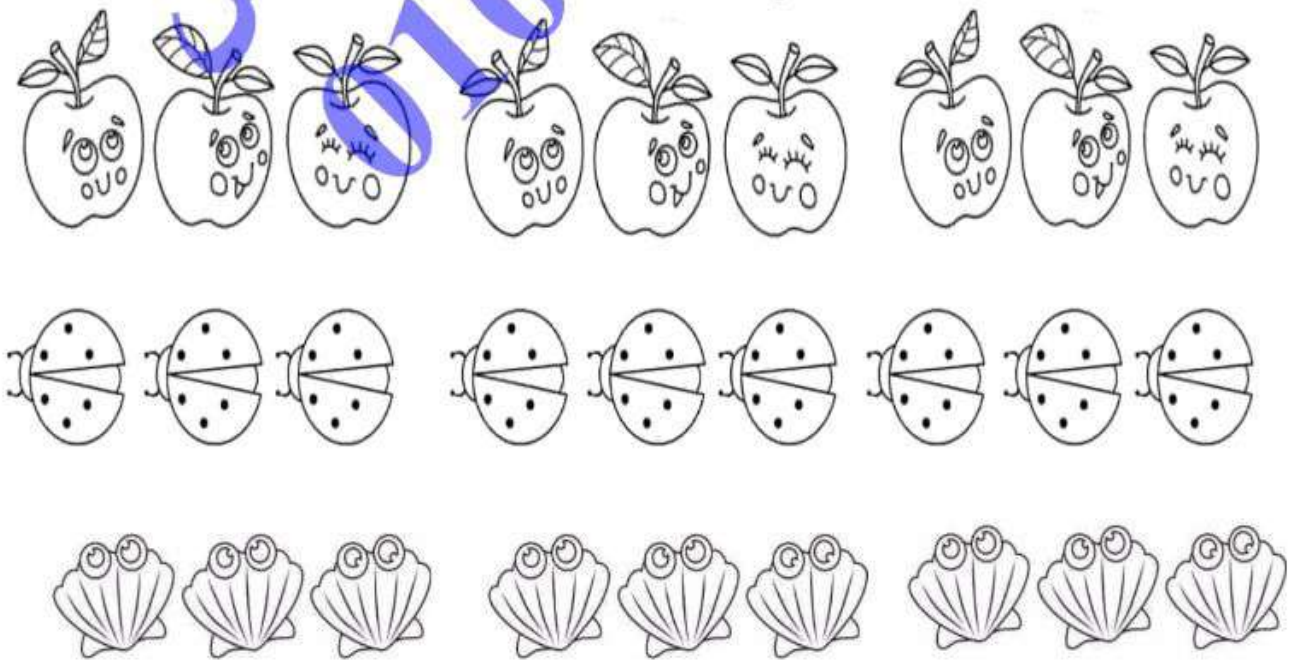

Colour and write the number;

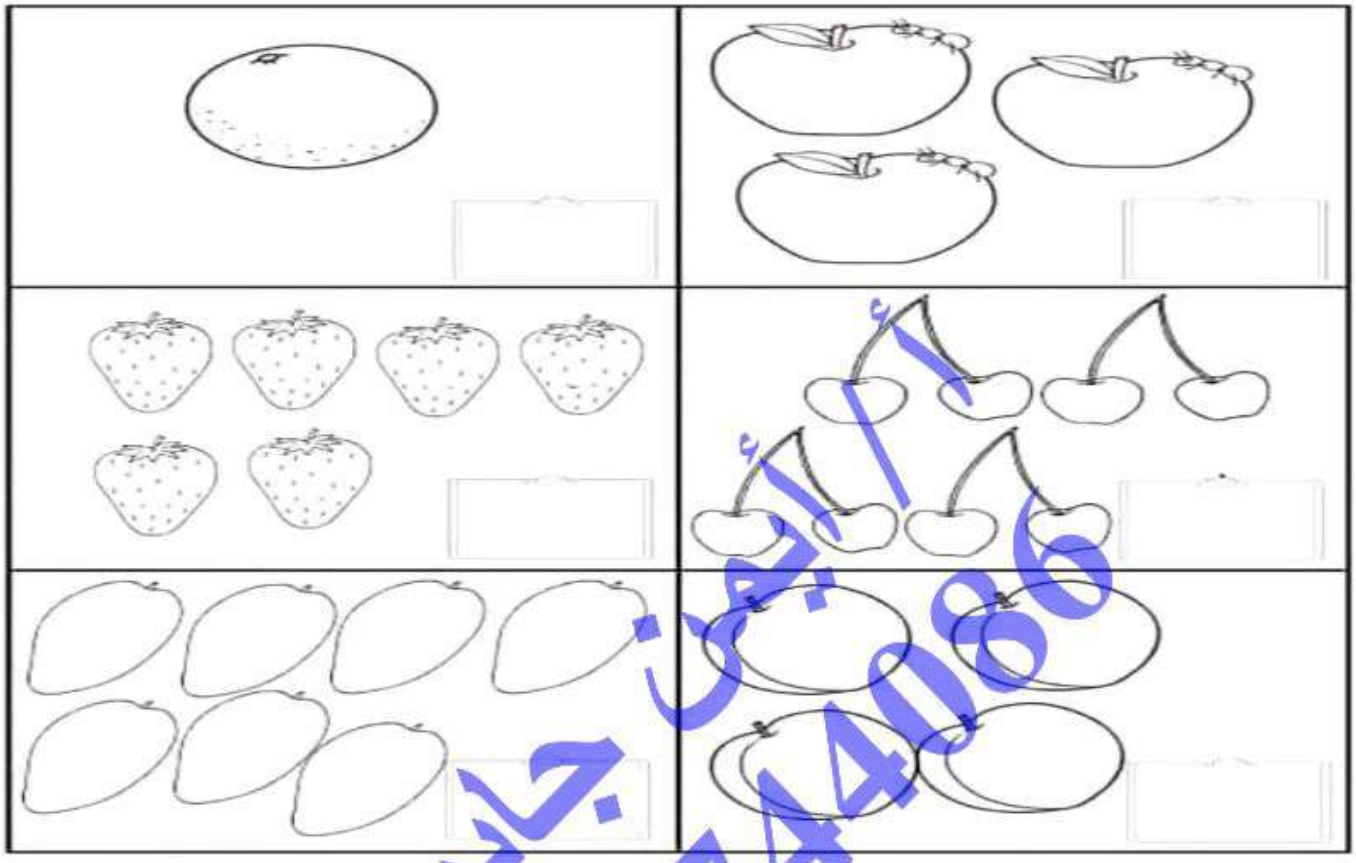

Colour according to the given number as in the example;

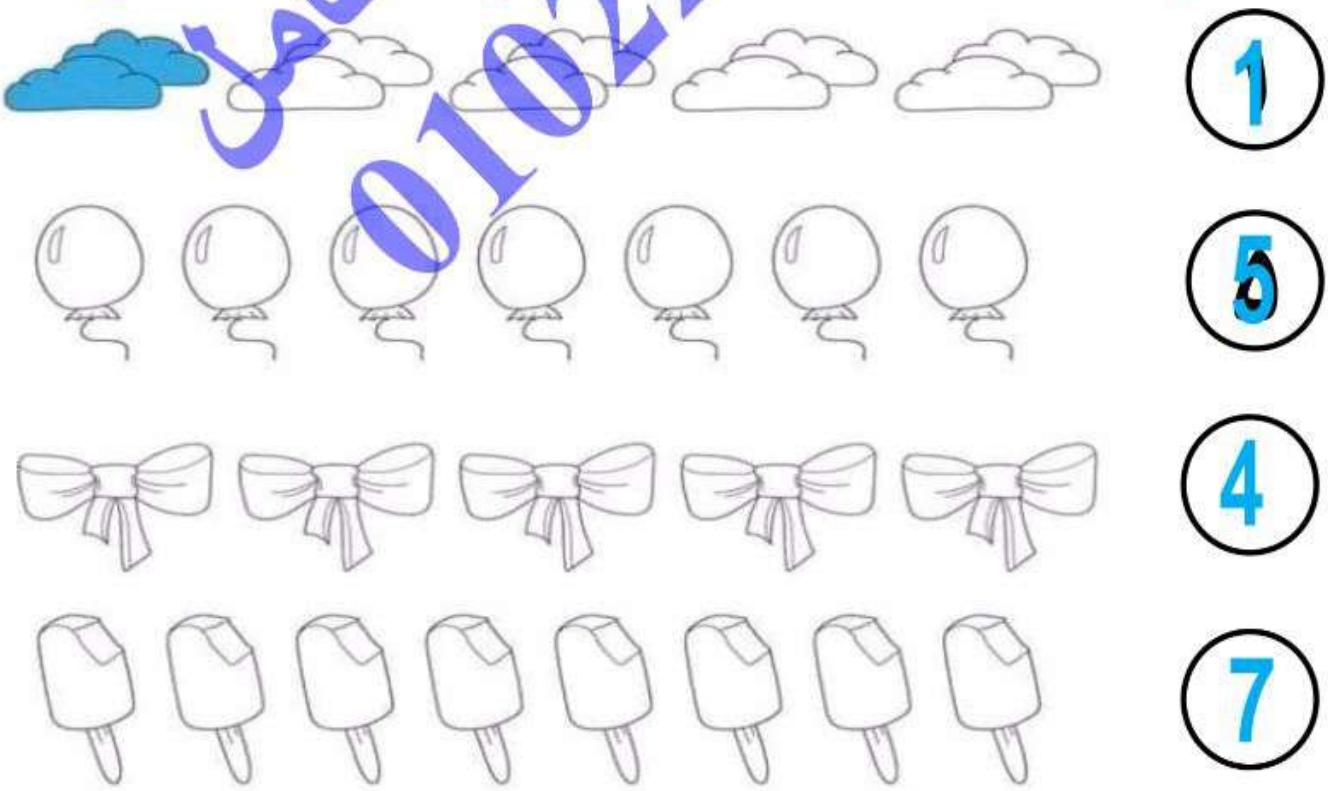

أ/ أيمن جابر كامل 01022744086

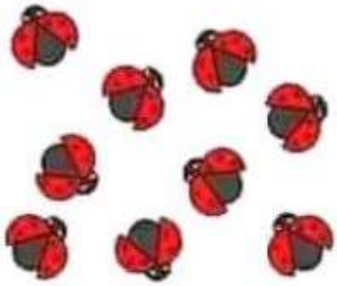

9

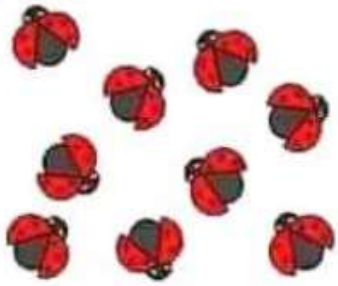

Nine	9

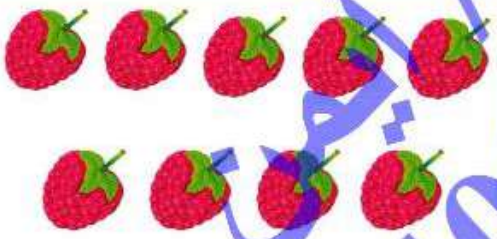

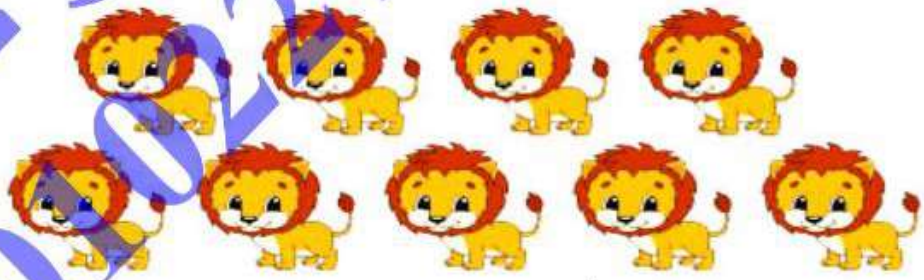

Say and trace;

9

9

9

9

9

سعر المذكرة وعليها بياناتك فقط ٦٠ جنيهًا
ترسل على فودافون كاش تصلك pdf على
الواتس وتوجد جميع المراحل حساب وماث

أ/ أيمن جابر كامل 01022744086

Circle number 9;

9 - A - 9 - 4 - 2 - 9

0 - A - 9 - B - 9 - 3

Count and write the number;

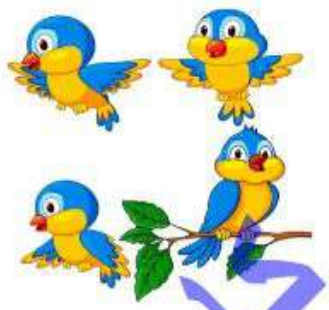	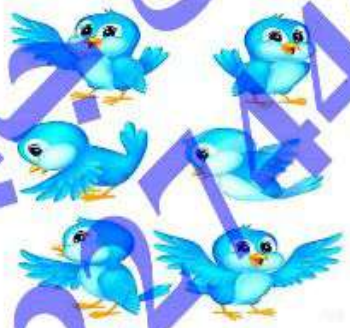	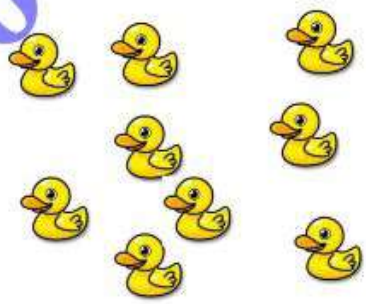
.....	.....	.....
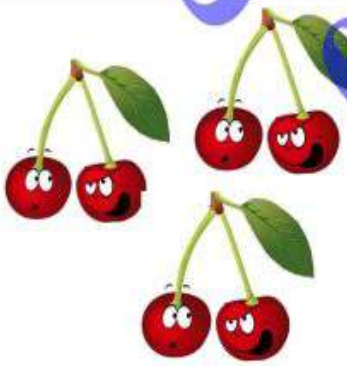	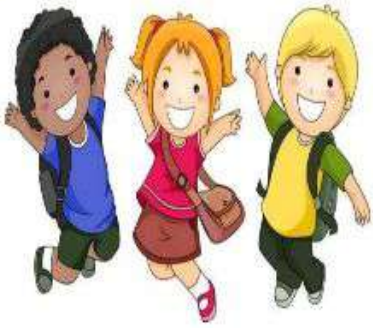	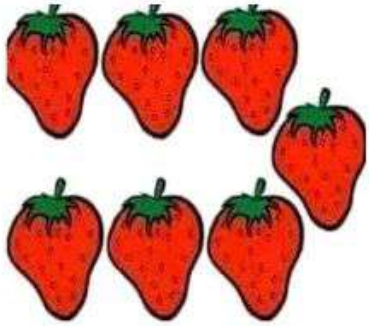
.....	.....	.....

أ / أيمن جابر كامل 01022744086

Circle the group that has 9 elements;

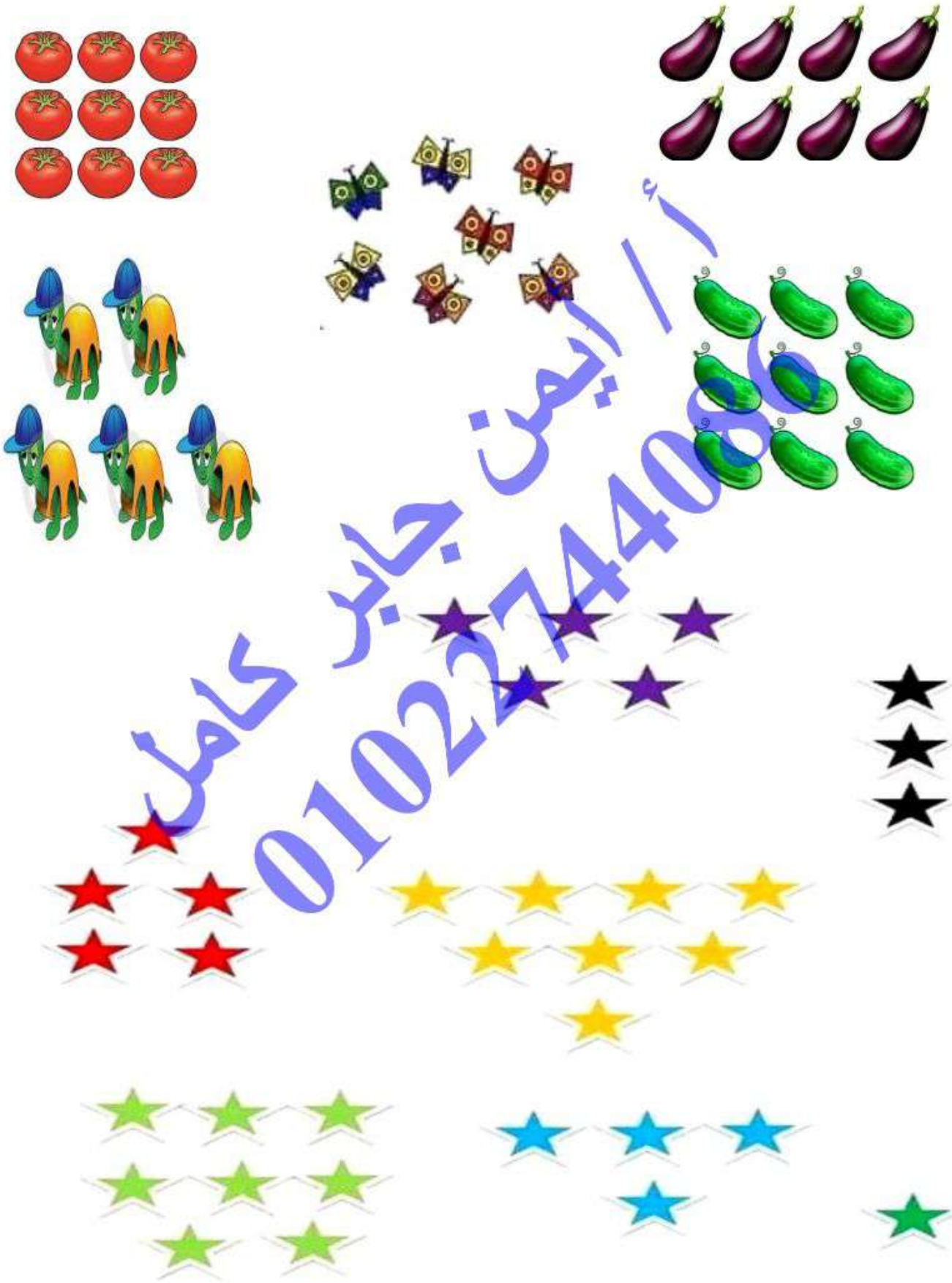

أ / أيمن جابر كامل 01022744086

Count and circle the correct number;

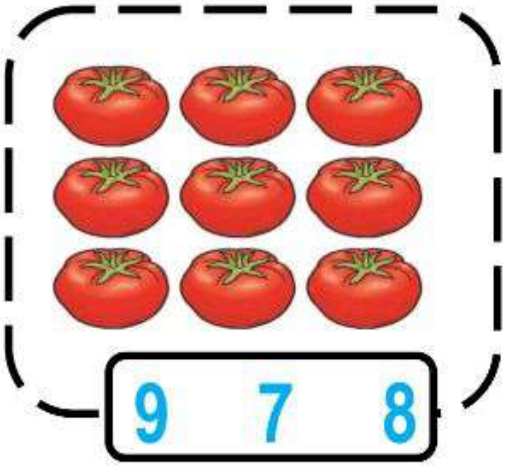

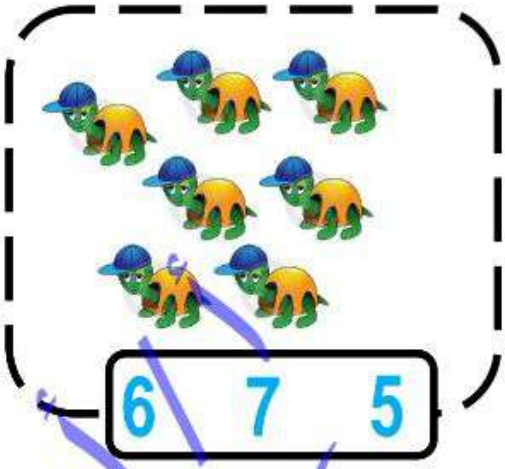

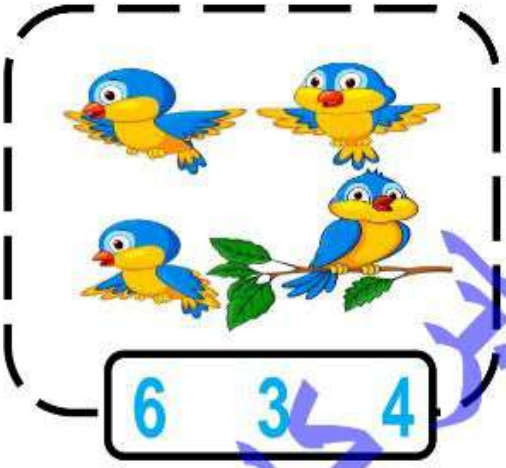

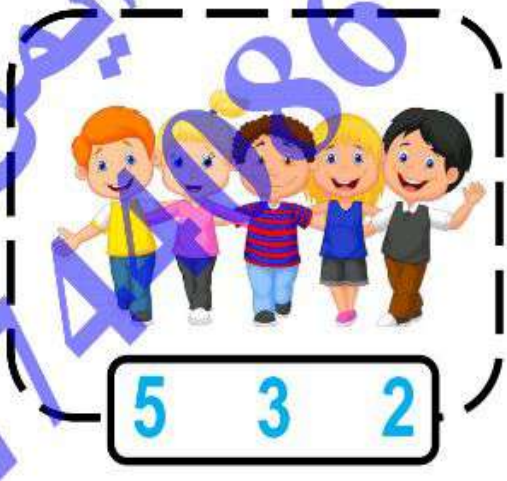

Count and write the number;

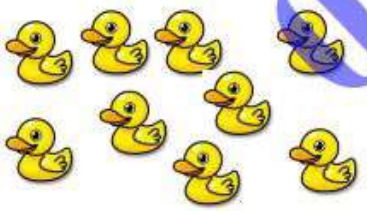

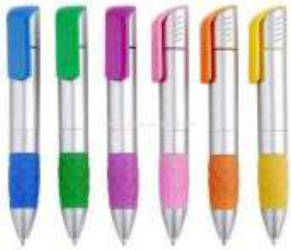

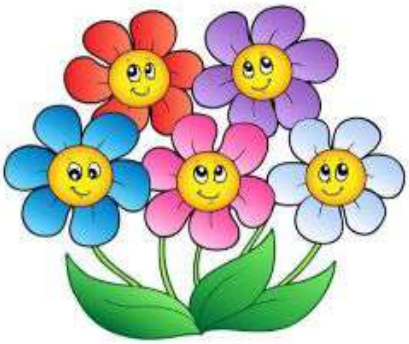

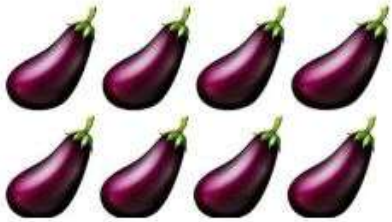

أ / أيمن جابر كامل 01022744086

Look and draw dots according to the given number:

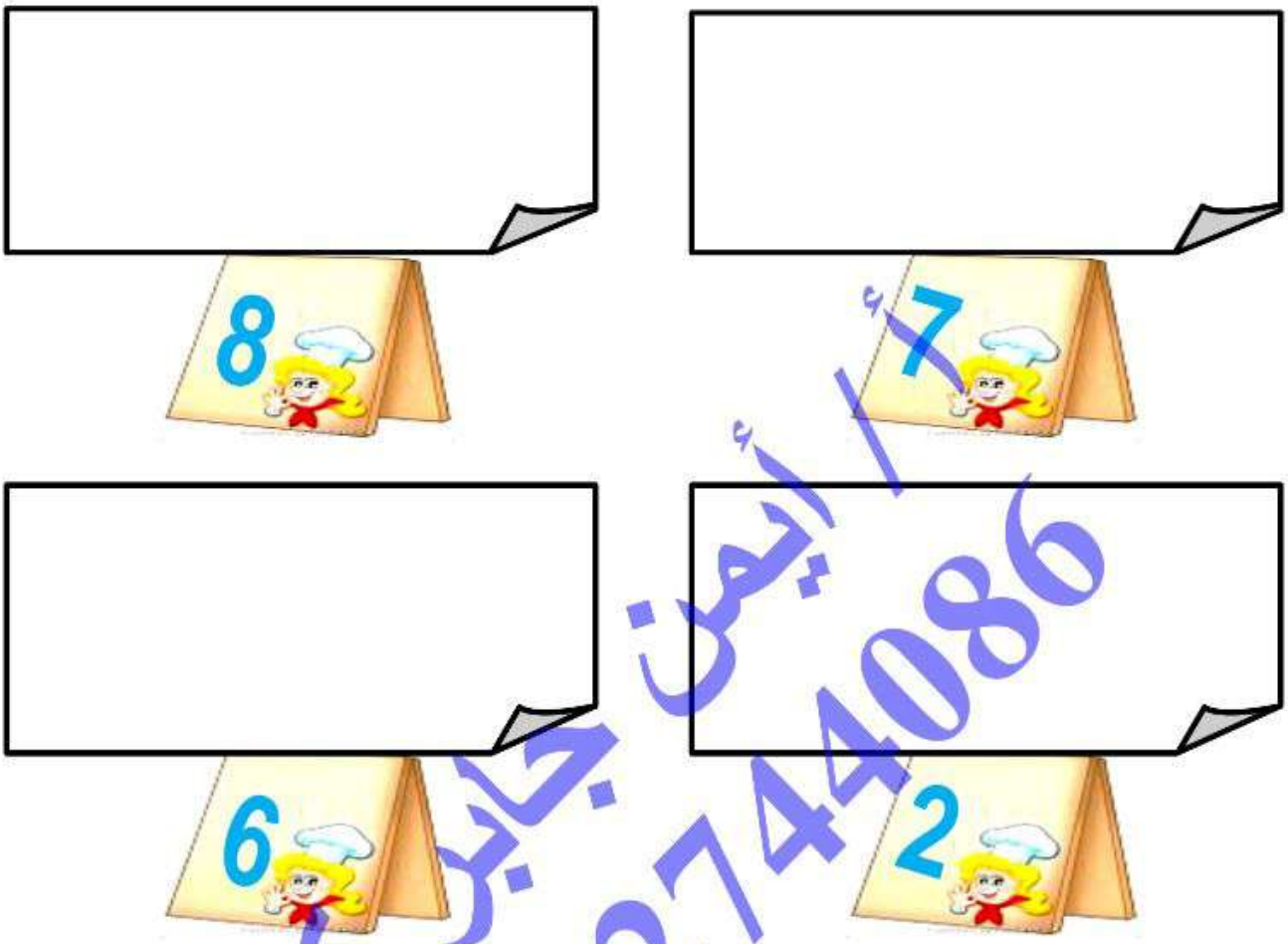

أ / أيمن جابر كامل 01022744086

Look and colour only 9 each row;

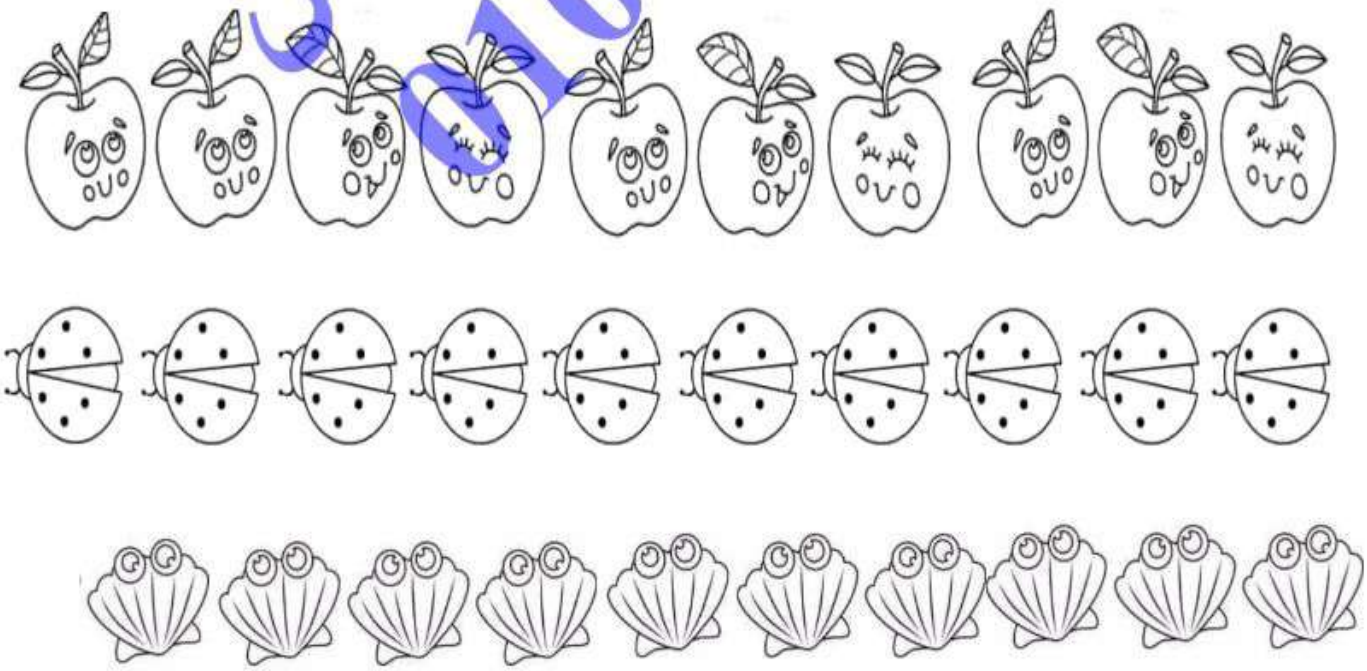

Colour and write the number;

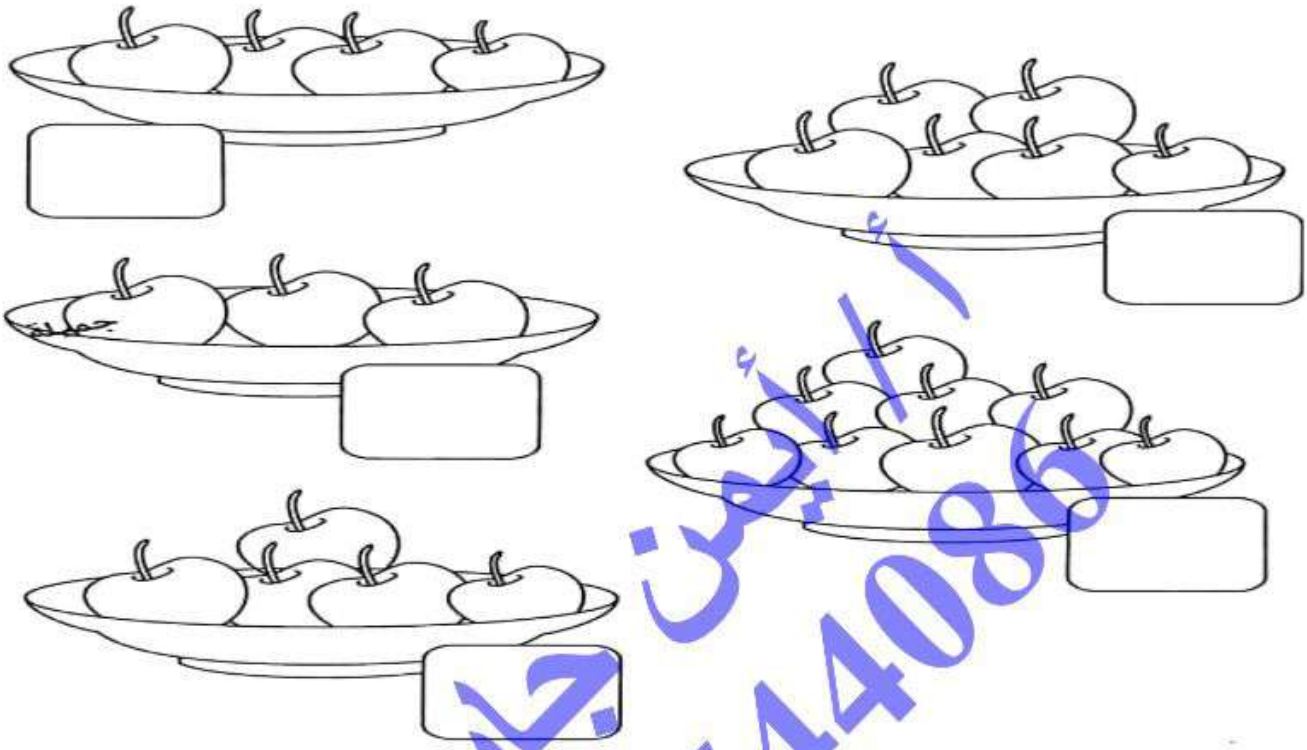

Count and match ;

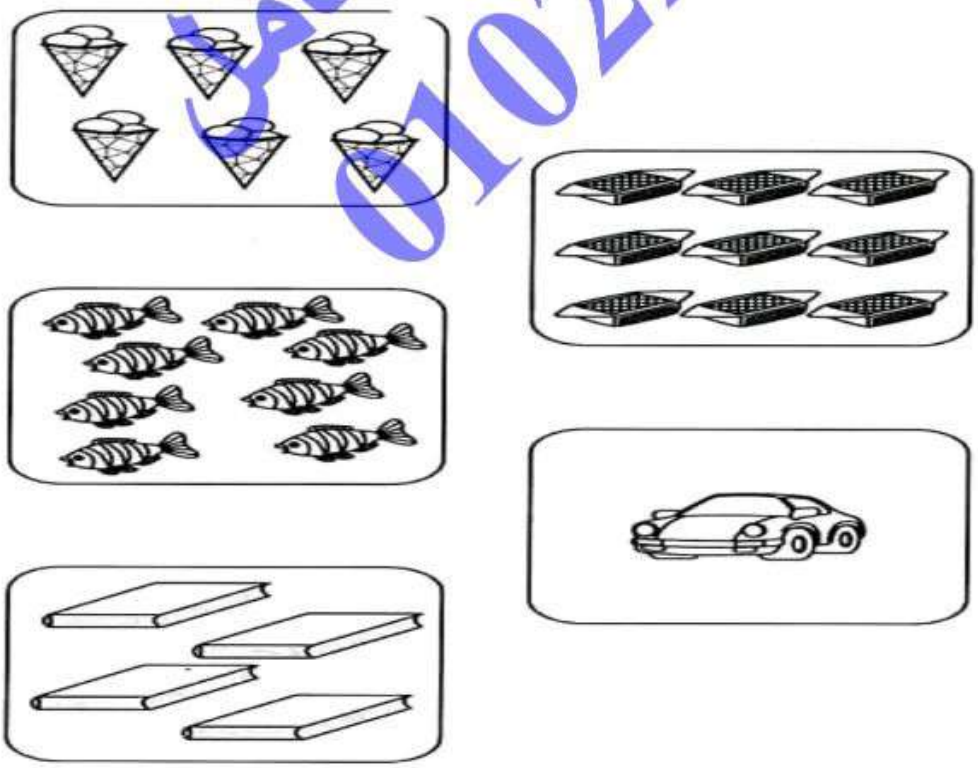

1

9

6

1

8

أ / أيمن جابر كامل 01022744086

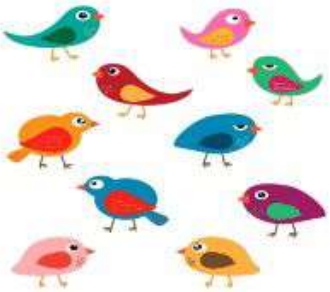

10

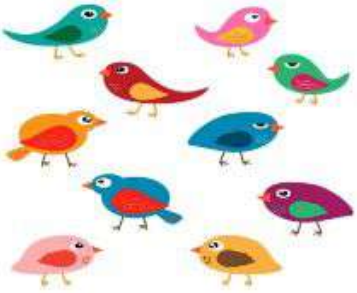

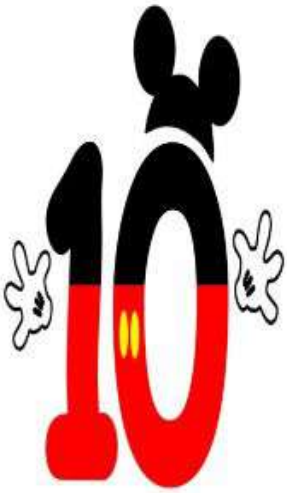

Ten	10

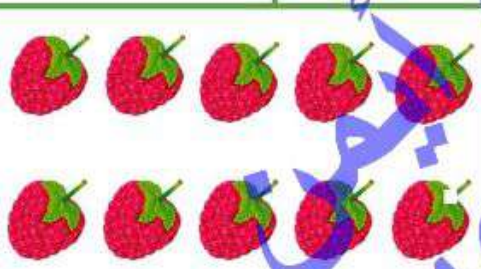

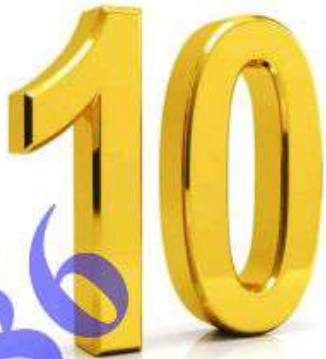

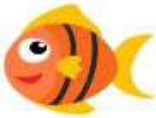

Say and trace;

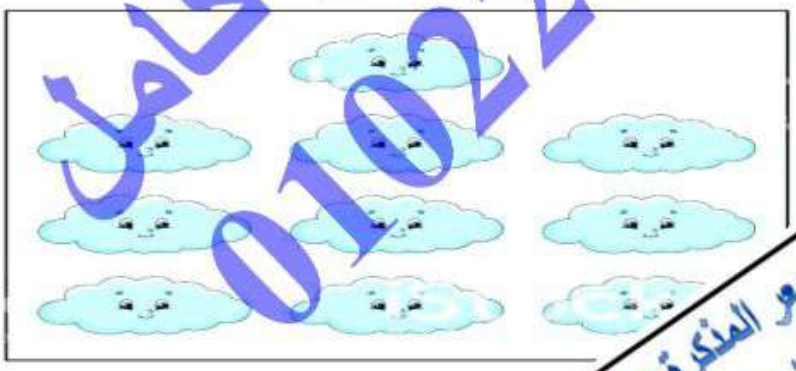

10

10
10
10
10
10

أ/ أيمن جابر كامل 01022744086

سعر المذكرة وعليها بياناتك فقط ٦٠ جنيها
ترسل على فودافون كاش تصلك pdf على
الواتس وتوجد جميع المراحل حساب وماث

Circle number 10;

10 - A - 10 - 4 - 2 - 10

0 - A - 10 - B - 10 - 3

Count and write the number;

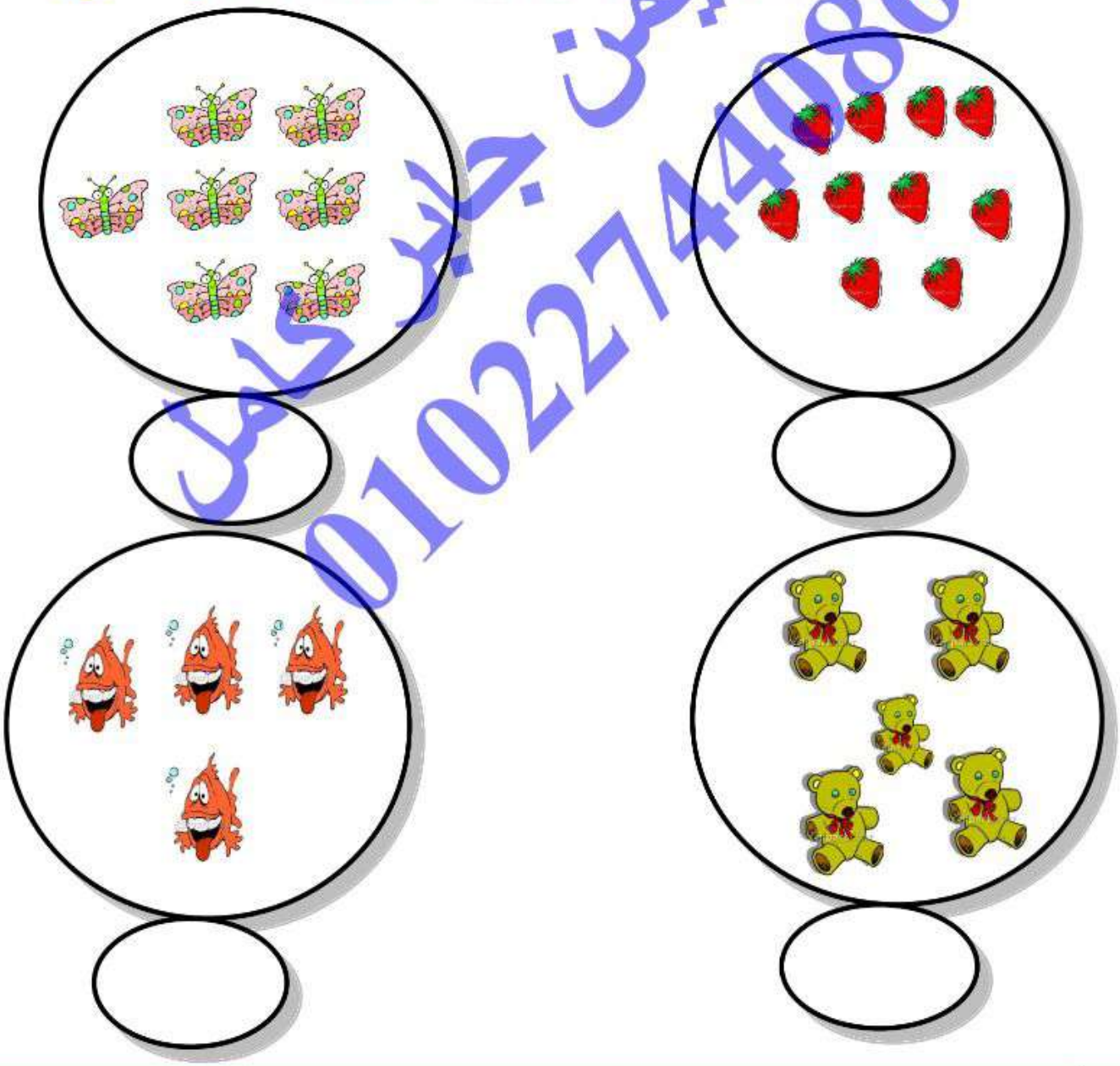

أ / أيمن جابر كامل 01022744086

Circle the group that has 10 elements;

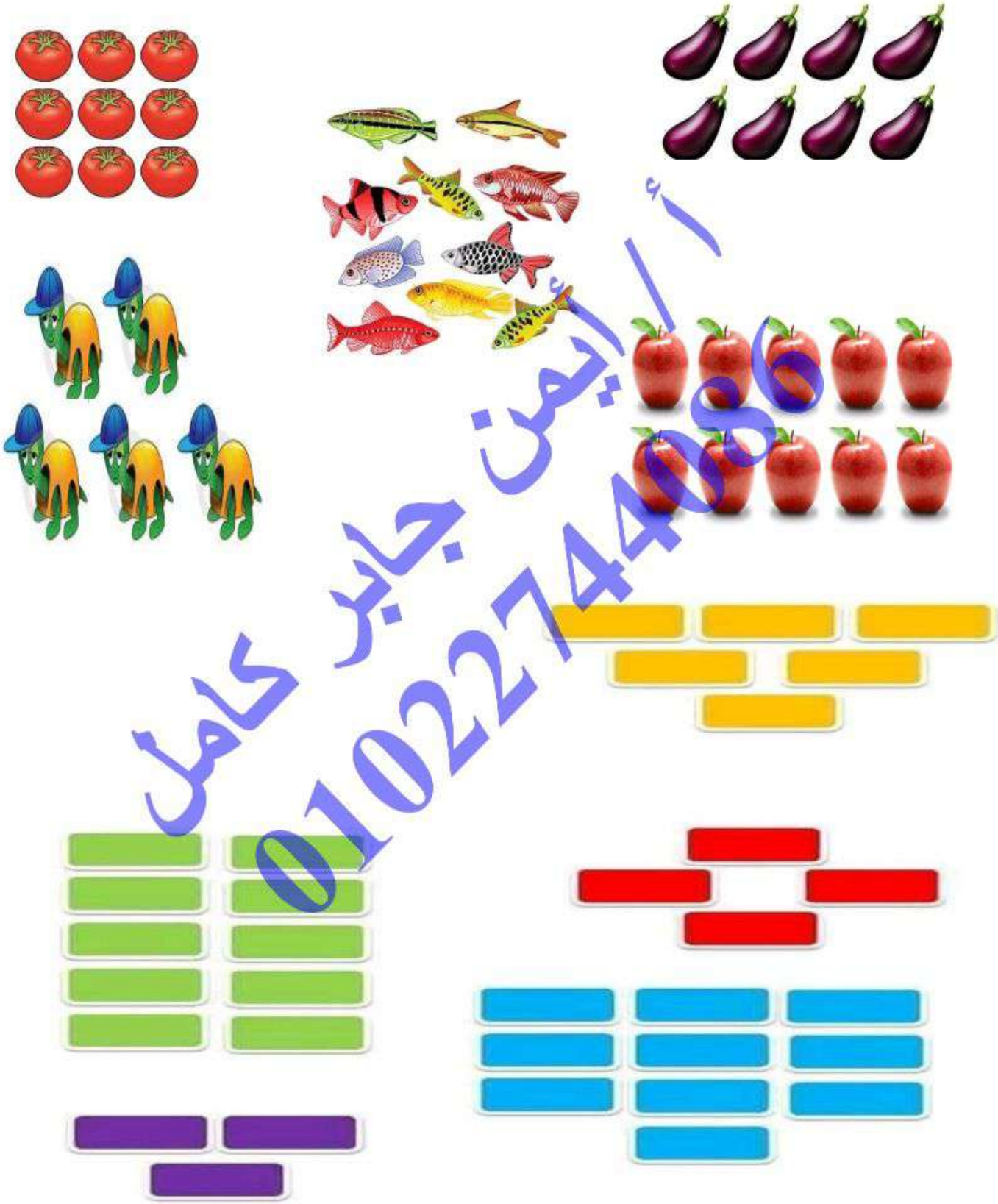

أ / أيمن جابر كامل 01022744086

Count and circle the correct number;

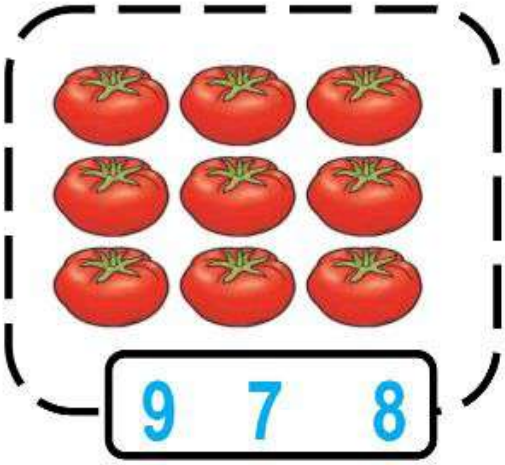

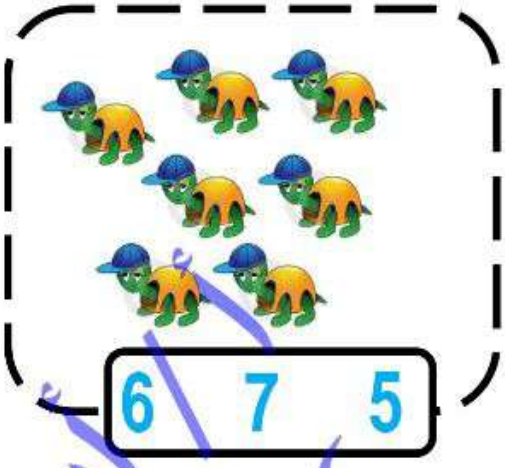

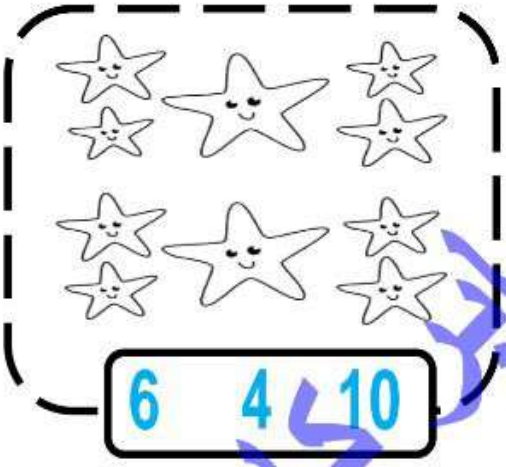

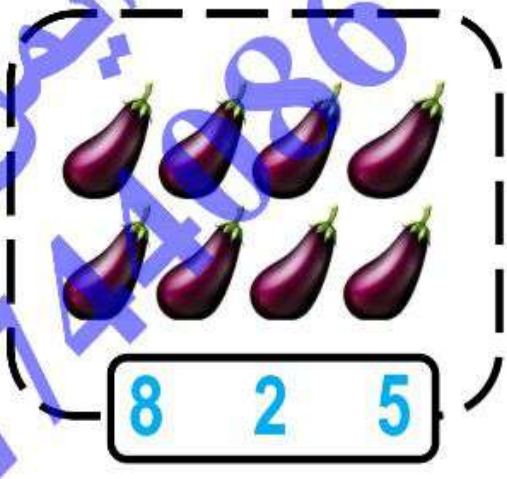

Count and write the number;

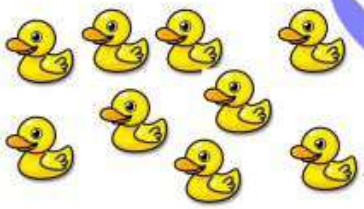

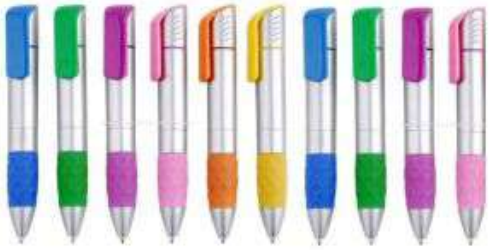

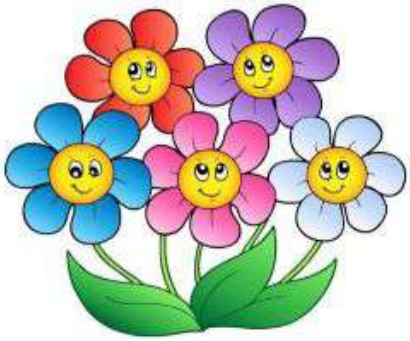

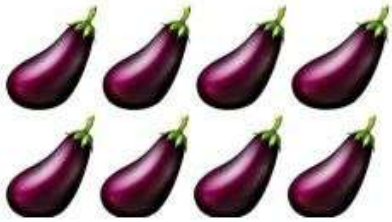

أ / أيمن جابر كامل 01022744086

Look and draw dots according to the given number:

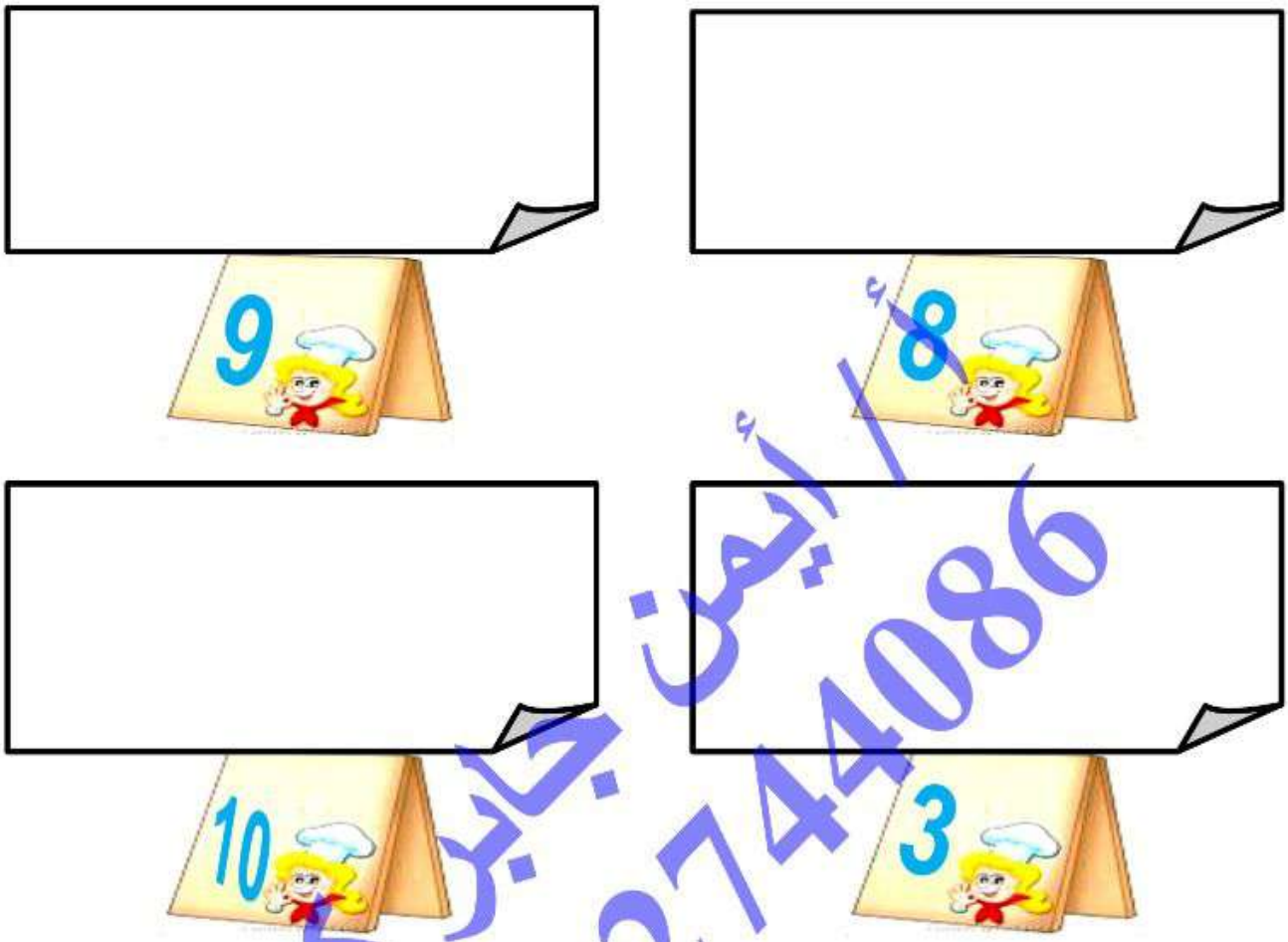

Look and colour only 10 each row;

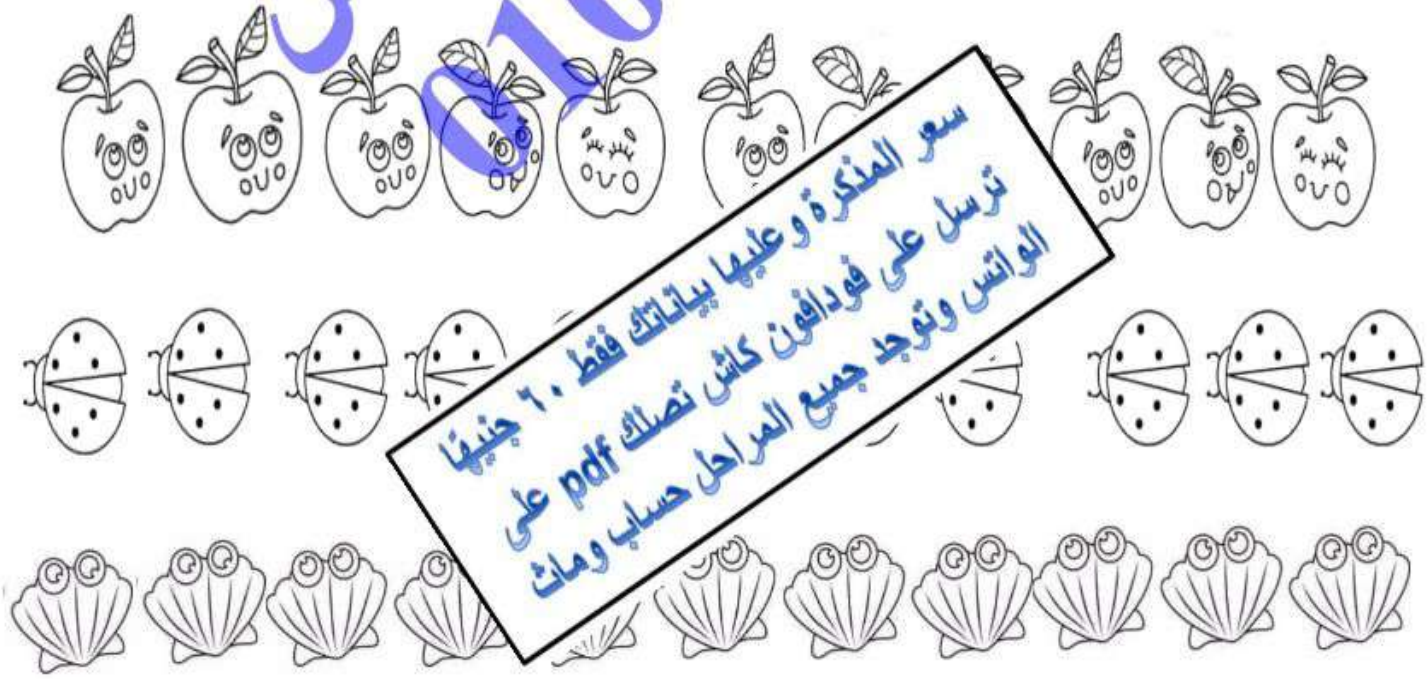

سعر المذكرة وعليها بياناتك فقط ٦٠ جنيهًا
ترسل على فودافون كاش تصلك pdf على
الواتس وتوجد جميع المراحل حساب ومات

أ / أيمن جابر كامل 01022744086

Count and write the number;

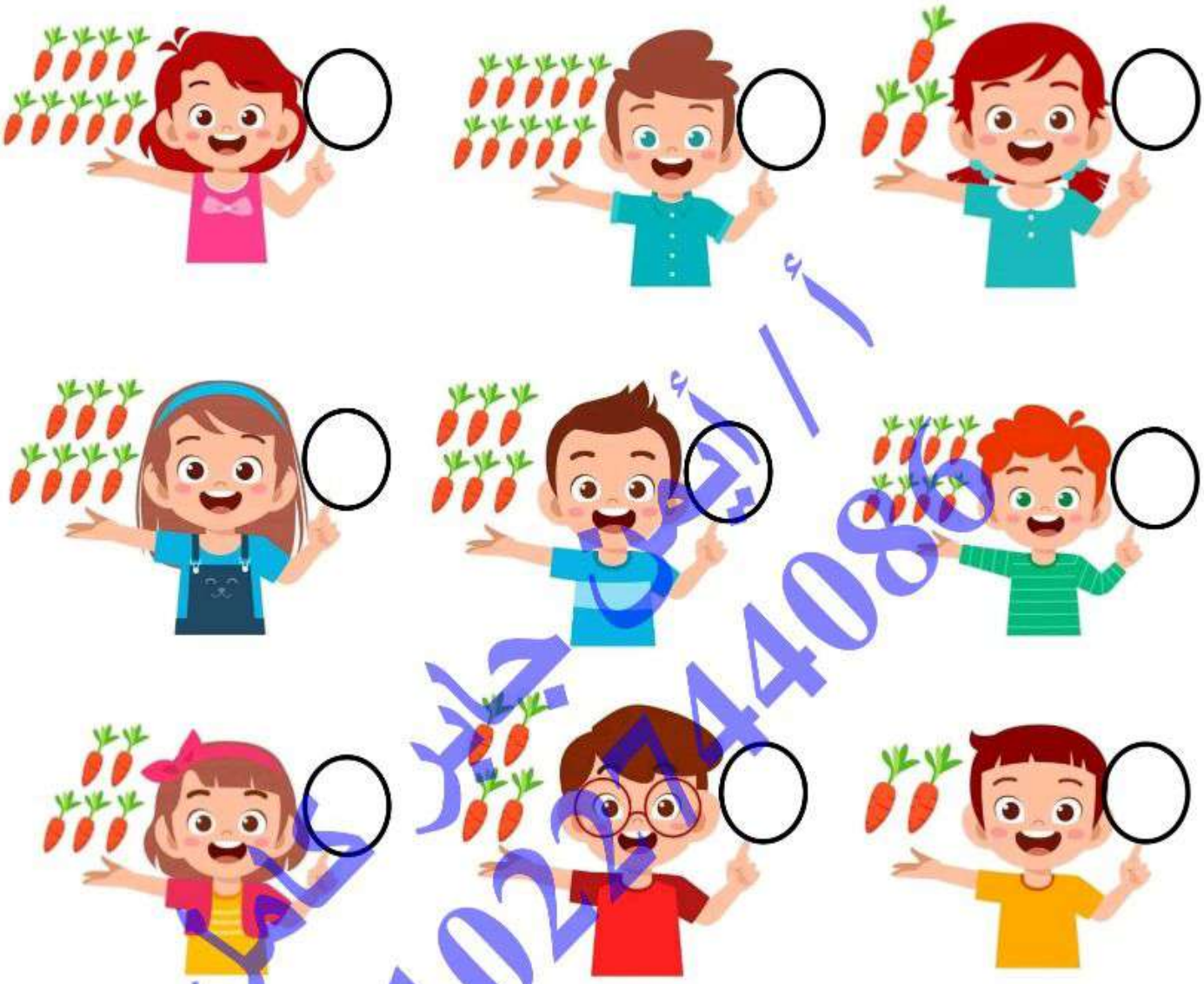

Count and match ;

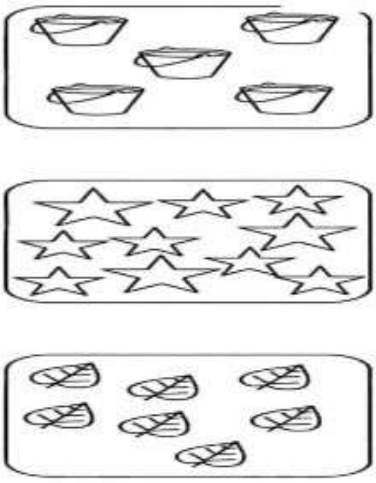

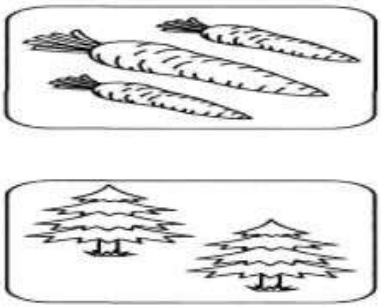

2

5

7

3

10

أ / أيمن جابر كامل 01022744086

Count and write the number;

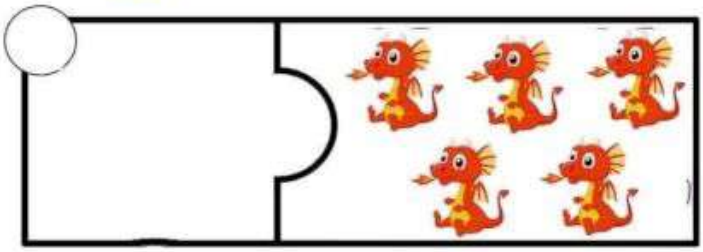

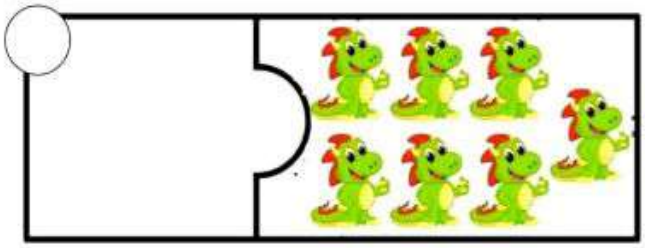

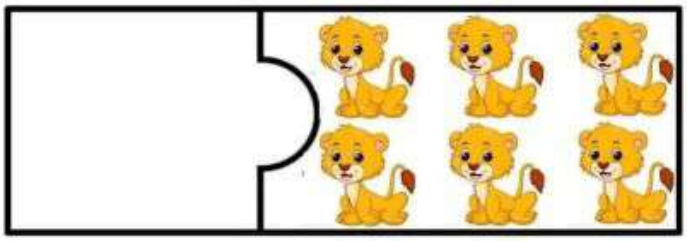

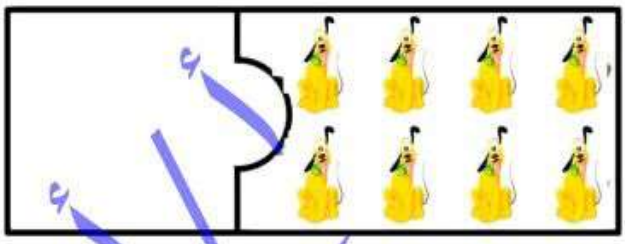

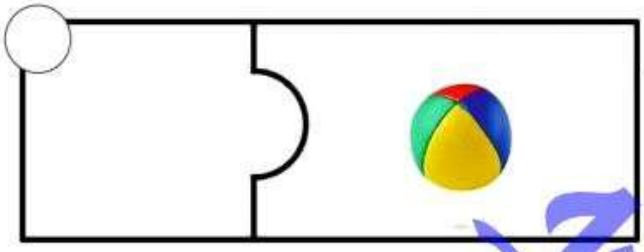

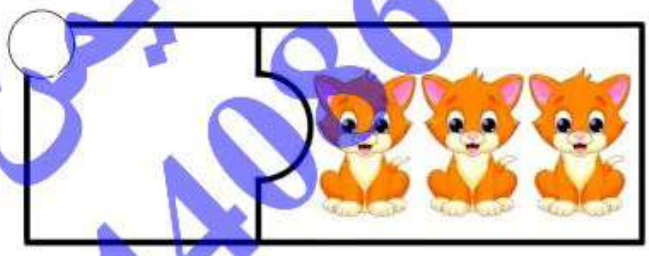

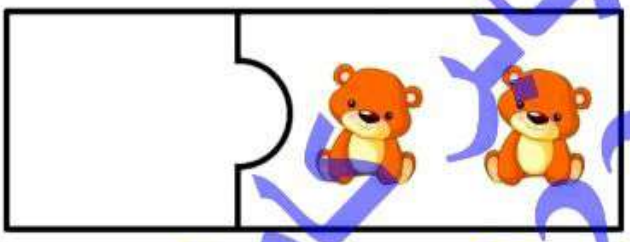

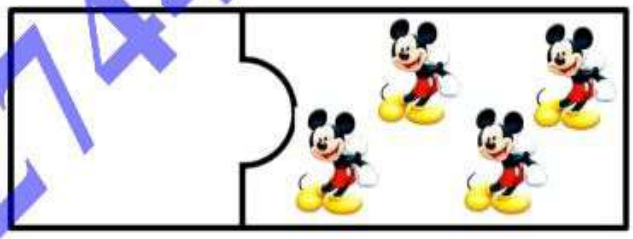

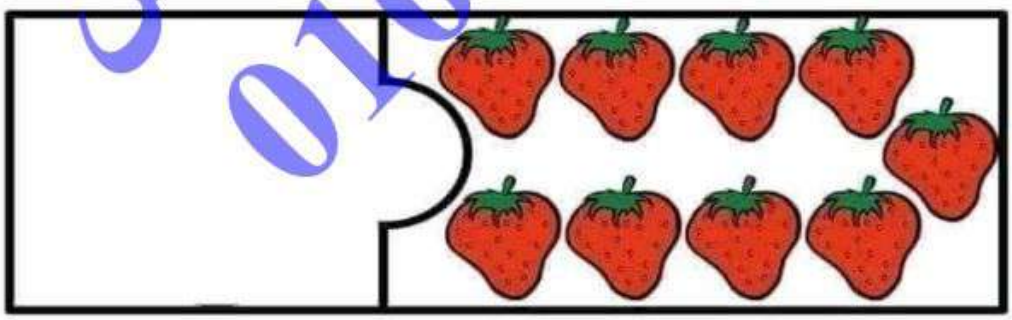

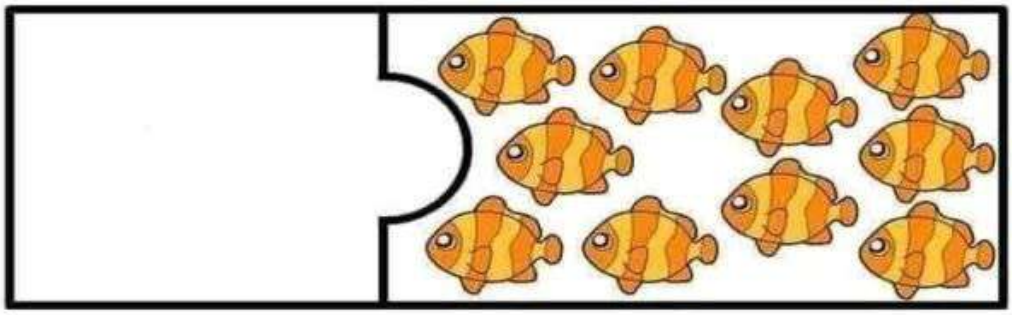

أ / أيمن جابر كامل 01022744086

Colour, count and write the number;

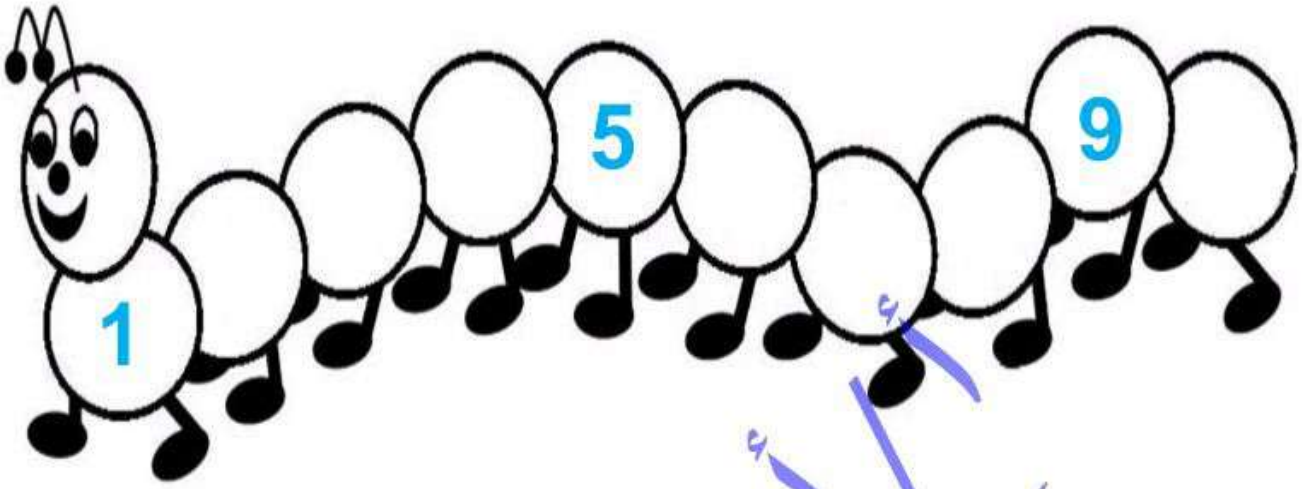

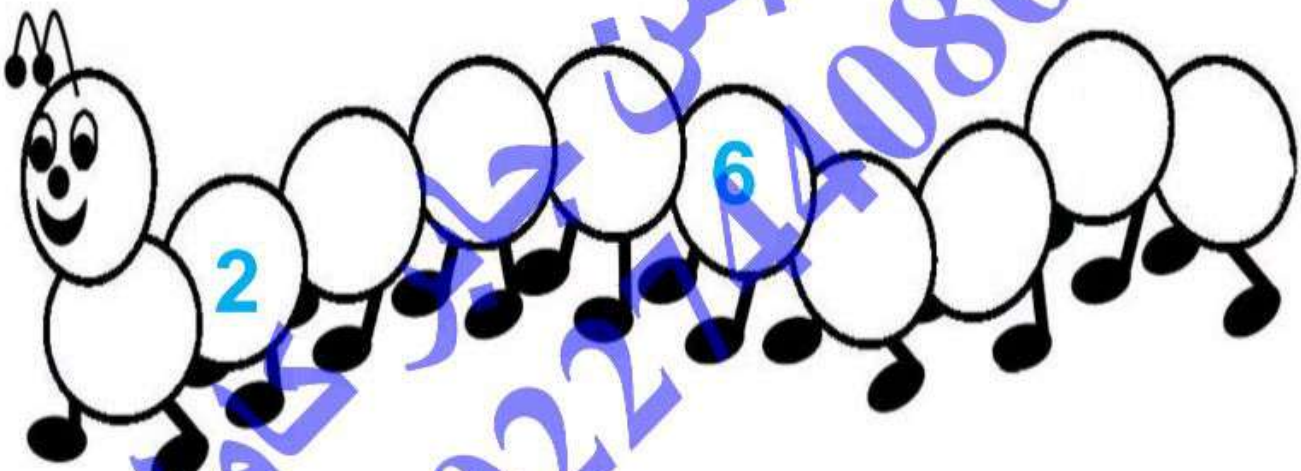

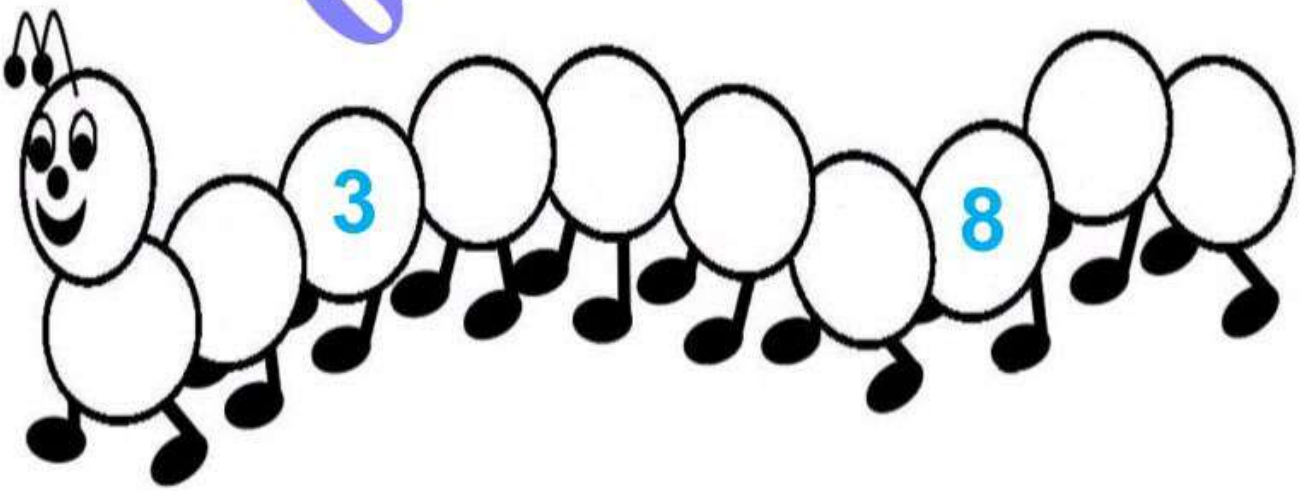

أ / أيمن جابر كامل 01022744086

Classify objects to identify simple patterns

1					
2					
3					
4					
5					
6					
7					
8					
9					
10					

أ / أيمن جابر كامل 01022744086

سعر المذكرة وعليها بياناتك فقط ٦٠ جنيهًا
ترسل على فودافون كاش تصلك pdf على
الواتس وتوجد جميع المراحل حساب وماث

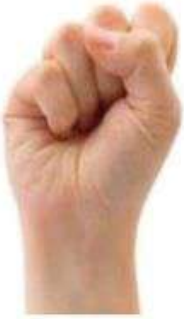

0

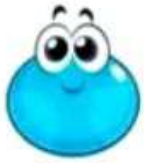

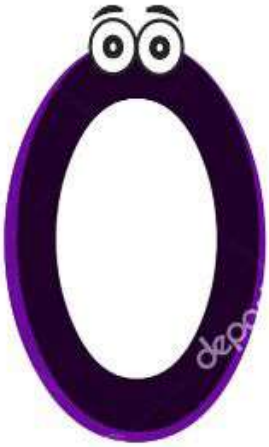

zero

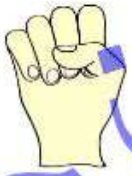

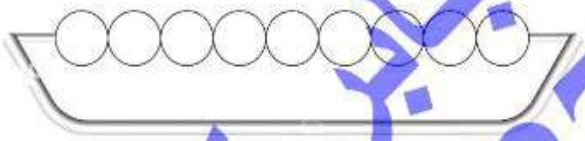

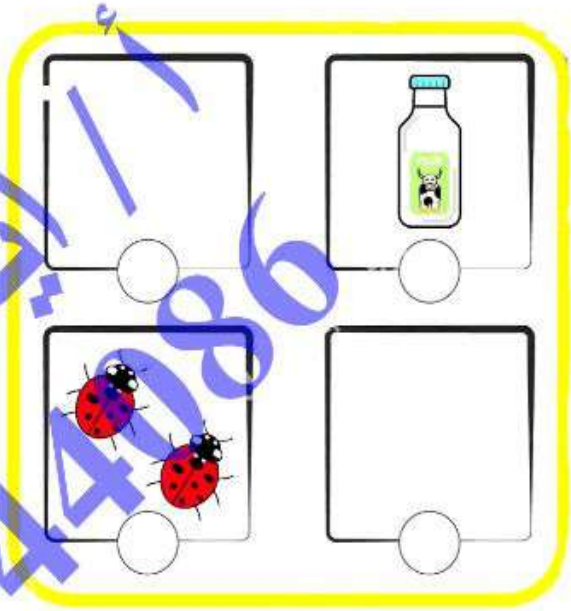

0

0

0

سعر المذكرة وعليها بياناتك فقط ٦٠ جنيهًا
ترسل على فودافون كاش تصلك pdf على
الواتس وتوجد جميع المراحل حساب وماث

أ / أيمن جابر كامل 01022744086

Count and write the number;

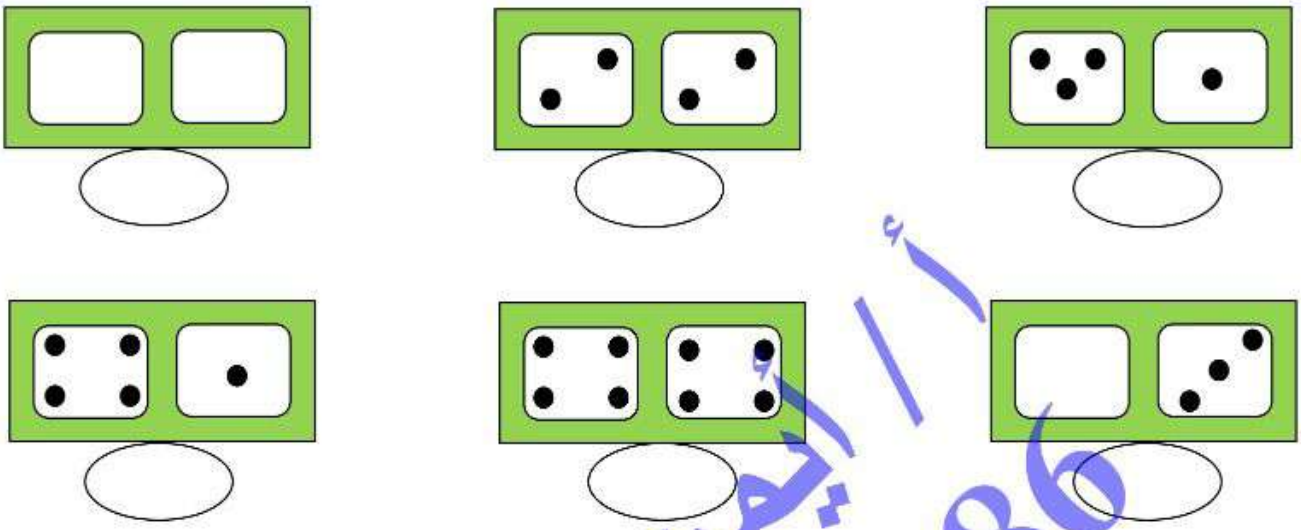

Count and circle the correct number;

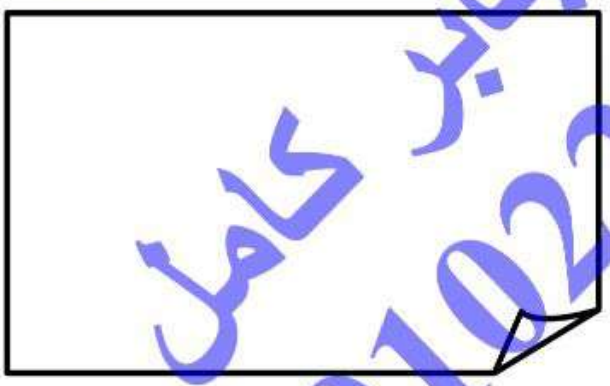

(1 - 0 - 2)

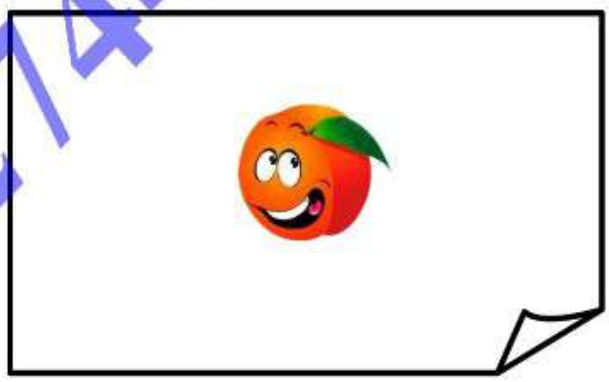

(1 - 3 - 2)

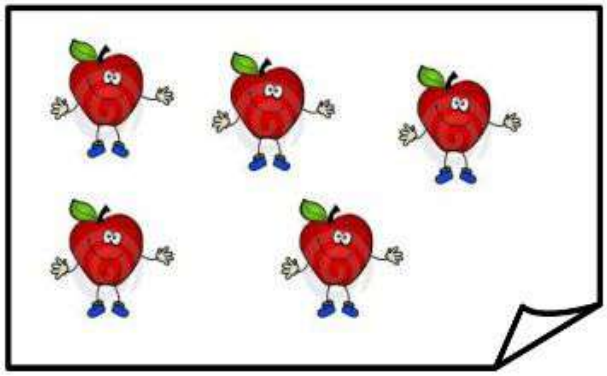

(1 - 5 - 6)

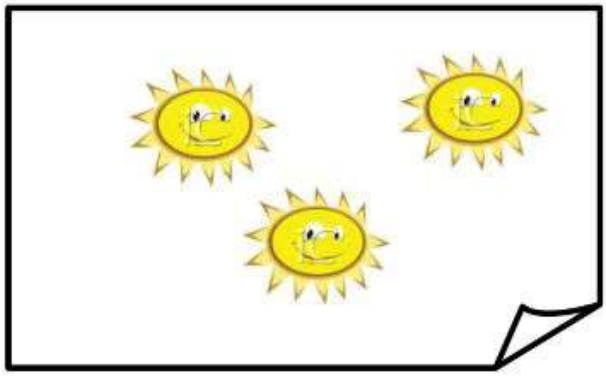

(1 - 4 - 3)

أ / أيمن جابر كامل 01022744086

Count and write the number;

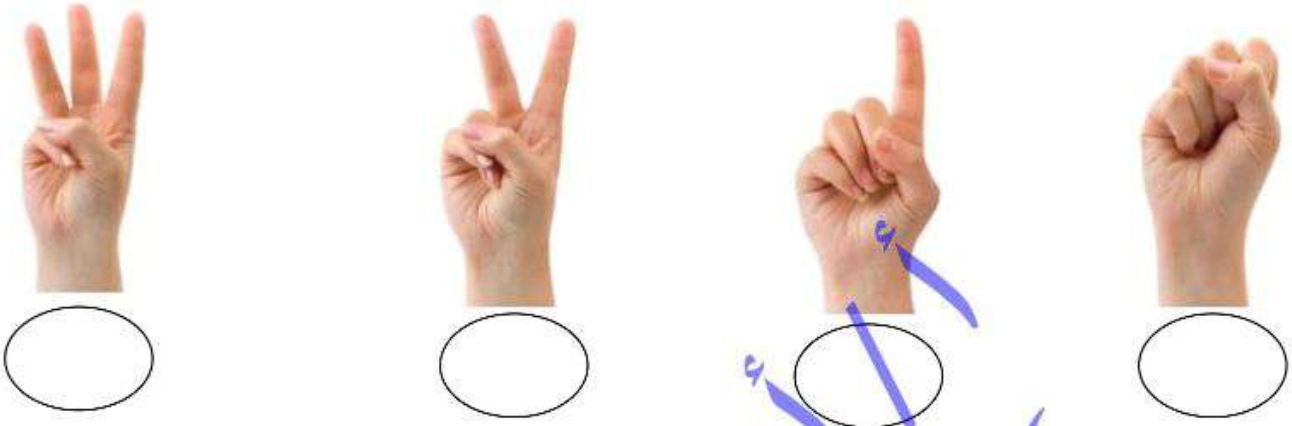

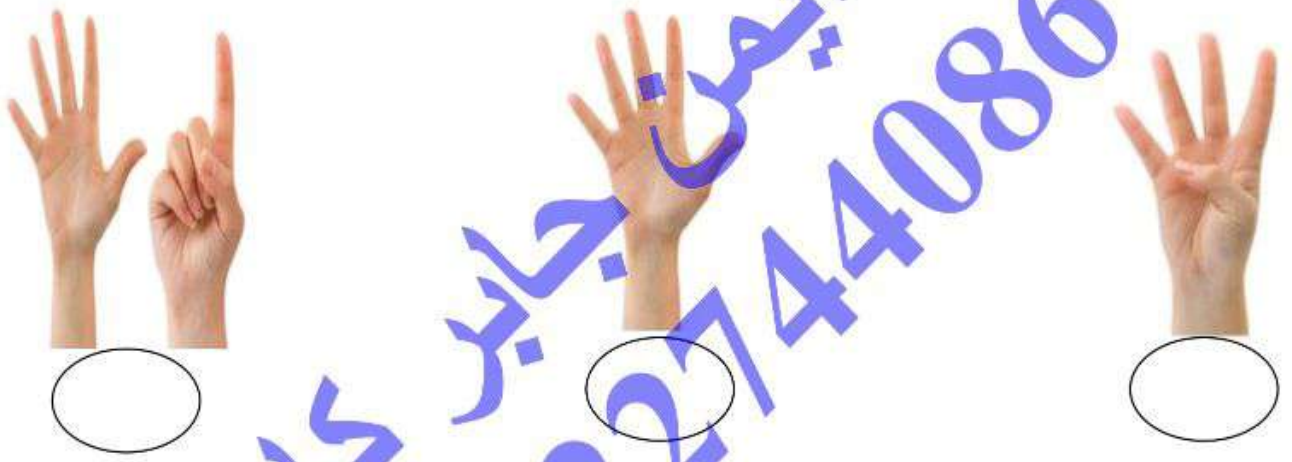

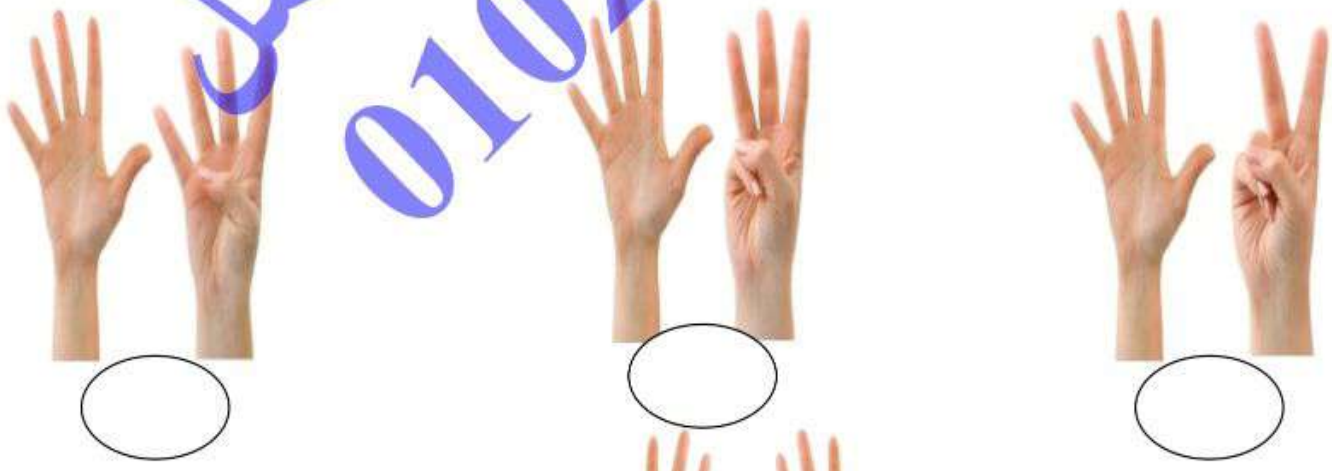

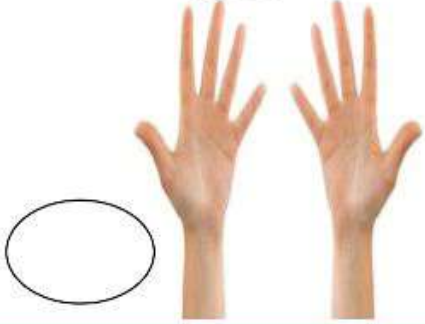

أ/ أيمن جابر كامل 01022744086

Complete in the same pattern;

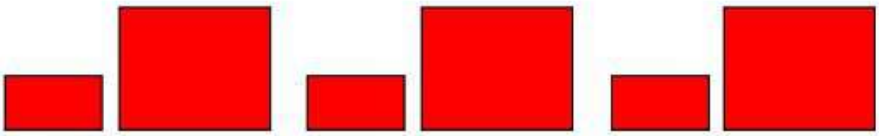

.....

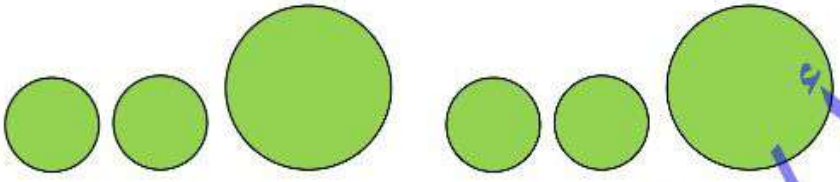

.....

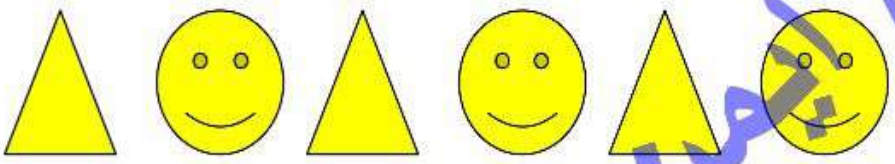

.....

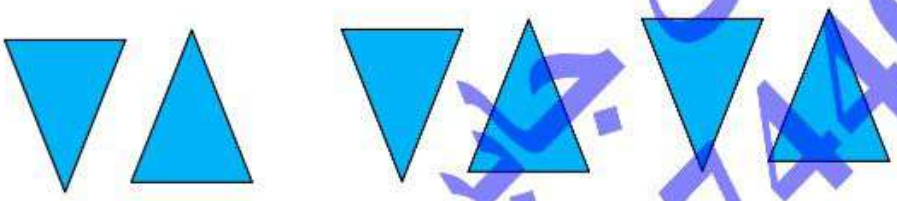

.....

Colour in the same pattern;

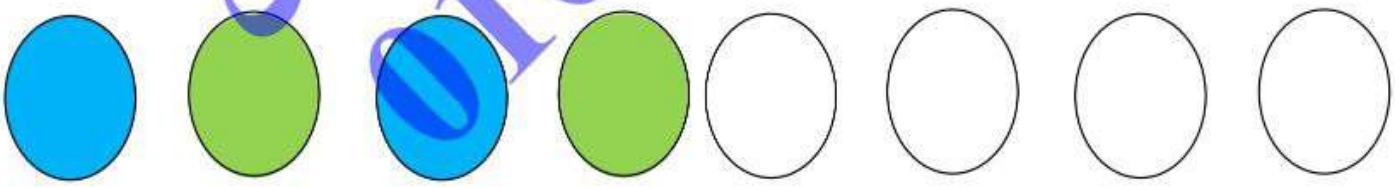

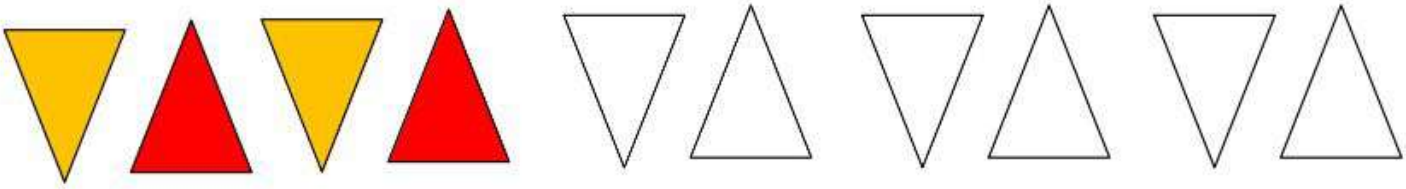

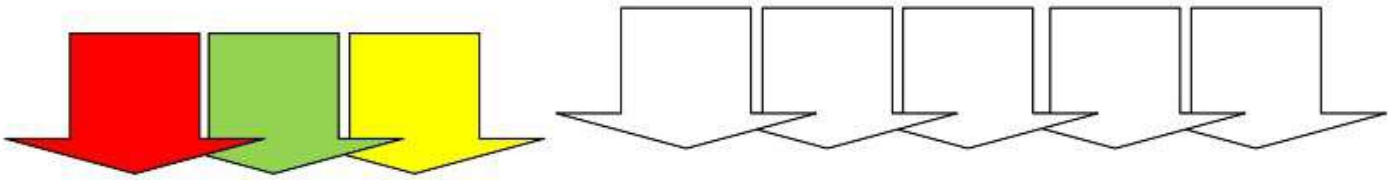

أ/ أيمن جابر كامل 01022744086

Count and write the number;

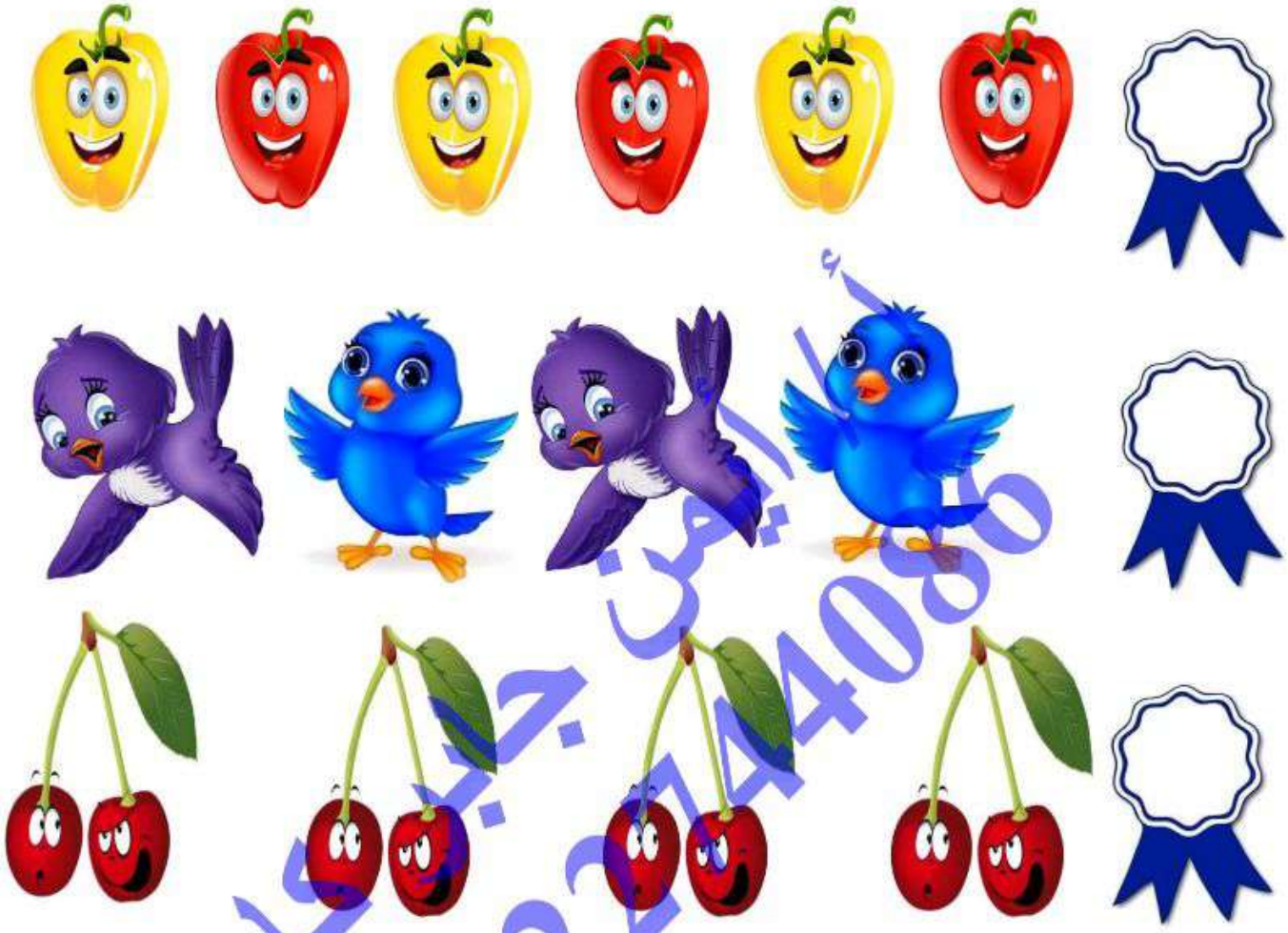

Count, add and write the total number;

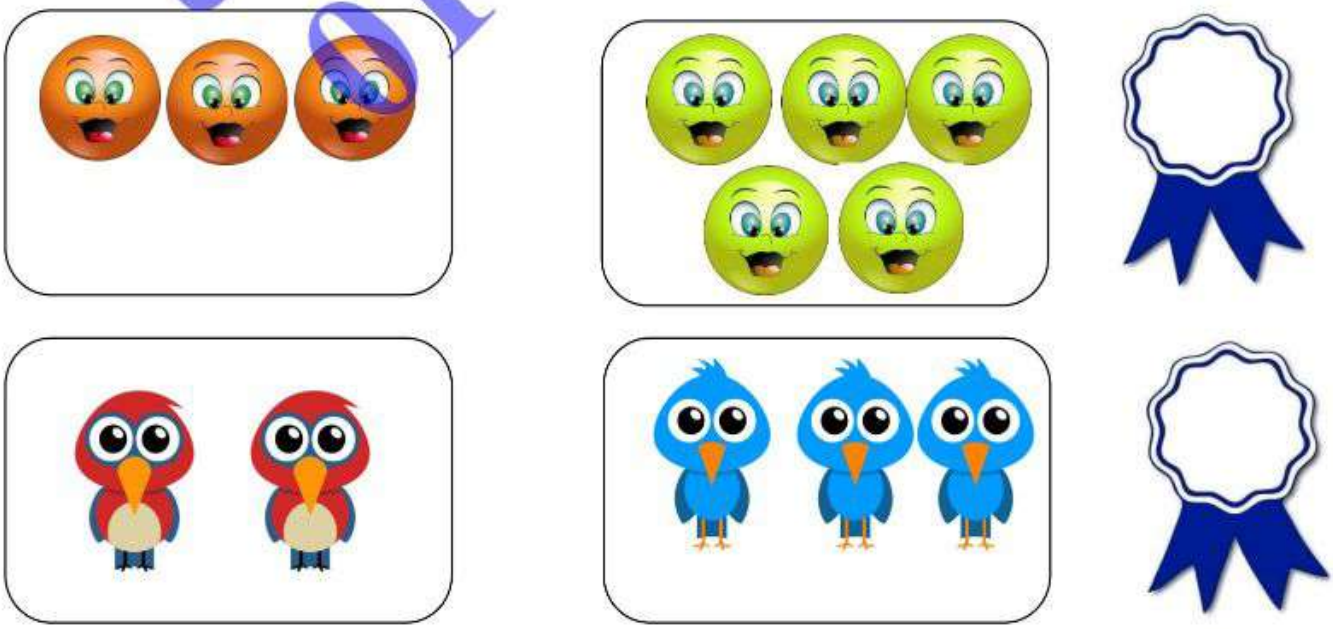

أ/ أيمن جابر كامل 01022744086

Count, add and write the total number as in the example;

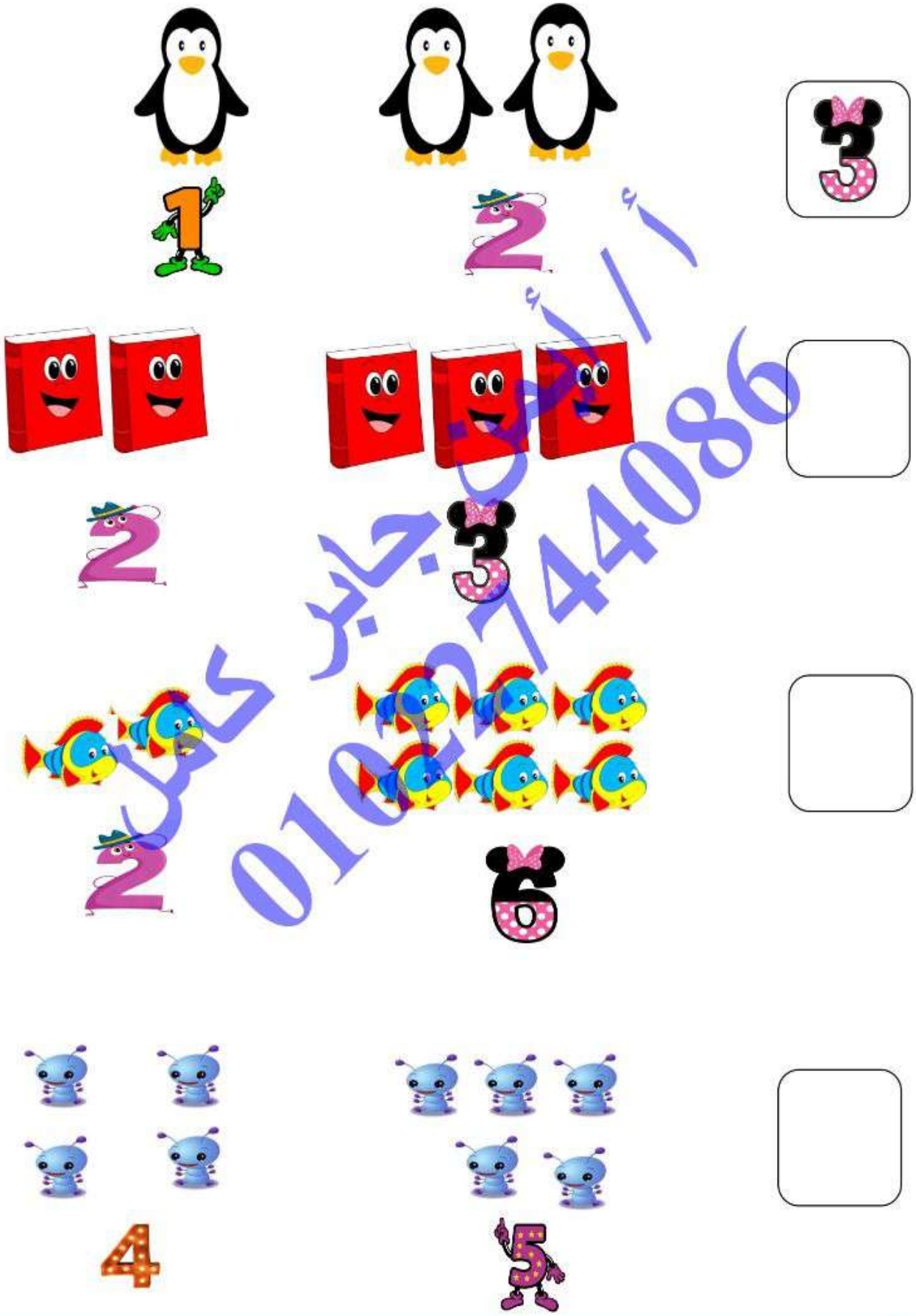

أ / أيمن جابر كامل 01022744086

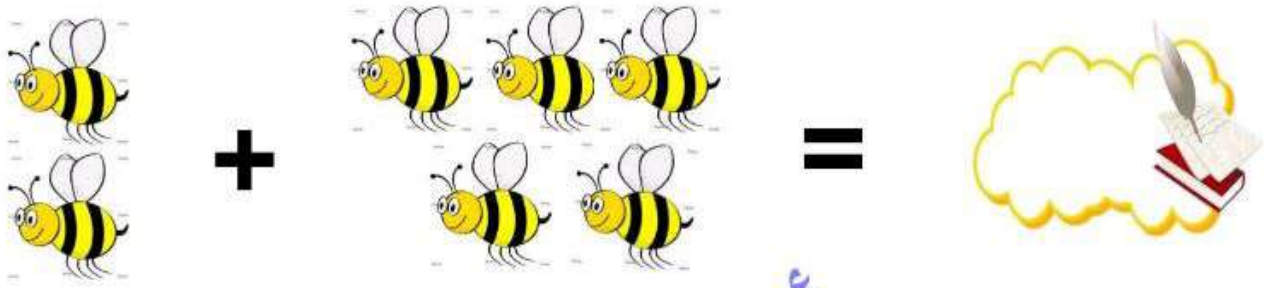

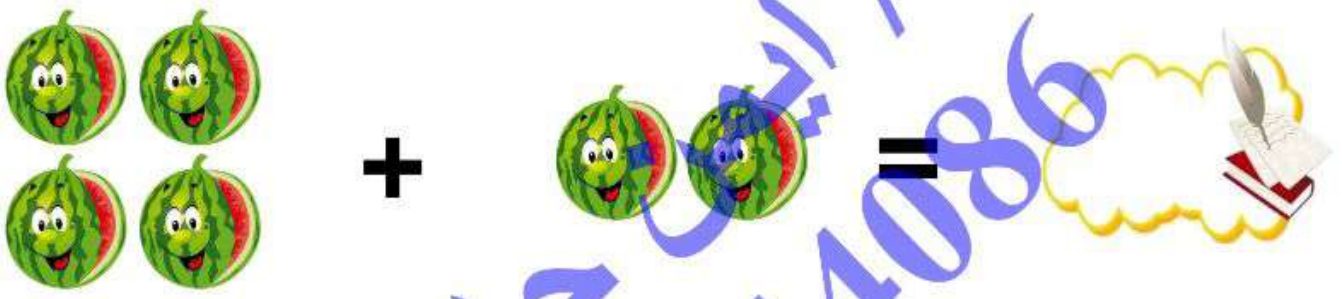

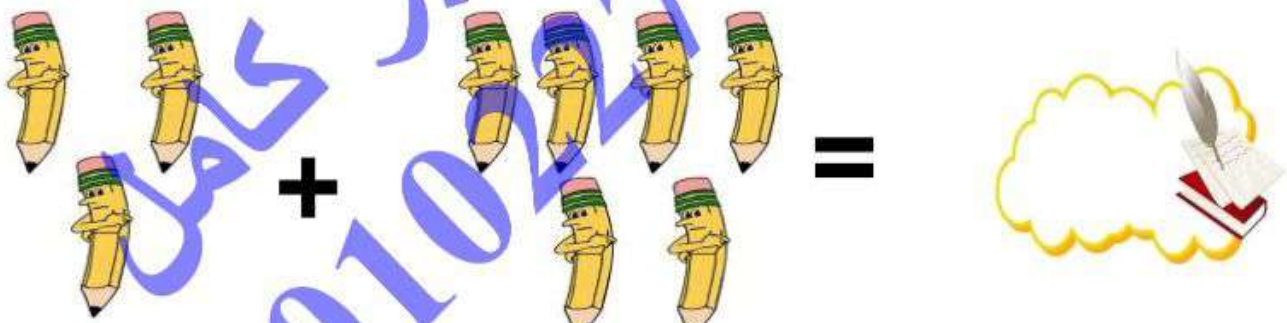

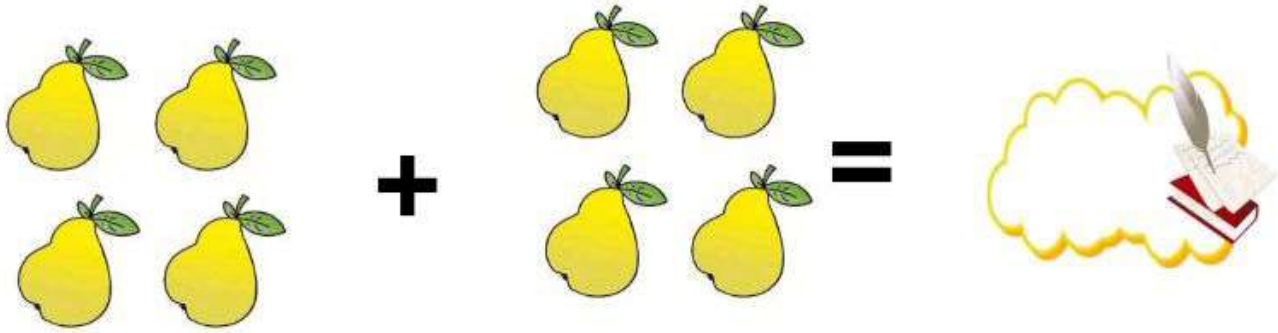

أ / أيمن جابر كامل 01022744086

Look and learn:

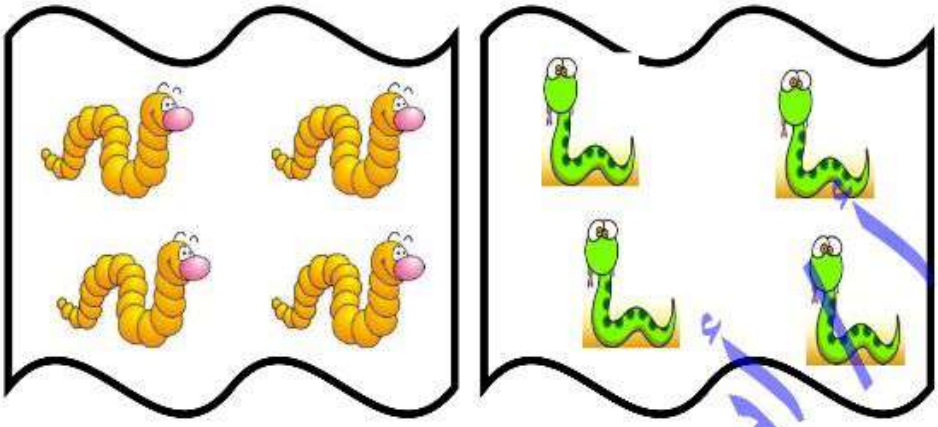

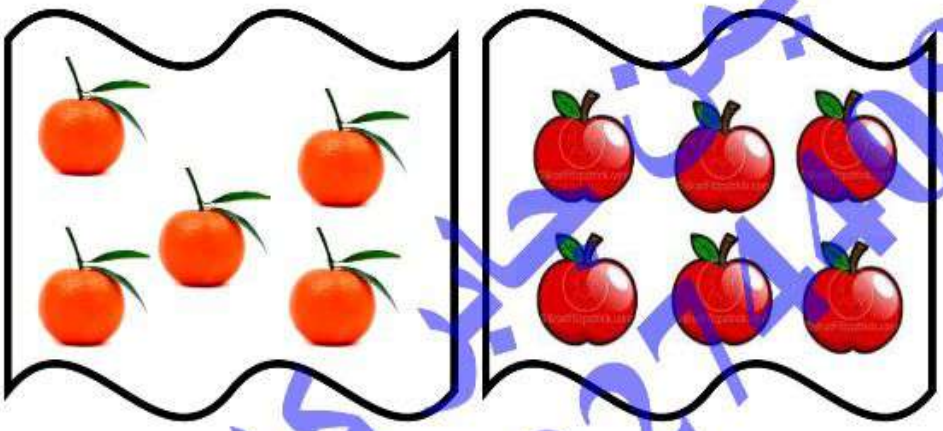

Equal

=

Not equal

≠

Count, add and write the total number :

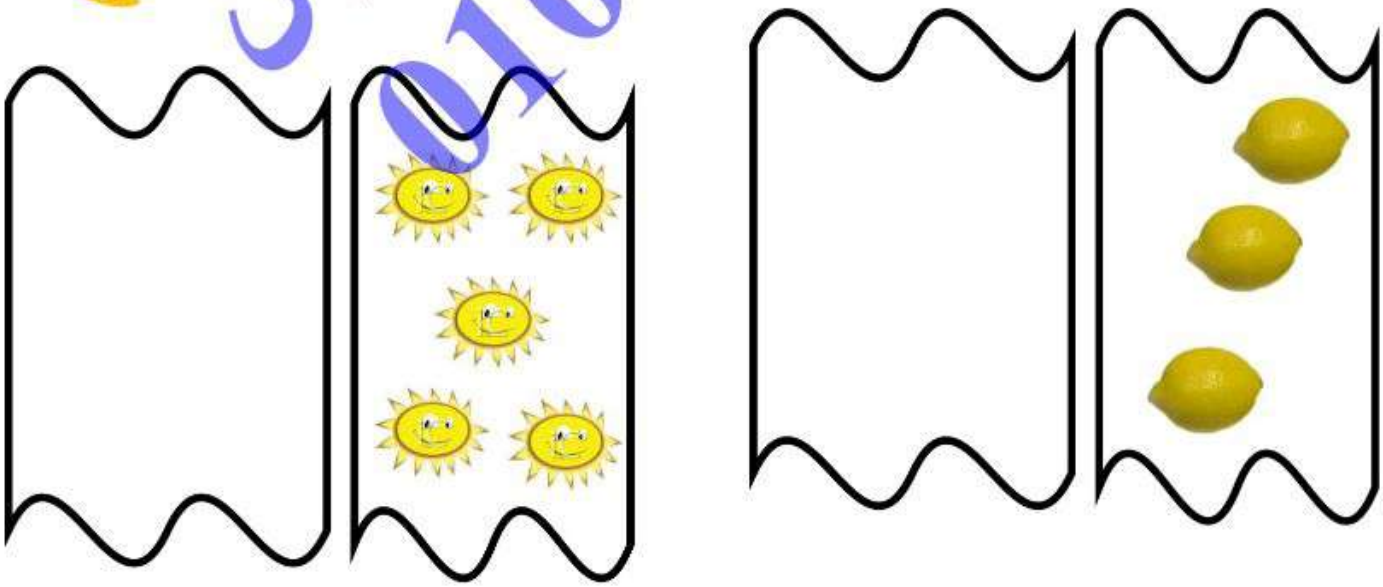

أ/ أيمن جابر كامل 01022744086

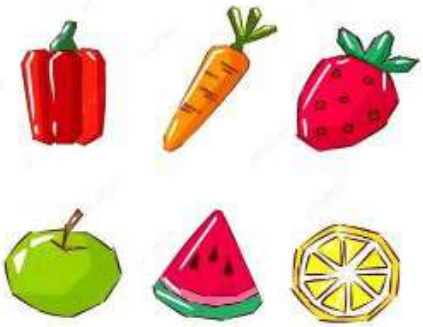

Count and write the number then circle the correct value as in the example;

greater than

smaller than

equal

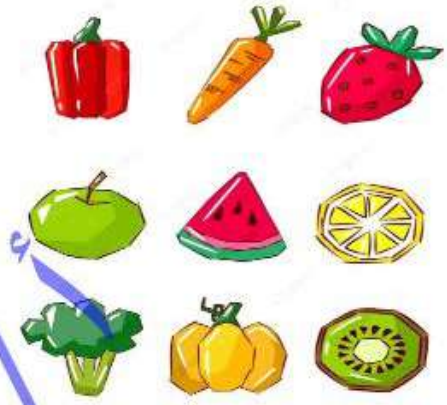

6

9

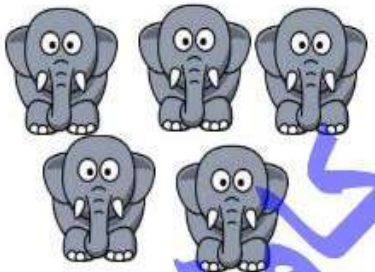

greater than

smaller than

equal

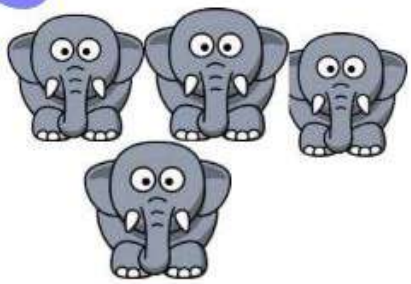

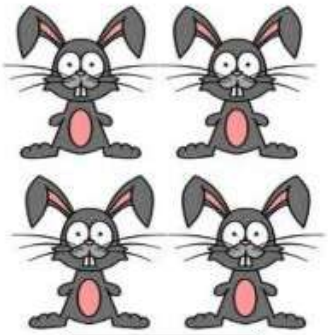

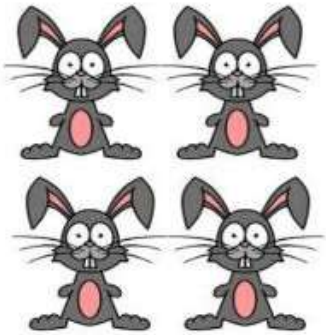

greater than

smaller than

equal

أ / أيمن جابر كامل 01022744086

Draw according to the given number :

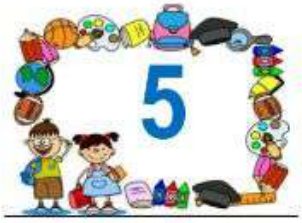

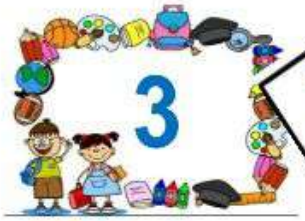

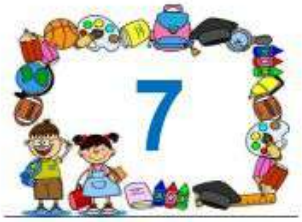

سعر المذكرة وعليها بياناتك فقط ٦٠ جنيهًا
ترسل على فودافون كاش تصلك pdf على
الواتس وتوجد جميع المراحل حساب وماث
أ / أيمن جابر كامل
01022744086

Put [✓] under the group that has 5 elements;

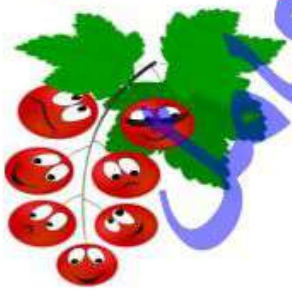

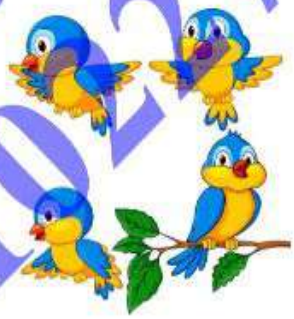

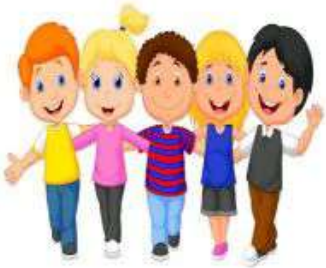

Put [✓] under the group that has 4 elements;

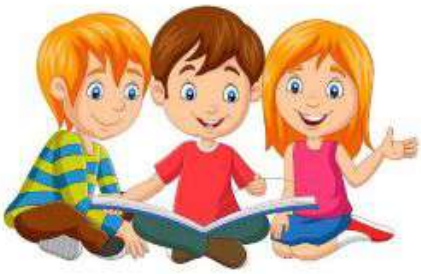

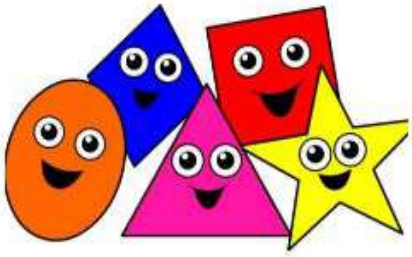

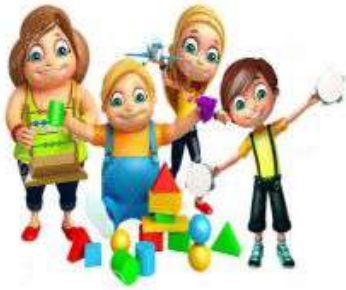

Look and learn:

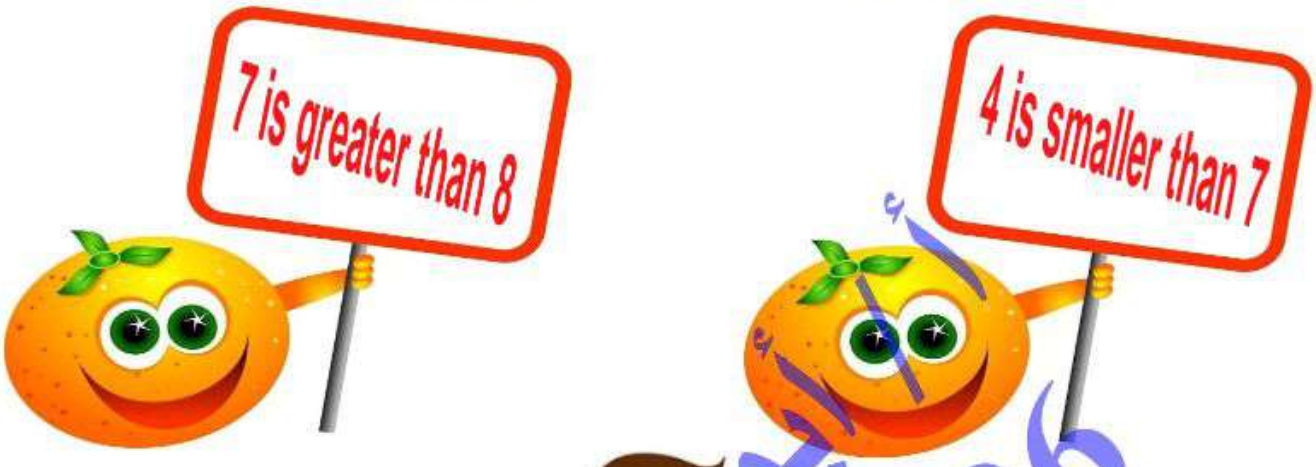

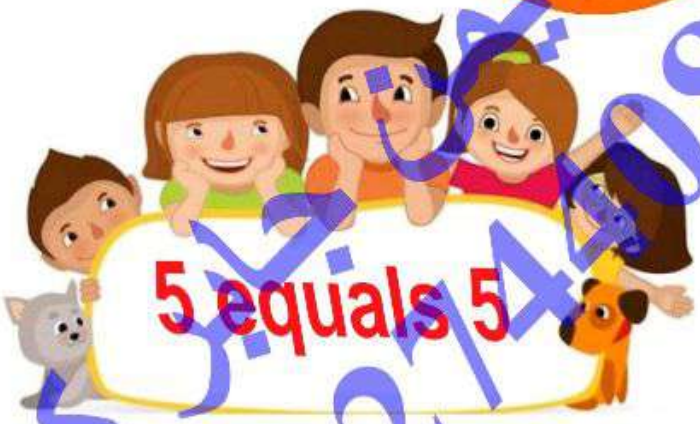

Colour the correct answer :

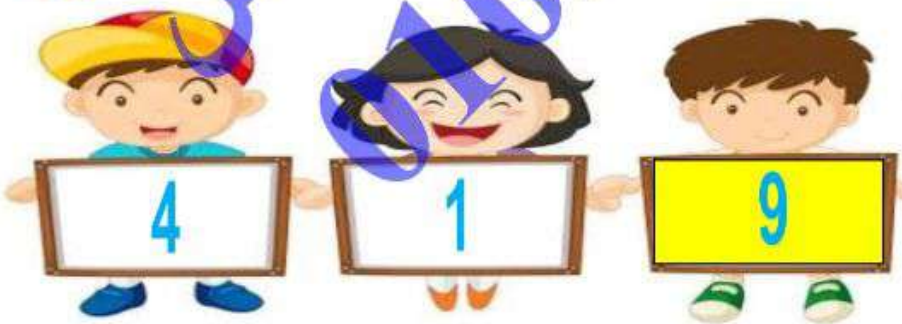

Greater than 5

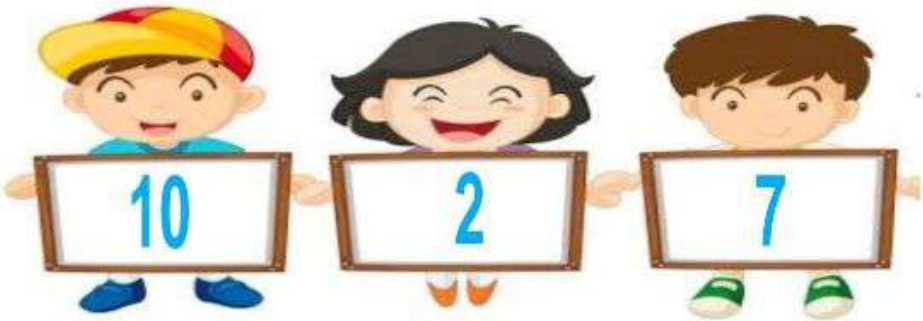

Smaller than 6

أ/ أيمن جابر كامل 01022744086

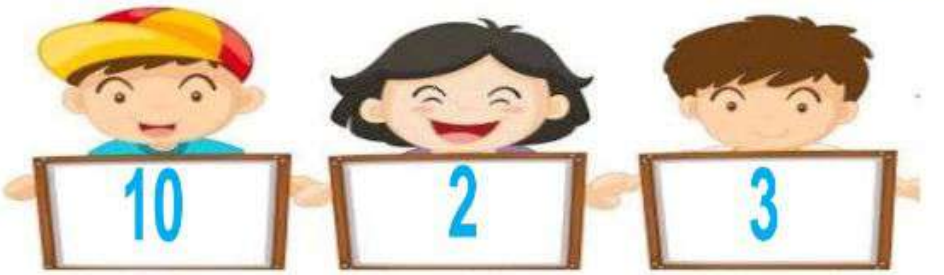

Greater than 4

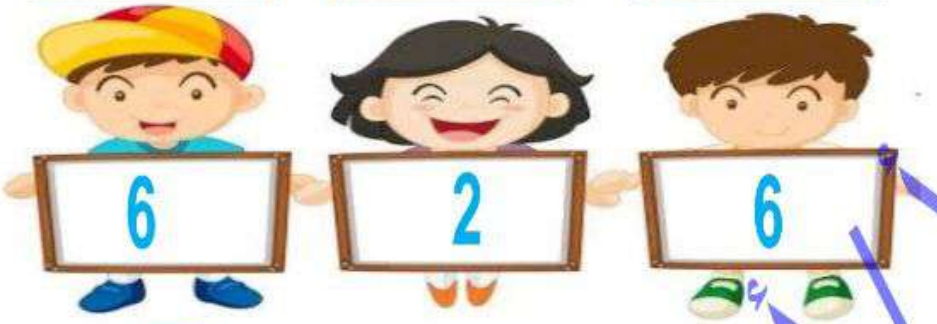

Equal 6

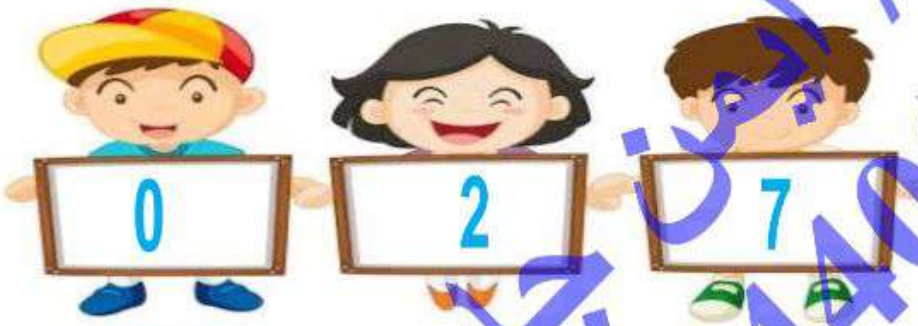

Greater than 6

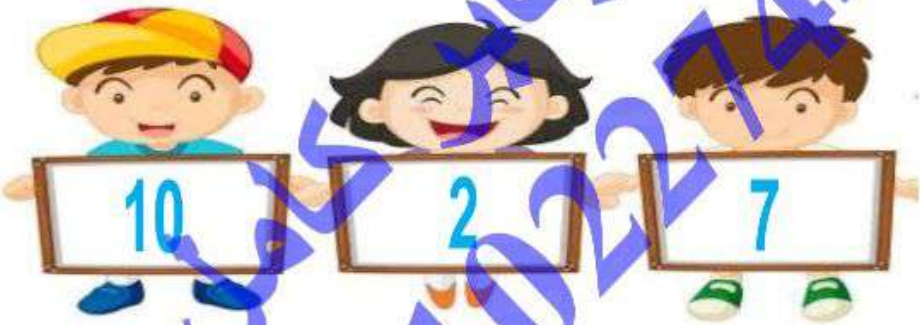

Smaller than 3

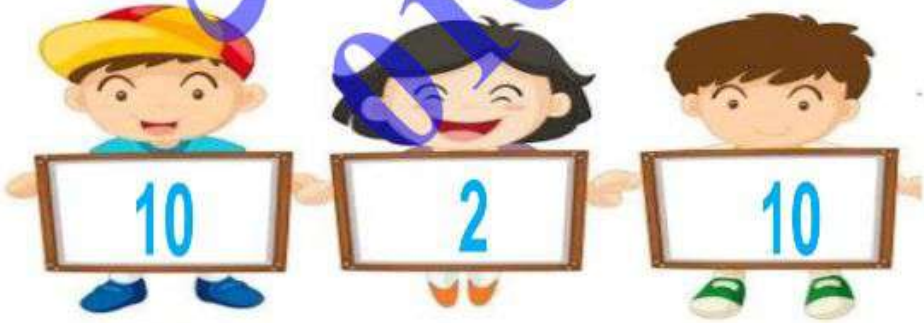

Equal 10

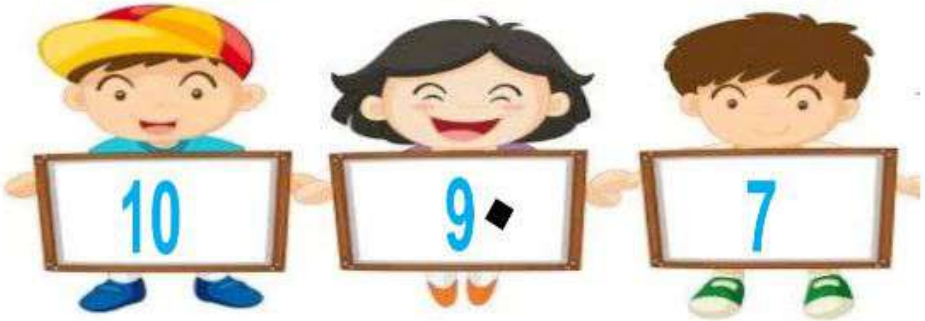

Smaller than 8

أ / أيمن جابر كامل 01022744086

Addition and Subtraction

Count and write the number ;

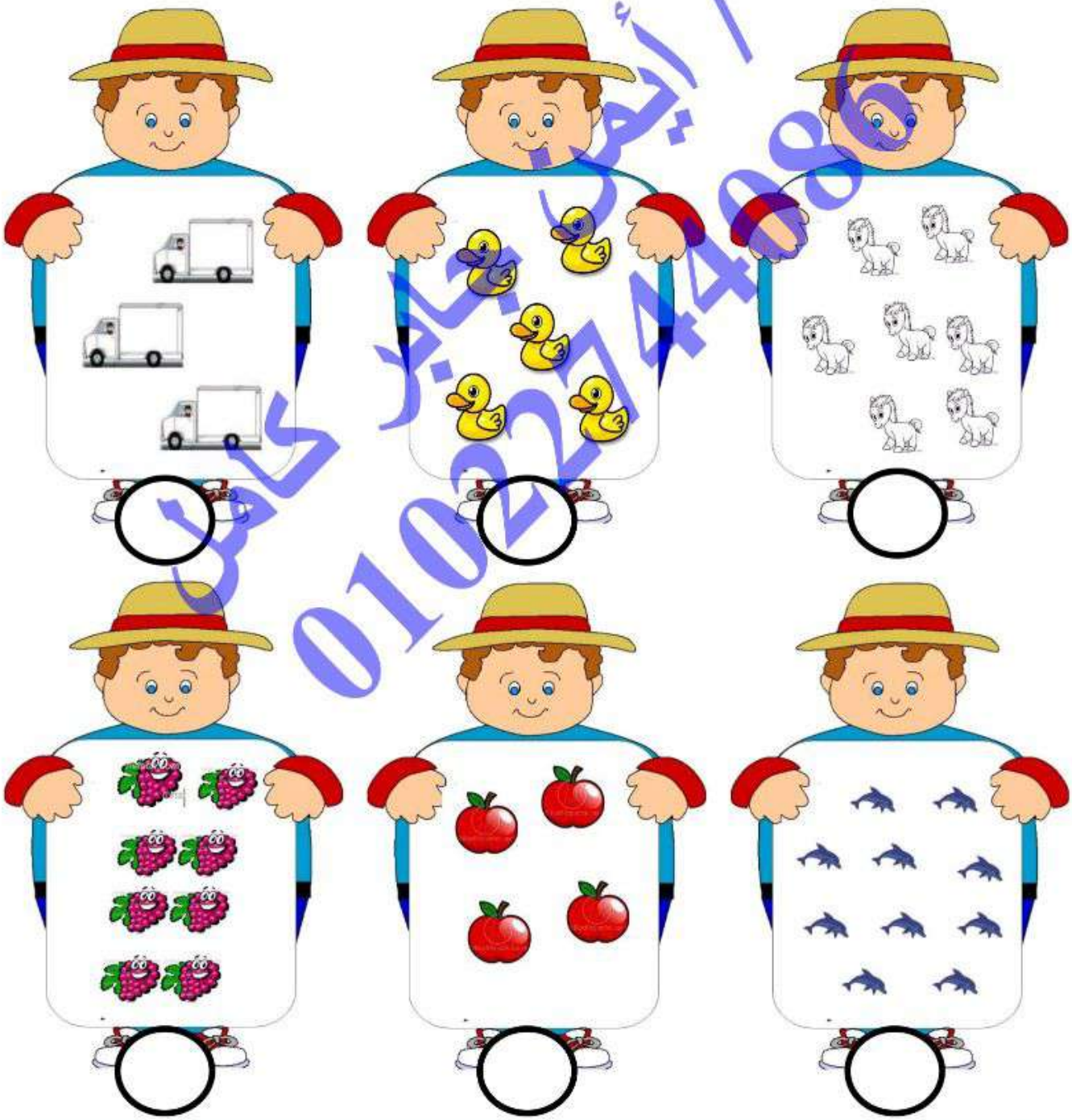

أ / أيمن جابر كامل 01022744086

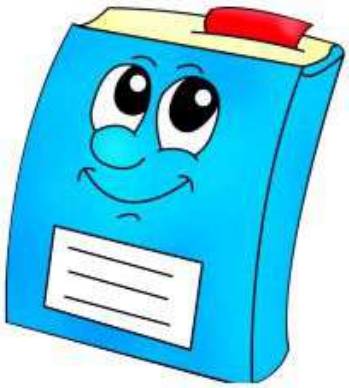

Mariam bought 5 [illegible] she bought 5 books. [illegible] bought [illegible]

سعر المذكرة وعليها بياناتك فقط ٦٠ جنيها
ترسل على فودافون كاش تصلك pdf على
الواتس وتوجد جميع المراحل حساب وماث

.....

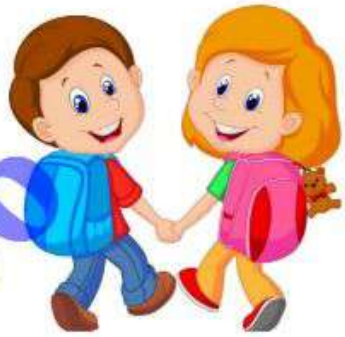

Ah[illegible] had 8 bounds. He gave his sister 3 bounds. How many bounds Ahmed has now ?

.....

أ / أيمن جابر كامل 01022744086

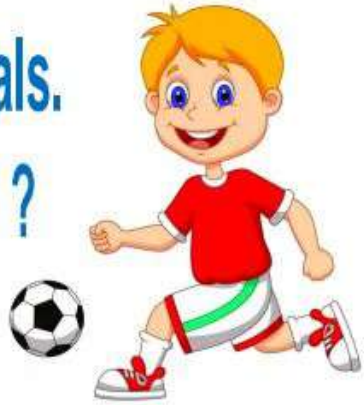

Aser scored 3 goals then he scored 5 goals. How many goals Aser scored all together ?

.....

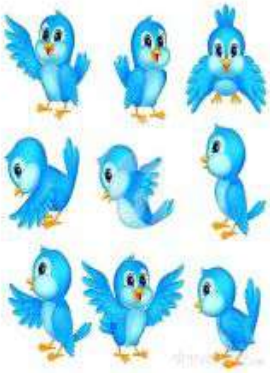

Amira saw 6 birds then she saw 3 birds. How many birds Amira saw all together.

.....

Compare the weights

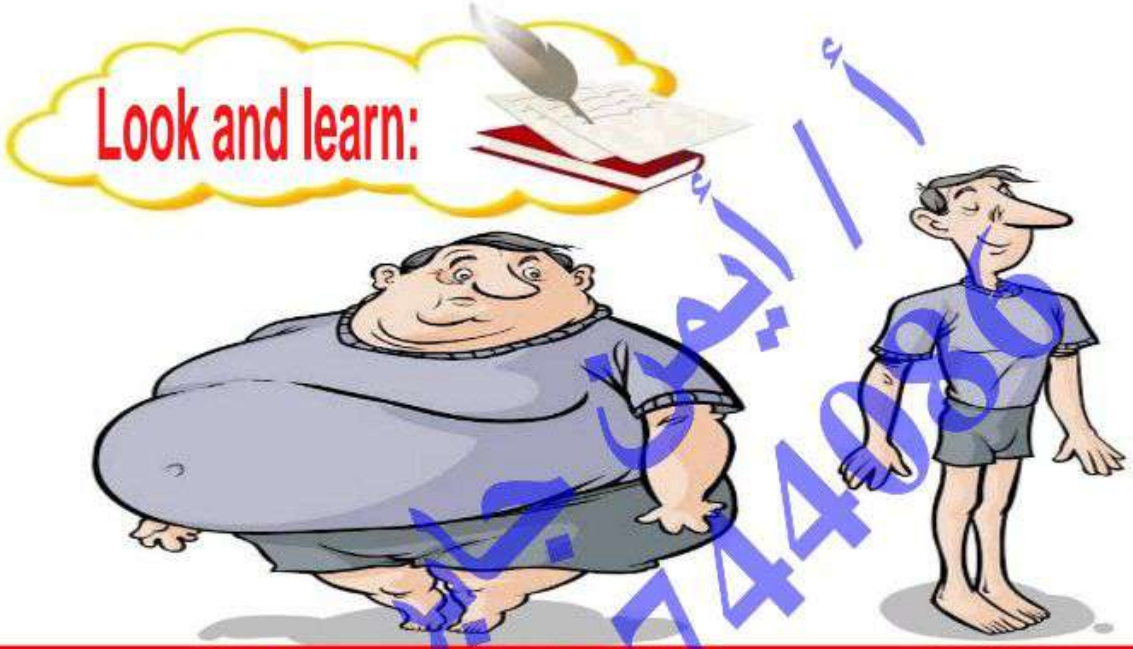

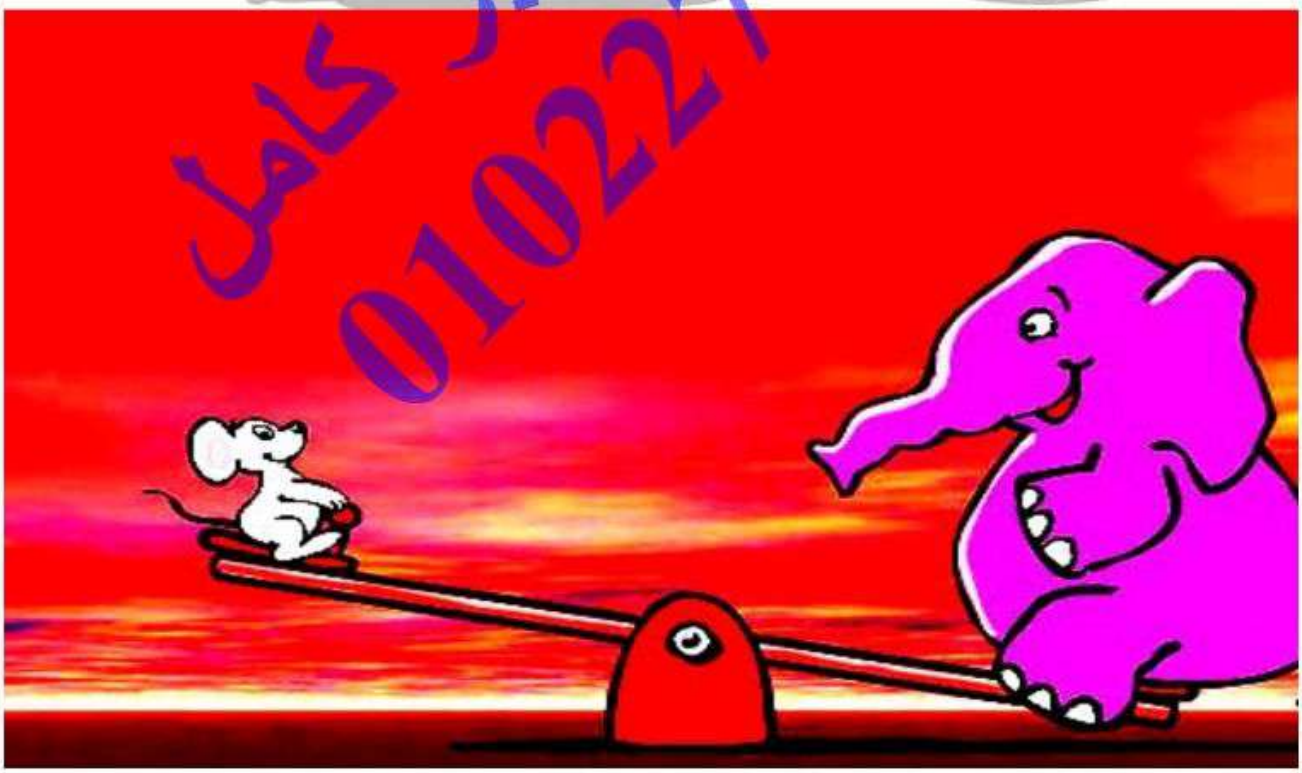

The mouse is lighter than the elephant

Elephant is heavier than the mouse

أ / أيمن جابر كامل 01022744086

Colour the lighter animal:

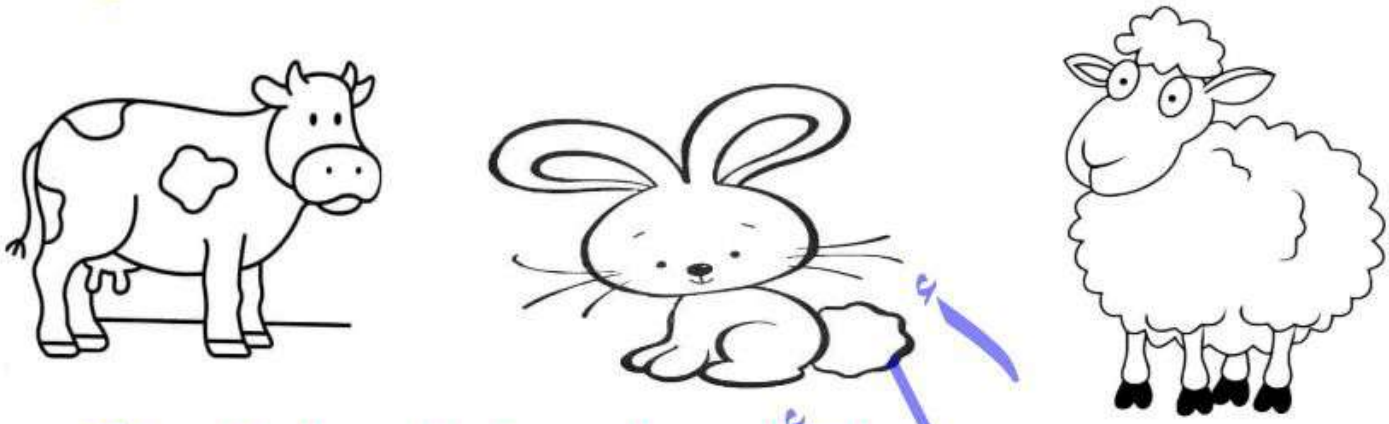

Colour the heavier animal:

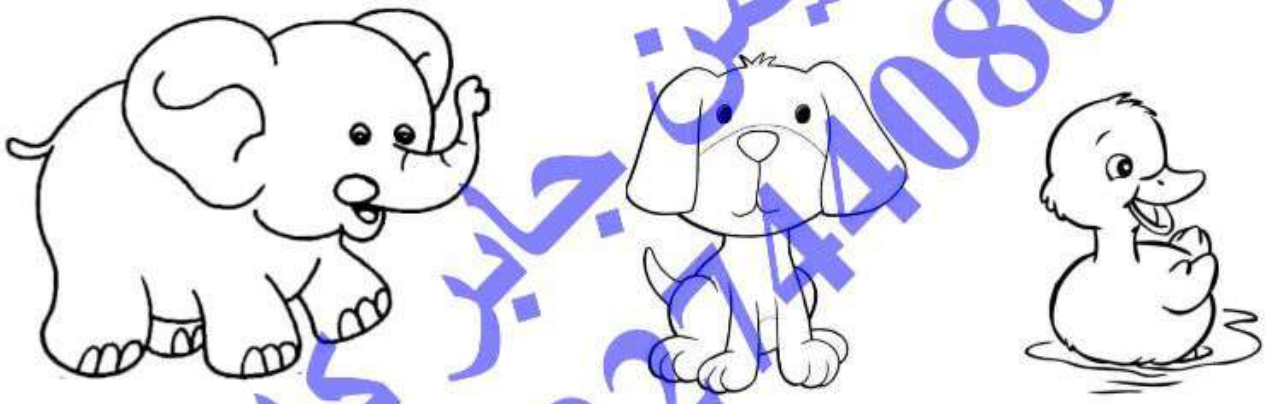

Circle the heavier object:

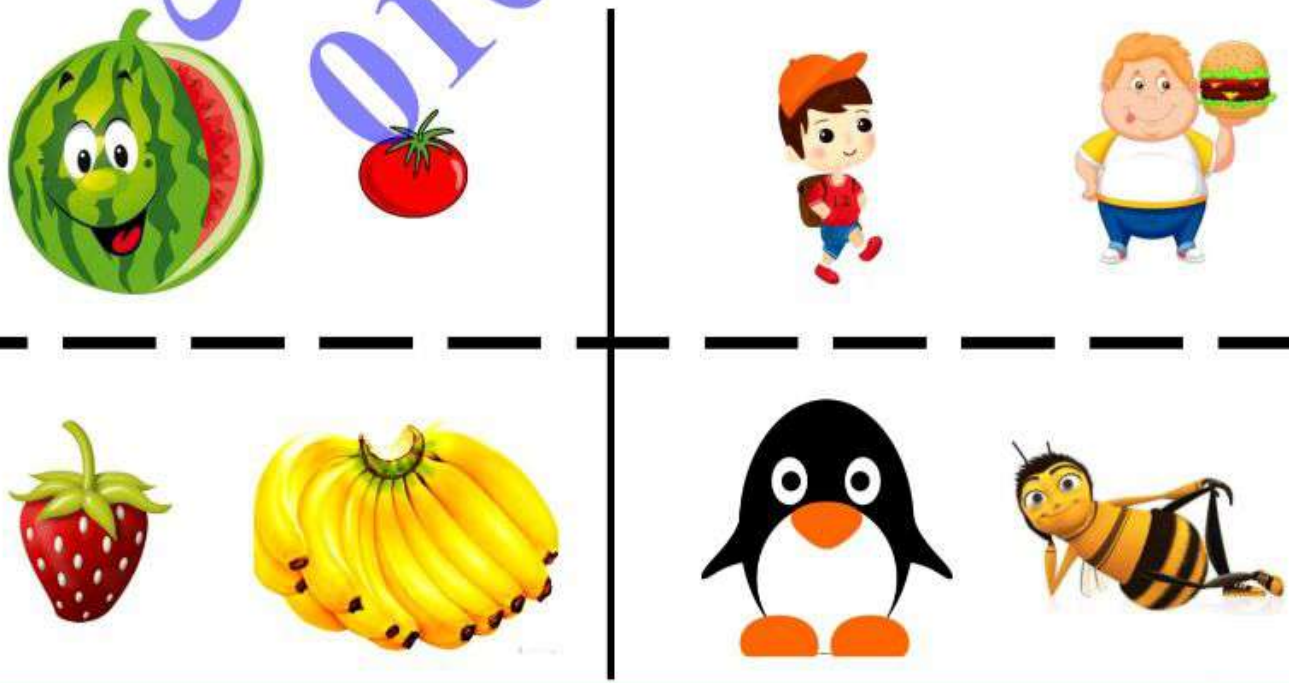

أ / أيمن جابر كامل 01022744086

Circle the lighter object:

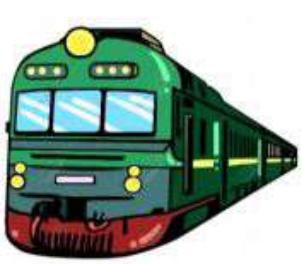
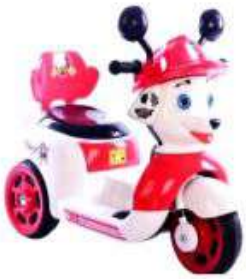
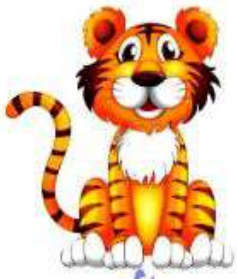
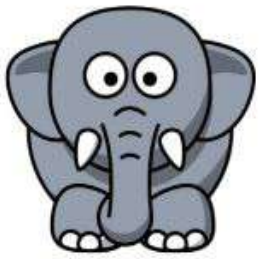

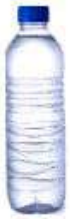
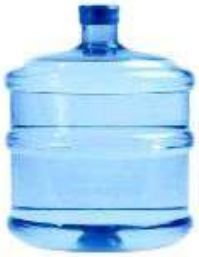
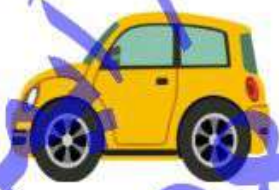
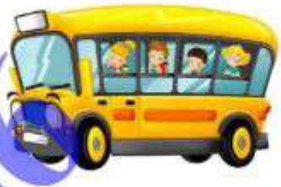

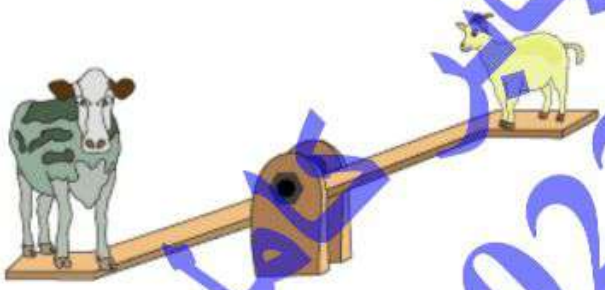
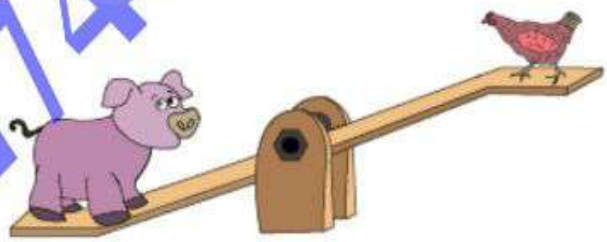

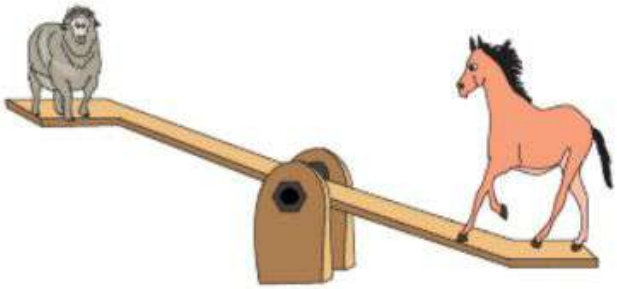
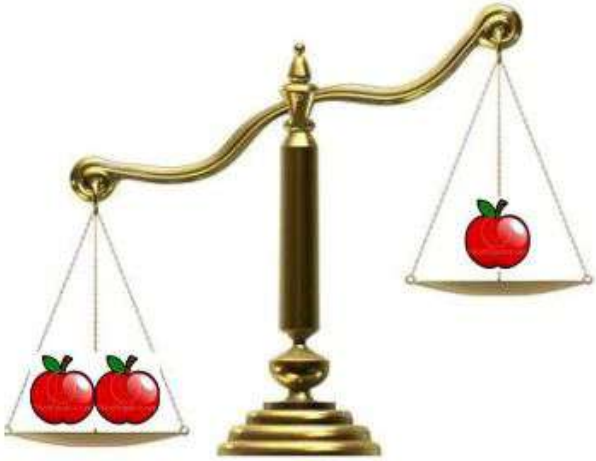

أ / أيمن جابر كامل 01022744086

Days of the Week

Sunday

Monday

Tuesday

Wednesday

Thursday

Friday

Saturday

أ/ أيمن جابر كامل 01022744086

Look, read and colour :

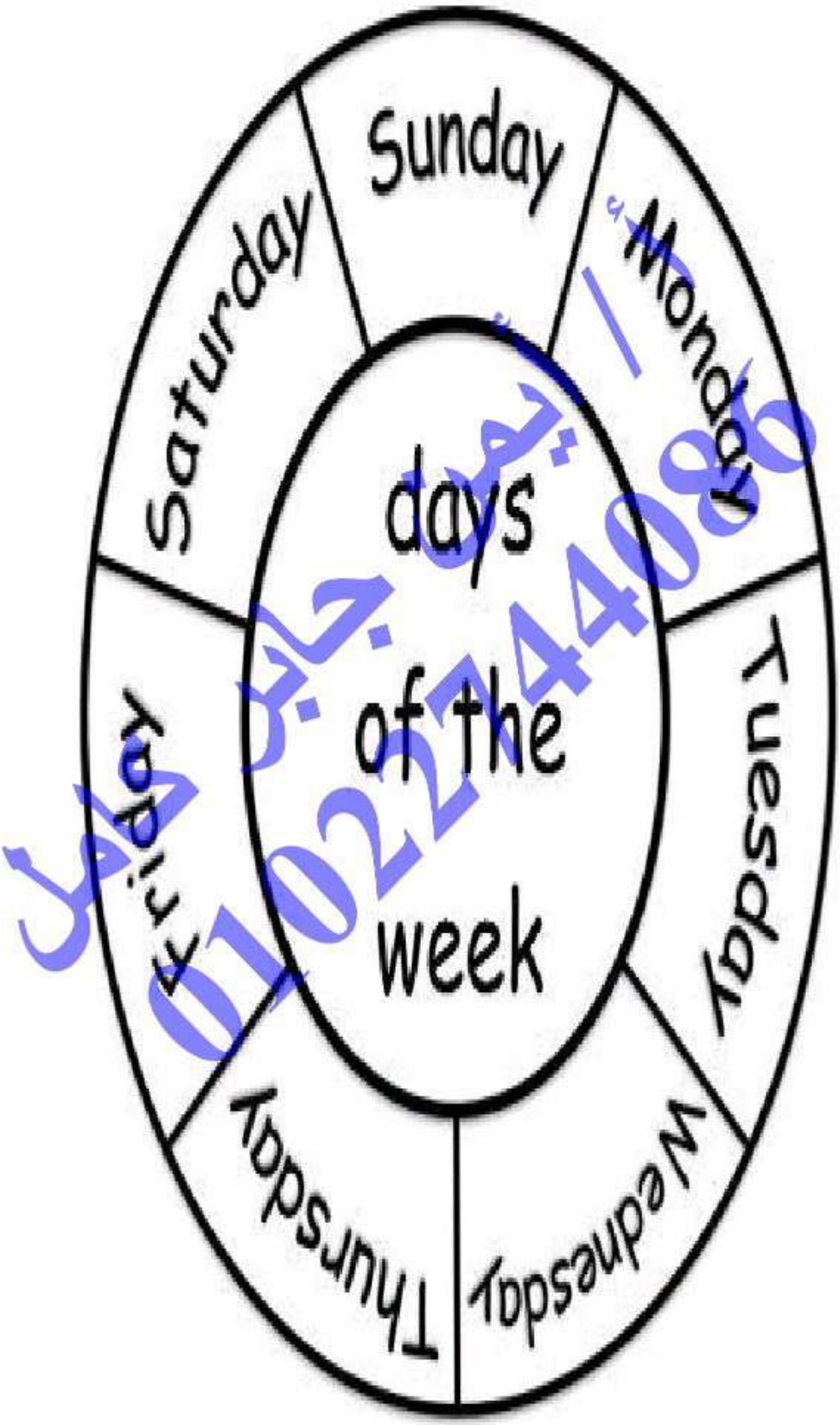

أ / أيمن جابر كامل 01022744086

سعر المذكرة وعليها بياناتك اسمك ورقم تلفونك
فقط 60 جنيه ترسل على فودافون كاش
علي الرقم 01091540940

تصلك علي الواتس pdf

أ / أيمن جابر كامل
01022744086